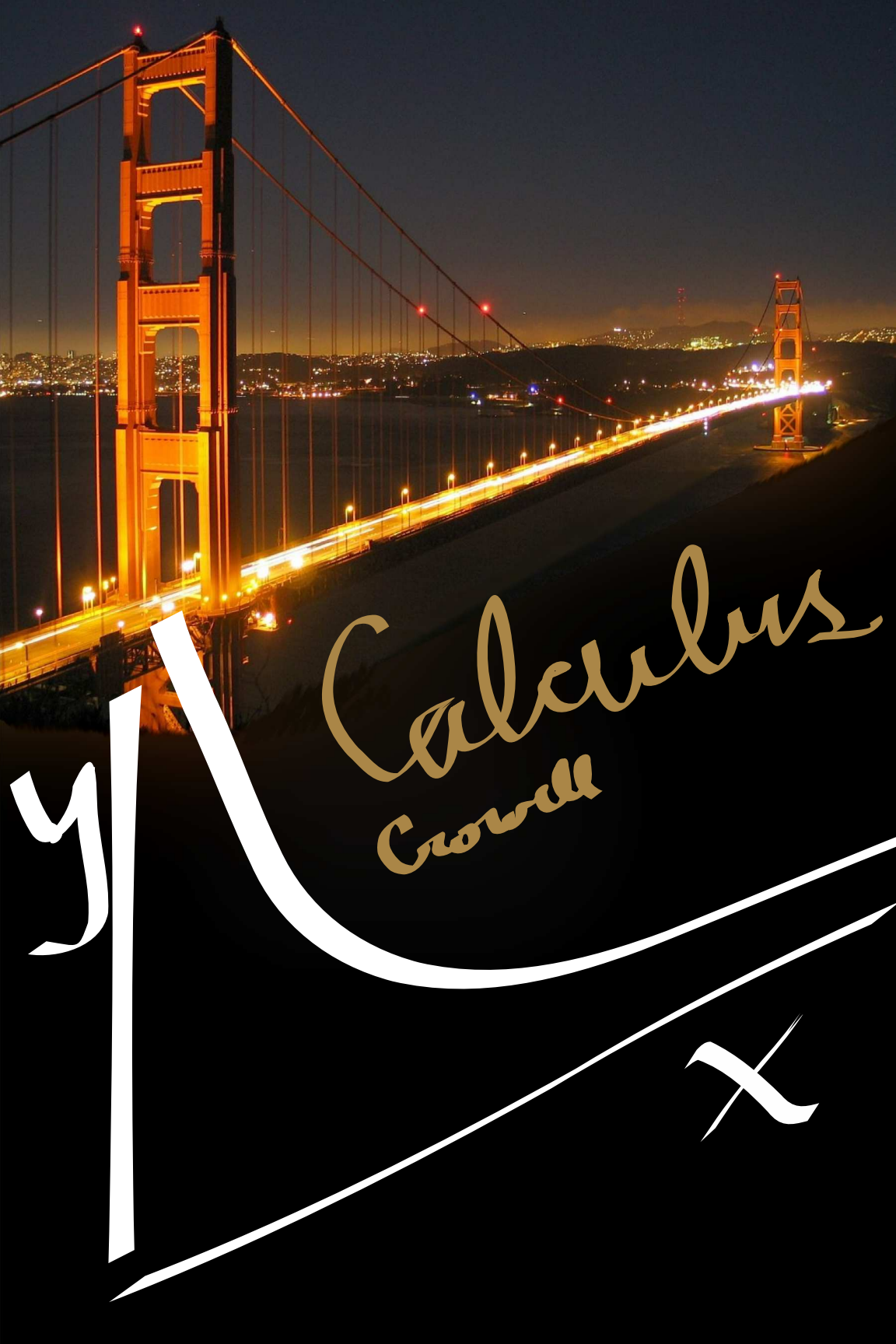
Calculus
Crown
y
x

Calculus

Benjamin Crowell

Light and Matter
Fullerton, California
www.lightandmatter.com

copyright 2005 Benjamin Crowell

rev. April 27, 2007

This book is licensed under the Creative Commons Attribution-ShareAlike license, version 1.0, http://creativecommons.org/licenses/by-sa/1.0/, except for those photographs and drawings of which I am not the author, as listed in the photo credits. If you agree to the license, it grants you certain privileges that you would not otherwise have, such as the right to copy the book, or download the digital version free of charge from www.lightandmatter.com. At your option, you may also copy this book under the GNU Free Documentation License version 1.2, http://www.gnu.org/licenses/fdl.txt, with no invariant sections, no front-cover texts, and no back-cover texts.

1 Rates of Change

1.1 Change in discrete steps 9

Two sides of the same coin, 9.—Some guesses, 11.

1.2 Continuous change . . 12

A derivative, 14.—Properties of the derivative, 15.—Higher-order polynomials, 16.—The second derivative, 16.—Maxima and minima, 18.

Problems. 21

2 To infinity — and beyond!

2.1 Infinitesimals. 23

2.2 Safe use of infinitesimals 26

2.3 The product rule . . . 30

2.4 The chain rule 33

2.5 Exponentials and logarithms 34

The exponential, 34.—The logarithm, 35.

2.6 Quotients 36

2.7 Differentiation on a computer. 38

2.8 Continuity 41

2.9 Limits 41

L'Hôpital's rule, 42.—Another perspective on indeterminate forms, 44.

Problems. 46

3 Integration

3.1 Definite and indefinite integrals 51

3.2 The fundamental theorem of calculus 54

3.3 Properties of the integral 55

3.4 Applications 56

Averages, 56.—Work, 57.—Probability, 57.

Problems. 63

4 Techniques

4.1 Newton's method . . . 65

4.2 Implicit differentiation . 66

4.3 Taylor series 67

4.4 Methods of integration . 72

Change of variable, 72.—Integration by parts, 74.—Partial fractions, 75.

Problems. 79

5 Complex number techniques

5.1 Review of complex numbers 81

5.2 Euler's formula 84

5.3 Partial fractions revisited 86

Problems. 87

6 Improper integrals

6.1 Integrating a function that blows up 89

6.2 Limits of integration at infinity 90

Problems. 92

7 Iterated integrals

7.1 Integrals inside integrals 93

7.2 Applications 95

7.3 Polar coordinates . . . 97

7.4 Spherical and cylindrical coordinates 98

Problems. 100

A Detours 103

B Answers and solutions 111

C Photo Credits 129

D Reference 131

D.1 Review 131

Algebra, 131.—Geometry, area, and volume, 131.—Trigonometry with a right triangle, 131.—Trigonometry with any triangle, 131.

D.2 Hyperbolic functions . . 131

D.3 Calculus 132

Rules for differentiation, 132.—Integral calculus, 132.—Table of integrals, 132.

Preface

Calculus isn't a hard subject.

Algebra is hard. I still remember my encounter with algebra. It was my first taste of abstraction in mathematics, and it gave me quite a few black eyes and bloody noses.

Geometry is hard. For most people, geometry is the first time they have to do proofs using formal, axiomatic reasoning.

I teach physics for a living. Physics is hard. There's a reason that people believed Aristotle's bogus version of physics for centuries: it's because the real laws of physics are counterintuitive.

Calculus, on the other hand, is a very straightforward subject that rewards intuition, and can be easily visualized. Silvanus Thompson, author of one of the most popular calculus texts ever written, opined that "considering how many fools can calculate, it is surprising that it should be thought either a difficult or a tedious task for any other fool to master the same tricks."

Since I don't teach calculus, I can't require anyone to read this book. For that reason, I've written it so that you can go through it and get to the dessert course without having to eat too many Brussels sprouts and Lima beans along the way. The development of any mathematical subject involves a large number of boring details that have little to do with the main thrust of the topic. These details I've relegated to a chapter in the back of the book, and the reader who has an interest in mathematics as a career — or who enjoys a nice heavy pot roast before moving on to dessert — will want to read those details when the main text suggests the possibility of a detour.

1 Rates of Change

1.1 Change in discrete steps

Toward the end of the eighteenth century, a German elementary school teacher decided to keep his pupils busy by assigning them a long, boring arithmetic problem. To oversimplify a little bit (which is what textbook authors always do when they tell you about history), I'll say that the assignment was to add up all the numbers from one to a hundred. The children set to work on their slates, and the teacher lit his pipe, confident of a long break. But almost immediately, a boy named Carl Friedrich Gauss brought up his answer: 5,050.

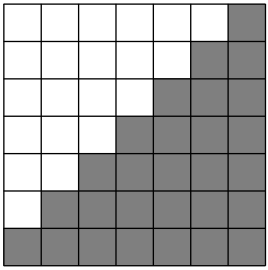

a / Adding the numbers from 1 to 7.

Figure a suggests one way of solving this type of problem. The filled-in columns of the graph represent the numbers from 1 to 7, and adding them up means finding the area of the shaded region. Roughly half the square is shaded in, so if we want only an approximate solution, we can simply calculate $7^2/2 = 24.5$.

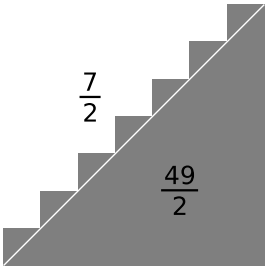

b / A trick for finding the sum.

But, as suggested in figure b, it's not much more work to get an exact result. There are seven sawteeth sticking out out above the diagonal, with a total area of $7/2$, so the total shaded area is $(7^2 + 7)/2 = 28$. In general, the sum of the first n numbers will be $(n^2 + n)/2$, which explains Gauss's result: $(100^2 + 100)/2 = 5,050$.

Two sides of the same coin

Problems like this come up frequently. Imagine that each household in a certain small town sends a total of one ton of garbage to the dump every year. Over time, the garbage accumulates in the dump, taking up more and more space.

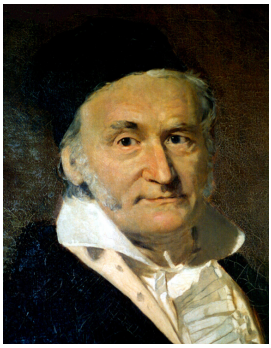

c / Carl Friedrich Gauss (1777-1855), a long time after graduating from elementary school.

Let's label the years as $n = 1, 2, 3, \ldots$, and let the function[1] $x(n)$ represent the amount of garbage that has accumulated by the end of year n. If the population is constant, say 13 households, then garbage accumulates at a constant rate, and we have $x(n) = 13n$.

But maybe the town's population is growing. If the population starts out as 1 household in year 1, and then grows to 2 in year 2, and so on, then we have the same kind of problem that the young Gauss solved. After 100 years, the accumulated amount of garbage will be 5,050 tons. The pile of refuse grows more and more every year; the rate of change of x is not constant. Tabulating the examples we've done so far, we have this:

rate of change	*accumulated result*
13	$13n$
n	$(n^2 + n)/2$

The rate of change of the function x can be notated as $\dot{x}$. Given the function $\dot{x}$, we can always determine the function x for any value of n by doing a running sum.

Likewise, if we know x, we can determine $\dot{x}$ by subtraction. In the example where $x = 13n$, we can find $\dot{x} = x(n) - x(n-1) = 13n - 13(n-1) = 13$. Or if we knew that the accumulated amount of garbage was given by $(n^2 + n)/2$, we could calculate the town's population like this:

$$\begin{aligned}
&\frac{n^2+n}{2} - \frac{(n-1)^2 + (n-1)}{2} \\
&= \frac{n^2 + n - \left(n^2 + 2n - 1 - n + 1\right)}{2} \\
&= n
\end{aligned}$$

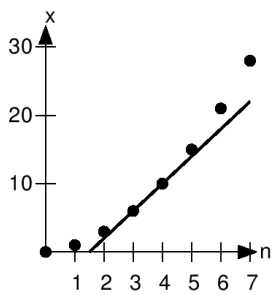

d / $\dot{x}$ is the slope of x.

The graphical interpretation of

[1] Recall that when x is a function, the notation $x(n)$ means the output of the function when the input is n. It doesn't represent multiplication of a number x by a number n.

this is shown in figure d: on a graph of $x = (n^2 + n)/2$, the slope of the line connecting two successive points is the value of the function $\dot{x}$.

In other words, the functions x and $\dot{x}$ are like different sides of the same coin. If you know one, you can find the other — with two caveats.

First, we've been assuming implicitly that the function x starts out at $x(0) = 0$. That might not be true in general. For instance, if we're adding water to a reservoir over a certain period of time, the reservoir probably didn't start out completely empty. Thus, if we know $\dot{x}$, we can't find out everything about x without some further information: the starting value of x. If someone tells you $\dot{x} = 13$, you can't conclude $x = 13n$, but only $x = 13n + c$, where c is some constant. There's no such ambiguity if you're going the opposite way, from x to $\dot{x}$. Even if $x(0) \neq 0$, we still have $\dot{x} = 13n + c - [13(n-1) + c] = 13$.

Second, it may be difficult, or even impossible, to find a *formula* for the answer when we want to determine the running sum x given a formula for the rate of change $\dot{x}$. Gauss had a flash of insight that led him to the result $(n^2 + n)/2$, but in general we might only be able to use a computer spreadsheet to calculate a number for the running sum, rather than an equation that would be valid for all values of n.

Some guesses

Even though we lack Gauss's genius, we can recognize certain patterns. One pattern is that if $\dot{x}$ is a function that gets bigger and bigger, it seems like x will be a function that grows even faster than $\dot{x}$. In the example of $\dot{x} = n$ and $x = (n^2+n)/2$, consider what happens for a large value of n, like 100. At this value of n, $\dot{x} = 100$, which is pretty big, but even without pawing around for a calculator, we know that x is going to turn out really *really* big. Since n is large, n^2 is quite a bit bigger than n, so roughly speaking, we can approximate $x \approx n^2/2 = 5,000$. 100 may be a big number, but 5,000 is a lot bigger. Continuing in this way, for $n = 1000$ we have $\dot{x} = 1000$, but $x \approx 500,000$ — now x has far outstripped $\dot{x}$. This can be a fun game to play with a calculator: look at which functions grow the fastest. For instance, your calculator might have an x^2 button, an e^x button, and a button for $x!$ (the factorial function, defined as $x! = 1 \cdot 2 \cdot \ldots \cdot x$, e.g., $4! = 1 \cdot 2 \cdot 3 \cdot 4 = 24$). You'll find that 50^2 is pretty big, but e^{50} is incomparably greater, and 50! is so big that it causes an error.

All the x and $\dot{x}$ functions we've seen so far have been polynomials. If x is a polynomial, then of course we can find a polynomial for $\dot{x}$ as well, because if x is a polynomial,

then $x(n)-x(n-1)$ will be one too. It also looks like every polynomial we could choose for $\dot{x}$ might also correspond to an x that's a polynomial. And not only that, but it looks as though there's a pattern in the power of n. Suppose x is a polynomial, and the highest power of n it contains is a certain number — the "order" of the polynomial. Then $\dot{x}$ is a polynomial of that order minus one. Again, it's fairly easy to prove this going one way, passing from x to $\dot{x}$, but more difficult to prove the opposite relationship: that if $\dot{x}$ is a polynomial of a certain order, then x must be a polynomial with an order that's greater by one.

We'd imagine, then, that the running sum of $\dot{x} = n^2$ would be a polynomial of order 3. If we calculate $x(100) = 1^2 + 2^2 + \ldots + 100^2$ on a computer spreadsheet, we get 338,350, which looks suspiciously close to $1,000,000/3$. It looks like $x(n) = n^3/3 + \ldots$, where the dots represent terms involving lower powers of n such as n^2.

1.2 Continuous change

Did you notice that I sneaked something past you in the example of water filling up a reservoir? The x and $\dot{x}$ functions I've been using as examples have all been functions defined on the integers, so they represent change that happens in discrete steps, but the flow of water

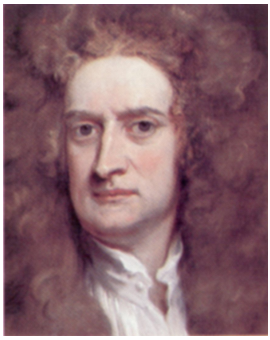

e / Isaac Newton (1643-1727)

into a reservoir is smooth and continuous. Or is it? Water is made out of molecules, after all. It's just that water molecules are so small that we don't notice them as individuals. Figure f shows a graph that is discrete, but almost appears continuous because the scale has been chosen so that the points blend together visually.

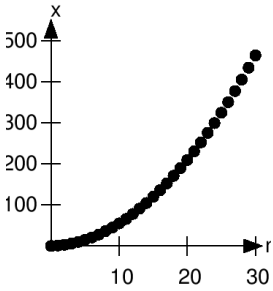

f / On this scale, the graph of $(n^2 + n)/2$ appears almost continuous.

The physicist Isaac Newton started thinking along these lines in the

1660's, and figured out ways of analyzing x and $\dot{x}$ functions that were truly continuous. The notation $\dot{x}$ is due to him (and he only used it for continuous functions). Because he was dealing with the continuous *flow* of change, he called his new set of mathematical techniques the method of *fluxions*, but nowadays it's known as the calculus.

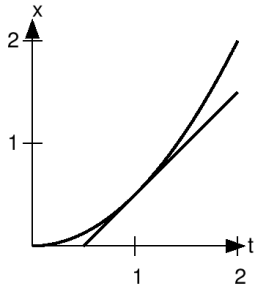

g / The function $x(t) = t^2/2$, and its tangent line at the point $(1, 1/2)$.

Newton was a physicist, and he needed to invent the calculus as part of his study of how objects move. If an object is moving in one dimension, we can specify its position with a variable x, and x will then be a function of time, t. The rate of change of its position, $\dot{x}$, is its speed, or velocity. Earlier experiments by Galileo had established that when a ball rolled down a slope, its position was proportional to t^2, so Newton inferred that a graph like figure g would be typical for any object moving under the influence of a constant force. (It could be $7t^2$, or $t^2/42$,

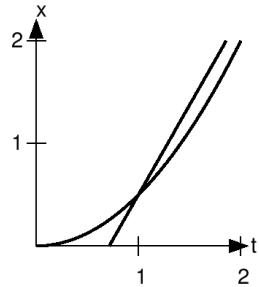

h / This line isn't a tangent line: it crosses the graph.

or anything else proportional to t^2, depending on the force acting on the object and the object's mass.)

Because the functions are continuous, not discrete, we can no longer define the relationship between x and $\dot{x}$ by saying x is a running sum of $\dot{x}$'s, or that $\dot{x}$ is the difference between two successive x's. But we already found a geometrical relationship between the two functions in the discrete case, and that can serve as our definition for the continuous case: x is the area under the graph of $\dot{x}$, or, if you like, $\dot{x}$ is the slope of the tangent line on the graph of x. For now we'll concentrate on the slope idea.

The tangent line is defined as the line that passes through the graph at a certain point, but, unlike the one in figure h, doesn't cut across the graph.[2] By measuring with a ruler on figure g, we find that the slope is very close to 1, so evi-

[2] For a more formal definition, see page 103.

dently $\dot{x}(1) = 1$. To prove this, we construct the function representing the line: $\ell(t) = t - 1/2$. We want to prove that this line doesn't cross the graph of $x(t) = t^2/2$. The difference between the two functions, $x - \ell$, is the polynomial $t^2/2 - t + 1/2$, and this polynomial will be zero for any value of t where the line touches or crosses the curve. We can use the quadratic formula to find these points, and the result is that there is only one of them, which is $t = 1$. Since $x - \ell$ is positive for at least some points to the left and right of $t = 1$, and it only equals zero at $t = 1$, it must never be negative, which means that the line always lies below the curve, never crossing it.

g, it isn't, because the scales are different. The line in figure g had a slope of rise/run $= 1/1 = 1$, but this one's slope is $4/2 = 2$. That means $\dot{x}(2) = 2$. In general, this scaling argument shows that $\dot{x}(t) = t$ for any t.

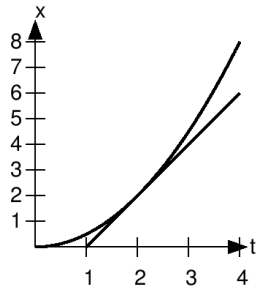

i / The function $t^2/2$ again. How is this different from figure g?

A derivative

That proves that $\dot{x}(1) = 1$, but it was a lot of work, and we don't want to do that much work to evaluate $\dot{x}$ at every value of t. There's a way to avoid all that, and find a formula for $\dot{x}$. Compare figures g and i. They're both graphs of the same function, and they both look the same. What's different? The only difference is the scales: in figure i, the t axis has been shrunk by a factor of 2, and the x axis by a factor of 4. The graph looks the same, because doubling t quadruples $t^2/2$. The tangent line here is the tangent line at $t = 2$, not $t = 1$, and although it looks like the same line as the one in figure

This is called *differentiating*: finding a formula for the function $\dot{x}$, given a formula for the function x. The term comes from the idea that for a discrete function, the slope is the difference between two successive values of the function. The function $\dot{x}$ is referred to as the *derivative* of the function x, and the art of differentiating is differential calculus. The opposite process, computing a formula for x when given $\dot{x}$, is called integrating, and makes up the field of integral calculus; this terminology is based on the idea that computing a running sum is like putting together (integrating) many little pieces.

Note the similarity between this re-

sult for continuous functions,

$$x = t^2/2 \qquad \dot{x} = t \qquad ,$$

and our earlier result for discrete ones,

$$x = (n^2 + n)/2 \qquad \dot{x} = n \qquad .$$

The similarity is no coincidence. A continuous function is just a smoothed-out version of a discrete one. For instance, the continuous version of the staircase function shown in figure b on page 9 would simply be a triangle without the saw teeth sticking out; the area of those ugly sawteeth is what's represented by the $n/2$ term in the discrete result $x = (n^2 + n)/2$, which is the only thing that makes it different from the continuous result $x = t^2/2$.

Properties of the derivative

It follows immediately from the definition of the derivative that multiplying a function by a constant multiplies its derivative by the same constant, so for example since we know that the derivative of $t^2/2$ is t, we can immediately tell that the derivative of t^2 is $2t$, and the derivative of $t^2/17$ is $2t/17$.

Also, if we add two functions, their derivatives add. To give a good example of this, we need to have another function that we can differentiate, one that isn't just some multiple of t^2. An easy one is t: the derivative of t is 1, since the graph of $x = t$ is a line with a slope of 1, and the tangent line lies right on top of the original line.

The derivative of a constant is zero, since a constant function's graph is a horizontal line, with a slope of zero. We now know enough to differentiate a second-order polynomial.

Example 1

The derivative of $5t^2 + 2t$ is the derivative of $5t^2$ plus the derivative of $2t$, since derivatives add. The derivative of $5t^2$ is 5 times the derivative of t^2, and the derivative of $2t$ is 2 times the derivative of t, so putting everything together, we find that the derivative of $5t^2 + 2t$ is $(5)(2t) + (2)(1) = 10t + 2$.

Example 2

▷ An insect pest from the United States is inadvertently released in a village in rural China. The pests spread outward at a rate of s kilometers per year, forming a widening circle of contagion. Find the number of square kilometers per year that become newly infested. Check that the units of the result make sense. Interpret the result.

▷ Let t be the time, in years, since the pest was introduced. The radius of the circle is $r = st$, and its area is $a = \pi r^2 = \pi(st)^2$. To make this look like a polynomial, we have to rewrite this as $a = (\pi s^2)t^2$. The derivative is

$$\dot{a} = (\pi s^2)(2t)$$
$$\dot{a} = (2\pi s^2)t$$

The units of s are km/year, so squaring it gives $\text{km}^2/\text{year}^2$. The 2 and the

π are unitless, and multiplying by t gives units of km^2/year, which is what we expect for $\dot{a}$, since it represents the number of square kilometers per year that become infested.

Interpreting the result, we notice a couple of things. First, the rate of infestation isn't constant; it's proportional to t, so people might not pay so much attention at first, but later on the effort required to combat the problem will grow more and more quickly. Second, we notice that the result is proportional to s^2. This suggests that anything that could be done to reduce s would be very helpful. For instance, a measure that cut s in half would reduce $\dot{a}$ by a factor of four.

Higher-order polynomials

So far, we have the following results for polynomials up to order 2:

function	*derivative*
1	0
t	1
t^2	$2t$

Interpreting 1 as t^0, we detect what seems to be a general rule, which is that the derivative of t^k is kt^{k-1}. The proof is straightforward but not very illuminating if carried out with the methods developed in this chapter, so I've relegated it to page 103. It can be proved much more easily using the methods of chapter 2.

Example 3

▷ If $x = 2t^7 - 4t + 1$, find $\dot{x}$.

▷ This is similar to example 1, the only difference being that we can now handle higher powers of t. The derivative of t^7 is $7t^6$, so we have

$$\begin{aligned}\dot{x} &= (2)(7t^6) + (-4)(1) + 0 \\ &= 14t^6 + -4\end{aligned}$$

The second derivative

I described how Galileo and Newton found that an object subject to an external force, starting from rest, would have a velocity $\dot{x}$ that was proportional to t, and a position x that varied like t^2. The proportionality constant for the velocity is called the acceleration, a, so that $\dot{x} = at$ and $x = at^2/2$. For example, a sports car accelerating from a stop sign would have a large acceleration, and its velocity at at a given time would therefore be a large number. The acceleration can be thought of as the derivative of the derivative of x, written $\ddot{x}$, with two dots. In our example, $\ddot{x} = a$. In general, the acceleration doesn't need to be constant. For example, the sports car will eventually have to stop accelerating, perhaps because the backward force of air friction becomes as great as the force pushing it forward. The total force acting on the car would then be zero, and the car would continue in motion at a constant speed.

Example 4

Suppose the pilot of a blimp has just

turned on the motor that runs its propeller, and the propeller is spinning up. The resulting force on the blimp is therefore increasing steadily, and let's say that this causes the blimp to have an acceleration $\ddot{x} = 3t$, which increases steadily with time. We want to find the blimp's velocity and position as functions of time.

For the velocity, we need a polynomial whose derivative is $3t$. We know that the derivative of t^2 is $2t$, so we need to use a function that's bigger by a factor of $3/2$: $\dot{x} = (3/2)t^2$. In fact, we could add any constant to this, and make it $\dot{x} = (3/2)t^2 + 14$, for example, where the 14 would represent the blimp's initial velocity. But since the blimp has been sitting dead in the air until the motor started working, we can assume the initial velocity was zero. Remember, any time you're working backwards like this to find a function whose derivative is some other function (integrating, in other words), there is the possibility of adding on a constant like this.

Finally, for the position, we need something whose derivative is $(3/2)t^2$. The derivative of t^3 would be $3t^2$, so we need something half as big as this: $x = t^3/2$.

The second derivative can be interpreted as a measure of the curvature of the graph, as shown in figure j. The graph of the function $x = 2t$ is a line, with no curvature. Its first derivative is 2, and its second derivative is zero. The function t^2 has a second derivative of 2, and the more tightly curved function $7t^2$ has a bigger second derivative, 14.

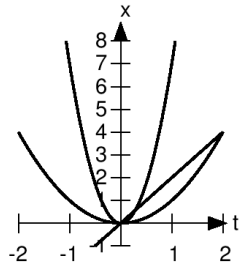

j / The functions $2t$, t^2 and $7t^2$.

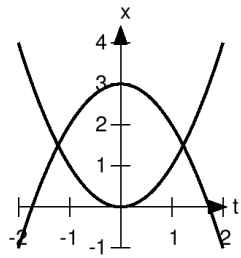

k / The functions t^2 and $3 - t^2$.

Positive and negative signs of the second derivative indicate concavity. In figure k, the function t^2 is like a cup with its mouth pointing up. We say that it's "concave up," and this corresponds to its positive second derivative. The function $3-t^2$, with a second derivative less than zero, is concave down. Another way of saying it is that if you're driving along a road shaped like t^2, going in the direction of increasing t, then your steering wheel is turned to the left, whereas on a road shaped like $3 - t^2$ it's turned

to the right.

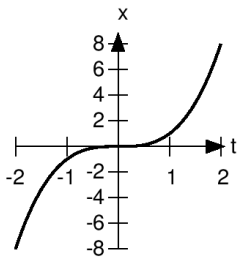

l / The functions t^3 has an inflection point at $t = 0$.

Figure l shows a third possibility. The function t^3 has a derivative $3t^2$, which equals zero at $t = 0$. This called a point of inflection. The concavity of the graph is down on the left, up on the right. The inflection point is where it switches from one concavity to the other. In the alternative description in terms of the steering wheel, the inflection point is where your steering wheel is crossing from left to right.

Maxima and minima

When a function goes up and then smoothly turns around and comes back down again, it has zero slope at the top. A place where $\dot{x} = 0$, then, could represent a place where x was at a maximum. On the other hand, it could be concave up, in which case we'd have a minimum.

Example 5

▷ Fred receives a mysterious e-mail tip telling him that his investment in a certain stock will have a value given by $x = -2t^4 + (6.4577 \times 10^{10})t$, where $t \geq 2005$ is the year. Should he sell at some point? If so, when?

▷ If the value reaches a maximum at some time, then the derivative should be zero then. Taking the derivative and setting it equal to zero, we have

$$0 = -8t^3 + 6.4577 \times 10^{10}$$

$$t = \left(\frac{6.4577 \times 10^{10}}{8}\right)^{1/3}$$

$$t = \pm 2006.0 \quad .$$

Obviously the solution at $t = -2006.0$ is bogus, since the stock market didn't exist four thousand years ago, and the tip only claimed the function would be valid for $t \geq 2005$.

Should Fred sell on New Year's eve of 2006?

But this could be a maximum, a minimum, or an inflection point. Fred definitely does *not* want to sell at $t = 2006$ if it's a minimum! To check which of the three possibilities hold, Fred takes the second derivative:

$$\ddot{x} = -24t^2 \quad .$$

Plugging in $t = 2006.0$, we find that the second derivative is negative at that time, so it is indeed a maximum.

Implicit in this whole discussion was the assumption that the maximum or minimum where the function was smooth. There are some other possibilities.

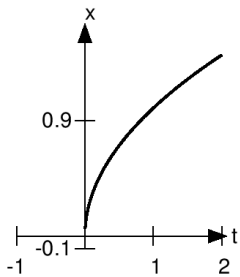

In figure m, the function's minimum occurs at an end-point of its domain.

m / The function $x = \sqrt{t}$ has a minimum at $t = 0$, which is not a place where $\dot{x} = 0$. This point is the edge of the function's domain.

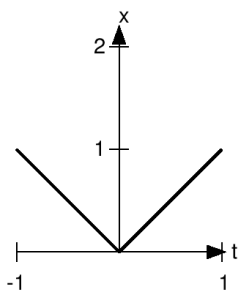

n / The function $x = |t|$ has a minimum at $t = 0$, which is not a place where $\dot{x} = 0$. This is a point where the function isn't differentiable.

Another possibility is that the function can have a minimum or maximum at some point where its derivative isn't well defined. Figure n shows such a situation. There is a kink in the function at $t = 0$, so a wide variety of lines could be placed through the graph there, all with different slopes and all staying on one side of the graph. There is no uniquely defined tangent line, so the derivative is undefined.

Example 6

▷ Rancher Rick has a length of cyclone fence L with which to enclose a rectangular pasture. Show that he can enclose the greatest possible area by forming a square with sides of length $L/4$.

▷ If the width and length of the rectangle are t and u, and Rick is going to use up all his fencing material, then the perimeter of the rectangle, $2t + 2u$, equals L, so for a given width, t, the length is $u = L/2 - t$. The area is $a = tu = t(L/2 - t)$. The function only means anything realistic for $0 \leq t \leq L/2$, since for values of t outside this region either the width or the height of the rectangle would be negative. The function $a(t)$ could therefore have a maximum either at a place where $\dot{a} = 0$, or at the endpoints of the function's domain. We can eliminate the latter possibility, because the area is zero at the endpoints.

To evaluate the derivative, we first need to reexpress a as a polynomial:

$$a = -t^2 + \frac{L}{2}t \quad .$$

The derivative is

$$\dot{a} = -2t + \frac{L}{2} \quad .$$

Setting this equal to zero, we find $t = L/4$, as claimed. This is a maximum, not a minimum or an inflection point,

because the second derivative is the constant $\ddot{a} = -2$, which is negative for all t, including $t = L/4$.

Problems

1 Graph the function t^2 in the neighborhood of $t = 3$, draw a tangent line, and use its slope to verify that the derivative equals $2t$ at this point. ▷ Solution, p. 112

2 Graph the function $\sin e^t$ in the neighborhood of $t = 0$, draw a tangent line, and use its slope to estimate the derivative. Answer: 0.5403023058. (You will of course not get an answer this precise using this technique.)
▷ Solution, p. 112

3 Differentiate the following functions with respect to t: $1,\ 7,\ t,\ 7t,\ t^2,\ 7t^2,\ t^3,\ 7t^3$.
▷ Solution, p. 113

4 Differentiate $3t^7 - 4t^2 + 6$ with respect to t. ▷ Solution, p. 113

5 Differentiate $at^2 + bt + c$ with respect to t.
▷ Solution, p. 113 [Thompson, 1919]

6 Find two different functions whose derivatives are the constant 3, and give a geometrical interpretation. ▷ Solution, p. 113

7 Find a function x whose derivative is $\dot{x} = t^7$. In other words, integrate the given function. ▷ Solution, p. 113

8 Find a function x whose derivative is $\dot{x} = 3t^7$. In other words, integrate the given function. ▷ Solution, p. 113

9 Find a function x whose derivative is $\dot{x} = 3t^7 - 4t^2 + 6$. In other words, integrate the given function. ▷ Solution, p. 114

10 Let t be the time that has elapsed since the Big Bang. In that time, light, traveling at speed c, has been able to travel a maximum distance ct. The portion of the universe that we can observe is therefore a sphere of radius ct, with volume $v = (4/3)\pi r^3 = (4/3)\pi(ct)^3$. Compute the rate $\dot{v}$ at which the observable universe is expanding, and check that your answer has the right units, as in example 2 on page 15. ▷ Solution, p. 114

11 Kinetic energy is a measure of an object's quantity of motion; when you buy gasoline, the energy you're paying for will be converted into the car's kinetic energy (actually only some of it, since the engine isn't perfectly efficient). The kinetic energy of an object with mass m and velocity v is given by $K = (1/2)mv^2$. For a car accelerating at a steady rate, with $v = at$, find the rate $\dot{K}$ at which the engine is required to put out kinetic energy. $\dot{K}$, with units of energy over time, is known as the *power*. Check that your answer has the right units, as in example 2 on page 15. ▷ Solution, p. 114

12 A metal square expands and contracts with temperature, the lengths of its sides varying according to the equation $\ell = (1 + \alpha T)\ell_o$. Find the rate of change of its surface area with respect to temperature. That is, find $\dot{\ell}$, where

the variable with respect to which you're differentiating is the temperature, T. Check that your answer has the right units, as in example 2 on page 15.

▷ Solution, p. 114

13 Find the second derivative of $2t^3 - t$. ▷ Solution, p. 115

14 Locate any points of inflection of the function $t^3 + t^2$. Verify by graphing that the concavity of the function reverses itself at this point. ▷ Solution, p. 115

15 Let's see if the rule that the derivative of t^k is kt^{k-1} also works for $k < 0$. Use a graph to test one particular case, choosing one particular negative value of k, and one particular value of t. If it works, what does that tell you about the rule? If it doesn't work?

▷ Solution, p. 115

16 Two atoms will interact via electrical forces between their protons and electrons. To put them at a distance r from one another (measured from nucleus to nucleus), a certain amount of energy E is required, and the minimum energy occurs when the atoms are in equilibrium, forming a molecule. Often a fairly good approximation to the energy is the Lennard-Jones expression

$$E(r) = k\left[\left(\frac{a}{r}\right)^{12} - 2\left(\frac{a}{r}\right)^{6}\right] \qquad ,$$

where k and a are constants. Note that, as proved in chapter 2, the rule that the derivative of t^k is kt^{k-1} also works for $k < 0$. Show that there is an equilibrium at $r = a$. Verify (either by graphing or by testing the second derivative) that this is a minimum, not a maximum or a point of inflection.

▷ Solution, p. 116

17 Prove that the total number of maxima and minima possessed by a third-order polynomial is at most two. ▷ Solution, p. 118

2 To infinity — and beyond!

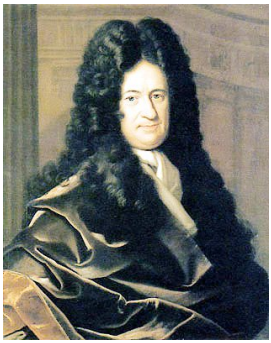

a / Gottfried Leibniz (1646-1716)

Little kids readily pick up the idea of infinity. "When I grow up, I'm gonna have a million Barbies." "Oh yeah? Well, I'm gonna have a billion." "Well, I'm gonna have infinity Barbies." "So what? I'll have two infinity of them." Adults laugh, convinced that infinity, ∞, is the biggest number, so 2∞ can't be any bigger. This is the idea behind the joke in the movie Toy Story. Buzz Lightyear's slogan is "To infinity — and beyond!" We assume there *isn't* any beyond. Infinity is supposed to be the biggest there is, so by definition there can't be anything bigger, right?

2.1 Infinitesimals

Actually mathematicians have invented several many different logical systems for working with infinity, and in most of them infinity does come in different sizes and flavors. Newton, as well as the German mathematician Leibniz who invented calculus independently,[1] had a strong intuitive idea that calculus was really about numbers that were infinitely small: infinitesimals, the opposite of infinities. For instance, consider the number $1.1^2 = 1.21$. That 2 in the first decimal place is the same 2 that appears in the expression $2t$ for the derivative of t^2.

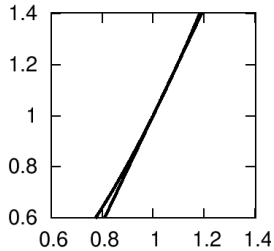

b / A close-up view of the function $x = t^2$, showing the line that connects the points $(1, 1)$ and $(1.1, 1.21)$.

[1] There is some dispute over this point. Newton and his supporters claimed that Leibniz plagiarized Newton's ideas, and merely invented a new notation for them.

Figure b shows the idea visually. The line connecting the points $(1, 1)$ and $(1.1, 1.21)$ is almost indistinguishable from the tangent line on this scale. Its slope is $(1.21 - 1)/(1.1 - 1) = 2.1$, which is very close to the tangent line's slope of 2. It was a good approximation because the points were close together, separated by only 0.1 on the t axis.

If we needed a better approximation, we could try calculating $1.01^2 = 1.0201$. The slope of the line connecting the points $(1, 1)$ and $(1.01, 1.0201)$ is 2.01, which is even closer to the slope of the tangent line.

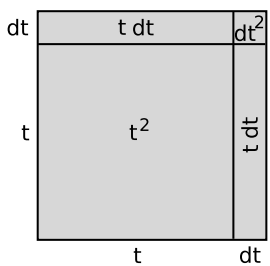

Another method of visualizing the idea is that we can interpret $x = t^2$ as the area of a square with sides of length t, as suggested in figure c. We increase t by an infinitesimally small number $\mathrm{d}t$. The d is Leibniz's notation for a very small difference, and $\mathrm{d}t$ is to be read is a single symbol, "dee-tee," not as a number d multiplied by a number t. The idea is that $\mathrm{d}t$ is smaller than any ordinary number you could imagine, but it's not zero. The area of the square is increased by $\mathrm{d}x = 2t\mathrm{d}t + \mathrm{d}t^2$, which is analogous to the finite numbers 0.21 and 0.0201 we calculated earlier. Where before we divided by a finite change in t such as 0.1 or 0.01, now we divide by $\mathrm{d}t$, producing

$$\begin{aligned}\frac{\mathrm{d}x}{\mathrm{d}t} &= \frac{2t\,\mathrm{d}t + \mathrm{d}t^2}{\mathrm{d}t} \\ &= 2t + \mathrm{d}t\end{aligned}$$

for the derivative. On a graph like figure b, $\mathrm{d}x/\mathrm{d}t$ is the slope of the tangent line: the change in x divided by the changed in t.

But adding an infinitesimal number $\mathrm{d}t$ onto $2t$ doesn't really change it by any amount that's even theoretically measurable in the real world, so the answer is really $2t$. Evaluating it at $t = 1$ gives the exact result, 2, that the earlier approximate results, 2.1 and 2.01, were getting closer and closer to.

c / A geometrical interpretation of the derivative of t^2.

Example 7

To show the power of infinitesimals and the Leibniz notation, let's prove that the derivative of t^3 is $3t^2$:

$$\begin{aligned}\frac{\mathrm{d}x}{\mathrm{d}t} &= \frac{(t + \mathrm{d}t)^3 - t^3}{\mathrm{d}t} \\ &= \frac{3t^2\,\mathrm{d}t + 3t\,\mathrm{d}t + \mathrm{d}t^3}{\mathrm{d}t} \\ &= 3t^2 + \ldots \qquad ,\end{aligned}$$

where the dots indicate infinitesimal terms that we can neglect.

This result required significant sweat and ingenuity when proved on page 103 by the methods of chapter 1, and not only that but the old method would have required a completely different method of proof for a function that wasn't a polynomial, whereas the new one can be applied more generally, as shown in the following example.

Example 8

The derivative of $x = \sin t$, with t in units of radians, is

$$\frac{dx}{dt} = \frac{\sin(t + dt) - \sin t}{dt} \quad ,$$

and with the trig identity $\sin(\alpha + \beta) = \sin\alpha\cos\beta + \cos\alpha\sin\beta$, this becomes

$$= \frac{\sin t\ \cos dt + \cos t\ \sin dt - \sin t}{dt} \quad .$$

Applying the small-angle approximations $\sin u \approx u$ and $\cos u \approx 1$, we have

$$\frac{dx}{dt} = \frac{\cos t\, dt}{dt}$$
$$= \cos t \quad .$$

But are the approximations good enough? The situation is similar to the one we encountered earlier, in which we computed $(t + dt)^2$, and neglected the dt^2 term represented by the small square in figure c. Being a little less cavalier, I should demonstrate explicitly that the error introduced by the small-angle approximations is really of the same order of magnitude as dt^2, i.e., a number that is infinitesimally small compared even to the infinitesimal size of dt; I've done this on page 104. There's even a second subtle issue that I've swept under the rug, and I'll come back to that on page 30.

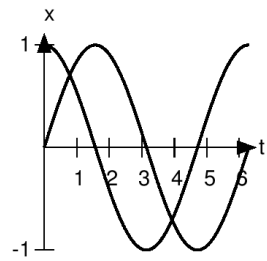

Figure d shows the graphs of the function and its derivative. Note how the two graphs correspond. At $t = 0$, the slope of $\sin t$ is at its largest, and is positive; this is where the derivative, $\cos t$, attains its maximum positive value of 1. At $t = \pi/2$, $\sin t$ has reached a maximum, and has a slope of zero; $\cos t$ is zero here. At $t = \pi$, in the middle of the graph, $\sin t$ has its maximum negative slope, and $\cos t$ is at its most negative extreme of -1.

Physically, $\sin t$ could represent the position of a pendulum as it moved back and forth from left to right, and $\cos t$ would then be the pendulum's velocity.

d / Graphs of $\sin t$, and its derivative $\cos t$.

Example 9

What about the derivative of the cosine? The cosine and the sine are really the same function, shifted to the left or right by $\pi/4$. If the derivative of the sine is the same as itself, but shifted to the left by $\pi/4$, then the derivative of the cosine must be a cosine shifted to the left by $\pi/4$:

$$\frac{d\ \cos t}{dt} = \cos(t + \pi/4)$$
$$= -\sin t \quad .$$

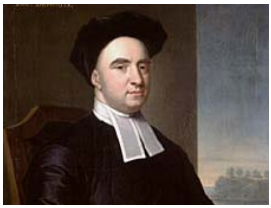

e / Bishop George Berkeley (1685-1753)

2.2 Safe use of infinitesimals

The idea of infinitesimally small numbers has always irked purists. One prominent critic of the calculus was Newton's contemporary George Berkeley, the Bishop of Cloyne. Although some of his complaints are clearly wrong (he denied the possibility of the second derivative), there was clearly something to his criticism of the infinitesimals. He wrote sarcastically, "They are neither finite quantities, nor quantities infinitely small, nor yet nothing. May we not call them ghosts of departed quantities?"

Infinitesimals seemed scary, because if you mishandled them, you could prove absurd things. For example, let $\mathrm{d}u$ be an infinitesimal. Then $2\mathrm{d}u$ is also infinitesimal. Therefore both $1/\mathrm{d}u$ and $1/(2\mathrm{d}u)$ equal infinity, so $1/\mathrm{d}u = 1/(2\mathrm{d}u)$. Multiplying by $\mathrm{d}u$ on both sides, we have a proof that $1 = 1/2$.

In the eighteenth century, the use of infinitesimals became like adultery: commonly practiced, but shameful to admit to in polite circles. Those who used them learned certain rules of thumb for handling them correctly. For instance, they would identify the flaw in my proof of $1 = 1/2$ as my assumption that there was only one size of infinity, when actually $1/\mathrm{d}u$ should be interpreted as an infinity twice as big as $1/(2\mathrm{d}u)$. The use of the symbol ∞ played into this trap, because the use of a single symbol for infinity implied that infinities only came in one size. However, the practitioners of infinitesimals had trouble articulating a clear set of principles for their proper use, and couldn't prove that a self-consistent system could be built around them.

By the twentieth century, when I learned calculus, a clear consensus had existed that infinite and infinitesimal numbers weren't numbers at all. A notation like $\mathrm{d}x/\mathrm{d}t$, my calculus teacher told me, wasn't really one number divided by another, it was merely a symbol for the limit

$$\lim_{\Delta t \to 0} \frac{\Delta x}{\Delta t} \quad ,$$

where Δx and Δt represented finite changes. That satisfied me until we got to a certain topic (implicit differentiation) in which we were encouraged to break the $\mathrm{d}x$ away from the $\mathrm{d}t$, leaving them on opposite sides of the equation. I

buttonholed my teacher after class and asked why he was now doing what he'd told me you couldn't really do, and his response was that dx and dt weren't really numbers, but most of the time you could get away with treating them as if they were, and you would get the right answer in the end. *Most of the time!?* That bothered me. How was I supposed to know when it *wasn't* "most of the time?"

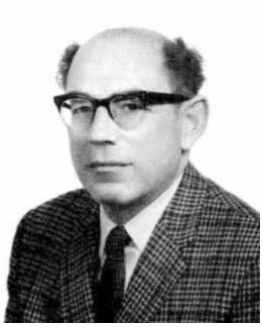

f / Abraham Robinson (1918-1974)

But unknown to me and my teacher, mathematician Abraham Robinson had already shown in the 1960's that it was possible to construct a self-consistent number system that included infinite and infinitesimal numbers. He called it the hyperreal number system, and it included the real numbers as a subset.[2]

Moreover, the rules for what you can and can't do with the hyperreals turn out to be extremely simple. Take any true statement about the real numbers. Suppose it's possible to translate it into a statement about the hyperreals in the most obvious way, simply by replacing the word "real" with the word "hyperreal." Then the translated statement is also true. This is known as the *transfer principle.*

Let's look back at my bogus proof of $1 = 1/2$ in light of this simple principle. The final step of the proof, for example, is perfectly valid: multiplying both sides of the equation by the same thing. The following statement about the real numbers is true:

> For any real numbers a, b, and c, if $a = b$, then $ac = bc$.

This can be translated in an obvious way into a statement about the hyperreals:

> For any hyperreal numbers a, b, and c, if $a = b$, then $ac = bc$.

However, what about the statement that both $1/\mathrm{d}u$ and $1/(2\mathrm{d}u)$

[2]The reader who wants to learn more about the hyperreal system might want to start by reading K. Stroyan's articles at `http://www.math.uiowa.edu/~stroyan/InfsmlCalculus/InfsmlCalc.htm`. For more depth, one could next read the relevant parts of Keisler's *Elementary Calculus: An Approach Using Infinitesimals*, an out-of-print calculus text that uses infinitesimals, available for free from the author's web site at `http://www.math.wisc.edu/~keisler/calc.html`. The standard (difficult) treatise on the subject is Robinson's *Non-Standard Analysis.*

equal infinity, so they're equal to each other? This isn't the translation of a statement that's true about the reals, so there's no reason to believe it's true — and in fact it's false.

What the transfer principle tells us is that the real numbers as we normally think of them are not unique in obeying the ordinary rules of algebra. There are completely different systems of numbers, such as the hyperreals, that also obey them.

How, then, are the hyperreals even different from the reals, if everything that's true of one is true of the other? But recall that the transfer principle doesn't guarantee that every statement about the reals is also true of the hyperreals. It only works if the statement about the reals can be translated into a statement about the hyperreals in the most simple, straightforward way imaginable, simply by replacing the word "real" with the word "hyperreal." Here's an example of a true statement about the reals that can't be translated in this way:

> For any real number a, there is an integer n that is greater than a.

This one can't be translated so simplemindedly, because it refers to a subset of the reals called the integers. It might be possible to translate it somehow, but it would require some insight into the correct way to translate that word "integer." The transfer principle doesn't apply to this statement, which indeed is false for the hyperreals, because the hyperreals contain infinite numbers that are greater than all the integers. In fact, the contradiction of this statement can be taken as a definition of what makes the hyperreals special, and different from the reals: we assume that there is at least one hyperreal number, H, which is greater than all the integers.

As an analogy from everyday life, consider the following statements about the student body of the high school I attended:

> 1. Every student at my high school had two eyes and a face.
> 2. Every student at my high school who was on the football team was a jerk.

Let's try to translate these into statements about the population of California in general. The student body of my high school is like the set of real numbers, and the present-day population of California is like the hyperreals. Statement 1 can be translated mindlessly into a statement that every Californian has two eyes and a face; we simply substitute "every Californian" for "every student at my high school." But statement 2 isn't so easy, because it refers to the subset of students who were on the football team,

and it's not obvious what the corresponding subset of Californians would be. Would it include everybody who played high school, college, or pro football? Maybe it shouldn't include the pros, because they belong to an organization covering a region bigger than California. Statement 2 is the kind of statement that the transfer principle doesn't apply to.[3]

Example 10

As a nontrivial example of how to apply the transfer principle, let's consider how to handle expressions like the one that occurred when we wanted to differentiate t^2 using infinitesimals:

$$\frac{\mathrm{d}\left(t^2\right)}{\mathrm{d}t} = 2t + \mathrm{d}t \qquad .$$

I argued earlier than $2t + \mathrm{d}t$ is so close to $2t$ that for all practical purposes, the answer is really $2t$. But is it really valid in general to say that $2t + \mathrm{d}t$ is the same hyperreal number as $2t$? No. We can apply the transfer principle to the following statement about the reals:

> For any real numbers a and b, with $b \neq 0$, $a + b \neq a$.

Since $\mathrm{d}t$ isn't zero, $2t + \mathrm{d}t \neq 2t$.

[3]For a slightly more precise and formal statement of the transfer principle, the idea being expressed here is that the phrases "for any" and "there exists" can only be used in phrases like "for any real number x" and "there exists a real number y such that..." The transfer principle does not apply to statements like "there exists an integer x such that..." or even "there exists a subset of the real numbers such that..."

More generally, example 10 leads us to visualize every number as being surrounded by a "halo" of numbers that don't equal it, but differ from it by only an infinitesimal amount. Just as a magnifying glass would allow you to see the fleas on a dog, you would need an infinitely strong microscope to see this halo. This is similar to the idea that every integer is surrounded by a bunch of fractions that would round off to that integer. We can, however, define the *standard part* of a finite hyperreal number, which means the unique real number that differs from it infinitesimally. For instance, the standard part of $2t + \mathrm{d}t$, notated $\mathrm{st}(2t + \mathrm{d}t)$, equals $2t$. The derivative of a function should actually be defined as the standard part of $\mathrm{d}x/\mathrm{d}t$, but we often write $\mathrm{d}x/\mathrm{d}t$ to mean the derivative, and don't worry about the distinction.

One of the things Bishop Berkeley disliked about infinitesimals was the idea that they existed in a kind of hierarchy, with $\mathrm{d}t^2$ being not just infinitesimally small, but infinitesimally small compared to the infinitesimal $\mathrm{d}t$. If $\mathrm{d}t$ is the flea on a dog, then $\mathrm{d}t^2$ is a submicroscopic flea that lives on the flea, as in Swift's doggerel: "Big fleas have little fleas/ On their backs to ride 'em,/ and little fleas have lesser fleas,/And so, ad infinitum." Berkeley's criticism was off the mark here: there is such a hierarchy. Our basic assumption

about the hyperreals was that they contain at least one infinite number, H, which is bigger than all the integers. If this is true, then $1/H$ must be less than $1/2$, less than $1/100$, less then $1/1,000,000$ — less than $1/n$ for any integer n. Therefore the hyperreals are guaranteed to include infinitesimals as well, and so we have at least three levels to the hierarchy: infinities comparable to H, finite numbers, and infinitesimals comparable to $1/H$. If you can swallow that, then it's not too much of a leap to add more rungs to the ladder, like extra-small infinitesimals that are comparable to $1/H^2$. If this seems a little crazy, it may comfort you to think of statements about the hyperreals as descriptions of limiting processes involving real numbers. For instance, in the sequence of numbers $1.1^2 = 1.21$, $1.01^2 = 1.0201$, $1.001^2 = 1.002001$, ..., it's clear that the number represented by the digit 1 in the final decimal place is getting smaller faster than the contribution due to the digit 2 in the middle.

One subtle issue here, which I alluded to in the differentiation of the sine function on page 25, is whether the transfer principle is sufficient to let us define all the functions that appear as familiar keys on a calculator: x^2, $\sqrt{x}$, $\sin x$, $\cos x$, e^x, and so on. After all, these functions were originally defined as rules that would take a real number as an input and give a real number as an output. It's not trivially obvious that their definitions can naturally be extended to take a hyperreal number as an input and give back a hyperreal as an output. Essentially the answer is that we can apply the transfer principle to them just as we would to statements about simple arithmetic, but I've discussed this a little more on page 105.

2.3 The product rule

When I first learned calculus, it seemed to me that if the derivative of $3t$ was 3, and the derivative of $7t$ was 7, then the derivative of t multiplied by t ought to be just plain old t, not $2t$. The reason there's a factor of 2 in the correct answer is that t^2 has two reasons to grow as t gets bigger: it grows because the first factor of t is increasing, but also because the second one is. In general, it's possible to find the derivative of the product of two functions any time we know the derivatives of the individual functions.

The product rule
If x and y are both functions of t, then the derivative of their product is

$$\frac{\mathrm{d}(xy)}{\mathrm{d}t} = \frac{\mathrm{d}x}{\mathrm{d}t} \cdot y + x \cdot \frac{\mathrm{d}y}{\mathrm{d}t} \qquad .$$

The proof is easy. Changing t by an infinitesimal amount $\mathrm{d}t$ changes

the product xy by an amount

$$\begin{aligned}&(x+\mathrm{d}x)(y+\mathrm{d}y)-xy\\&=y\mathrm{d}x+x\mathrm{d}y+\mathrm{d}x\mathrm{d}y\end{aligned}\quad,$$

and dividing by dt makes this into

$$\frac{\mathrm{d}x}{\mathrm{d}t}\cdot y+x\cdot\frac{\mathrm{d}y}{\mathrm{d}t}+\frac{\mathrm{d}x\mathrm{d}y}{\mathrm{d}t}\quad,$$

whose standard part is the result to be proved.

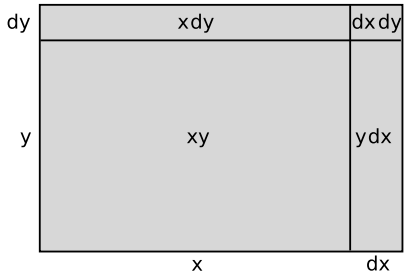

g / A geometrical interpretation of the product rule.

Example 11

▷ Find the derivative of the function $t\sin t$.

▷

$$\begin{aligned}\frac{\mathrm{d}(t\sin t)}{\mathrm{d}t}&=t\cdot\frac{\mathrm{d}(\sin t)}{\mathrm{d}t}+\frac{\mathrm{d}t}{\mathrm{d}t}\cdot\sin t\\&=t\cos t+\sin t\end{aligned}$$

Figure g gives the geometrical interpretation of the product rule. Imagine that the king, in his castle at the southwest corner of his rectangular kingdom, sends out a line of infantry to expand his territory to the north, and a line of cavalry to take over more land to the east. In a time interval $\mathrm{d}t$, the cavalry, which moves faster, covers a distance $\mathrm{d}x$ greater than that covered by the infantry, $\mathrm{d}y$. However, the strip of territory conquered by the cavalry, $y\mathrm{d}x$, isn't as great as it could have been, because in our example y isn't as big as x.

A helpful feature of the Leibniz notation is that one can easily use it to check whether the units of an answer make sense. If we measure distances in meters and time in seconds, then xy has units of square meters (area), and so does the change in the area, $\mathrm{d}(xy)$. Dividing by $\mathrm{d}t$ gives the number of square meters per second being conquered. On the right-hand side of the product rule, $\mathrm{d}x/\mathrm{d}t$ has units of meters per second (velocity), and multiplying it by y makes the units square meters per second, which is consistent with the left-hand side. The units of the second term on the right likewise check out. Some beginners might be tempted to guess that the product rule would be $\mathrm{d}(xy)/\mathrm{d}t=(\mathrm{d}x/\mathrm{d}t)(\mathrm{d}y/\mathrm{d}t)$, but the Leibniz notation instantly reveals that this can't be the case, because then the units on the left, m^2/s, wouldn't match the ones on the right, $\mathrm{m}^2/\mathrm{s}^2$.

Because this unit-checking feature is so helpful, there is a special way of writing a second derivative in the Leibniz notation. What Newton called $\ddot{x}$, Leibniz wrote as

$$\frac{\mathrm{d}^2 x}{\mathrm{d}t^2} \quad .$$

Although the different placement of the 2's on top and bottom seems strange and inconsistent to many beginners, it actually works out nicely. If x is a distance, measured in meters, and t is a time, in units of seconds, then the second derivative is supposed to have units of acceleration, in units of meters per second per second, also written (m/s)/s, or m/s^2. (The acceleration of falling objects on Earth is 9.8 m/s^2 in these units.) The Leibniz notation is meant to suggest exactly this: the top of the fraction looks like it has units of meters, because we're not squaring x, while the bottom of the fraction looks like it has units of seconds, because it looks like we're squaring dt. Therefore the units come out right. It's important to realize, however, that the symbol d isn't a number (not a real one, and not a hyperreal one, either), so we can't really square it; the notation is not to be taken as a literal statement about infinitesimals.

Example 12

A tricky use of the product rule is to find the derivative of $\sqrt{t}$. Since $\sqrt{t}$ can be written as $t^{1/2}$, we might suspect that the rule $\mathrm{d}(t^k)/\mathrm{d}t = kt^{k-1}$ would work, giving a derivative $\frac{1}{2}t^{-1/2} = 1/(2\sqrt{t})$. However, the methods used to prove that rule in chapter 1 only work if k is an integer, so the best we could do would be to confirm our conjecture approximately by graphing.

Using the product rule, we can write $f(t) = \mathrm{d}\sqrt{t}/\mathrm{d}t$ for our unknown derivative, and back into the result using the product rule:

$$\begin{aligned}\frac{\mathrm{d}t}{\mathrm{d}t} &= \frac{\mathrm{d}(\sqrt{t}\sqrt{t})}{\mathrm{d}t} \\ &= f(t)\sqrt{t} + \sqrt{t}f(t) \\ &= 2f(t)\sqrt{t}\end{aligned}$$

But $\mathrm{d}t/\mathrm{d}t = 1$, so $f(t) = 1/(2\sqrt{t})$ as claimed.

The trick used in example 12 can also be used to prove that the power rule $\mathrm{d}(x^n)/\mathrm{d}x = nx^{n-1}$ applies to cases where n is an integer less than 0, but I'll instead prove this on page 36 by a technique that doesn't depend on a trick, and also applies to values of n that aren't integers.

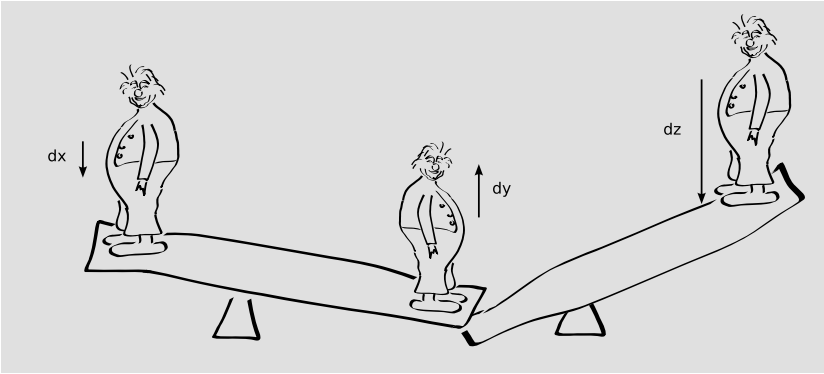

h / Three clowns on seesaws demonstrate the chain rule.

2.4 The chain rule

Figure h shows three clowns on seesaws. If the leftmost clown moves down by a distance $\mathrm{d}x$, the middle one will come up by $\mathrm{d}y$, but this will also cause the one on the right to move down by $\mathrm{d}z$. If we want to predict how much the rightmost clown will move in response to a certain amount of motion by the leftmost one, we have

$$\frac{\mathrm{d}z}{\mathrm{d}x} = \frac{\mathrm{d}z}{\mathrm{d}y} \cdot \frac{\mathrm{d}y}{\mathrm{d}x} \quad .$$

This relation, called the chain rule, allows us to calculate a derivative of a function defined by one function inside another. The proof, given on page 106, is essentially just the application of the transfer principle. (As is often the case, the proof using the hyperreals is much simpler than the one using real numbers and limits.)

Example 13

▷ Find the derivative of the function $z(x) = \sin(x^2)$.

▷ Let $y(x) = x^2$, so that $z(x) = \sin(y(x))$. Then

$$\begin{aligned}\frac{\mathrm{d}z}{\mathrm{d}x} &= \frac{\mathrm{d}z}{\mathrm{d}y} \cdot \frac{\mathrm{d}y}{\mathrm{d}x} \\ &= \cos(y) \cdot 2x \\ &= 2x\cos(x^2)\end{aligned}$$

The way people usually say it is that the chain rule tells you to take the derivative of the outside function, the sine in this case, and then multiply by the derivative of "the inside stuff," which here is the square. Once you get used to doing it, you don't need to invent a third, intermediate variable, as we did here with y.

2.5 Exponentials and logarithms

The exponential

An important application of the chain rule comes up when we want to differentiate the omnipresent function e^x, where $e = 2.71828\ldots$ is the base of natural logarithms. We have

$$\begin{aligned}\frac{\mathrm{d}e^x}{\mathrm{d}x} &= \frac{e^{x+\mathrm{d}x} - e^x}{\mathrm{d}x} \\ &= \frac{e^x e^{\mathrm{d}x} - e^x}{\mathrm{d}x} \\ &= e^x\,\frac{e^{\mathrm{d}x} - 1}{\mathrm{d}x}\end{aligned}$$

The second factor, $\left(e^{\mathrm{d}x} - 1\right)/\mathrm{d}x$, doesn't have x in it, so it must just be a constant. Therefore we know that the derivative of e^x is simply e^x, multiplied by some unknown constant,

$$\frac{\mathrm{d}e^x}{\mathrm{d}x} = c\,e^x.$$

A rough check by graphing at, say $x = 0$, shows that the slope is close to 1, so c is close to 1. But how do we know it's exactly one? The proof is given on page 106.

Example 14

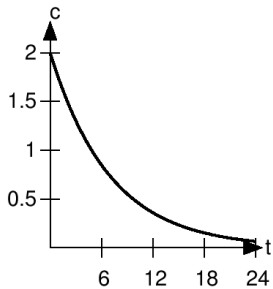

▷ The concentration of a foreign substance in the bloodstream generally falls off exponentially with time as $c = c_0 e^{-t/a}$, where c_0 is the initial concentration, and a is a constant. For caffeine in adults, a is typically about 7 hours. An example is shown in figure i. Differentiate the concentration with respect to time, and interpret the result. Check that the units of the result make sense.

▷ Using the chain rule,

$$\begin{aligned}\frac{\mathrm{d}c}{\mathrm{d}t} &= c_0 e^{-t/a} \cdot \left(-\frac{1}{a}\right) \\ &= -\frac{c_0}{a} e^{-t/a}\end{aligned}$$

This can be interpreted as the rate at which caffeine is being removed from the blood and put into the person's urine. It's negative because the concentration is decreasing. According to the original expression for x, a substance with a large a will take a long time to reduce its concentration, since t/a won't be very big unless we have large t on top to compensate for the large a on the bottom. In other words, larger values of a represent substances that the body has a harder time getting rid of efficiently. The derivative has a on the bottom, and the interpretation of this is that for a drug that is hard to eliminate, the rate at which it is removed from the blood is low.

It makes sense that a has units of time, because the exponential function has to have a unitless argument, so the units of t/a have to cancel out. The units of the result come from the factor of c_0/a, and it makes sense that

the units are concentration divided by time, because the result represents the rate at which the concentration is changing.

i / Example 14. A typical graph of the concentration of caffeine in the blood, in units of milligrams per liter, as a function of time, in hours.

Example 15

▷ Find the derivative of the function $y = 10^x$.

▷ In general, one of the tricks to doing calculus is to rewrite functions in forms that you know how to handle. This one can be rewritten as a base-10 logarithm:

$$\begin{aligned} y &= 10^x \\ \ln y &= \ln\left(10^x\right) \\ \ln y &= x \ln 10 \\ y &= e^{x \ln 10} \end{aligned}$$

Applying the chain rule, we have the derivative of the exponential, which is just the same exponential, multiplied by the derivative of the inside stuff:

$$\frac{dy}{dx} = e^{x \ln 10} \cdot \ln 10 \qquad .$$

In other words, the "c" referred to in the discussion of the derivative of e^x becomes $c = \ln 10$ in the case of the base-10 exponential.

The logarithm

The natural logarithm is the function that undoes the exponential. In a situation like this, we have

$$\frac{dy}{dx} = \frac{1}{dx/dy} \qquad ,$$

where on the left we're thinking of y as a function of x, and on the right we consider x to be a function of y. Applying this to the natural logarithm,

$$\begin{aligned} y &= \ln x \\ x &= e^y \\ \frac{dx}{dy} &= e^y \\ \frac{dy}{dx} &= \frac{1}{e^y} \\ &= \frac{1}{x} \\ \frac{d \ln x}{dx} &= \frac{1}{x} \qquad . \end{aligned}$$

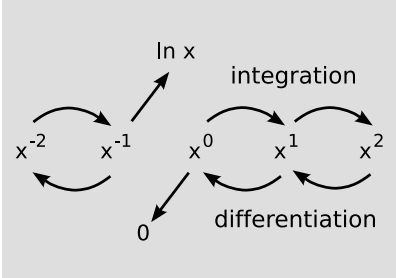

This is noteworthy because it shows that there must be an exception to the rule that the derivative of x^n is nx^{n-1}, and the integral of x^{n-1} is x^n/n. (On page 32 I remarked that this rule could be proved using the product rule for negative integer values of k, but that I would give a simpler, less tricky, and more general proof

later. The proof is example 16 below.) The integral of x^{-1} is not $x^0/0$, which wouldn't make sense anyway because it involves division by zero.[4] Likewise the derivative of $x^0 = 1$ is $0x^{-1}$, which is zero. Figure j shows the idea. The functions x^n form a kind of ladder, with differentiation taking us down one rung, and integration taking us up. However, there are two special cases where differentiation takes us off the ladder entirely.

j / Differentiation and integration of functions of the form x^n. Constants out in front of the functions are not shown, so keep in mind that, for example, the derivative of x^2 isn't x, it's $2x$.

Example 16

▷ Prove $\mathrm{d}(x^n)/\mathrm{d}x = nx^{n-1}$ for any real value of n.

▷

$$\begin{aligned} y &= x^n \\ &= e^{n \ln x} \end{aligned}$$

By the chain rule,

$$\begin{aligned} \frac{\mathrm{d}y}{\mathrm{d}x} &= e^{n \ln x} \cdot \frac{n}{x} \\ &= x^n \cdot \frac{n}{x} \\ &= nx^{n-1} \qquad . \end{aligned}$$

(For $n = 0$, the result is zero.)

When I started the discussion of the derivative of the logarithm, I wrote $y = \ln x$ right off the bat. That meant I was implicitly assuming x was positive. More generally, the derivative of $\ln|x|$ equals $1/x$, regardless of the sign (see problem 24 on page 49).

2.6 Quotients

So far we've been successful with a divide-and-conquer approach to differentiation: the product rule and the chain rule offer methods of breaking a function down into simpler parts, and finding the derivative of the whole thing based

[4] Speaking casually, one can say that division by zero gives infinity. This is often a good way to think when trying to connect mathematics to reality. However, it doesn't really work that way according to our rigorous treatment of the hyperreals. Consider this statement: "For a nonzero real number a, there is no real number b such that $a = 0b$." This means that we can't divide a by 0 and get b. Applying the transfer principle to this statement, we see that the same is true for the hyperreals: division by zero is undefined. However, we can divide a finite number by an infinitesimal, and get an infinite result, which is almost the same thing.

on knowledge of the derivatives of the parts. We know how to find the derivatives of sums, differences, and products, so the obvious next step is to look for a way of handling division. This is straightforward, since we know that the derivative of the function function $1/u = u^{-1}$ is $-u^{-2}$. Let u and v be functions of x. Then by the product rule,

$$\frac{\mathrm{d}(v/u)}{\mathrm{d}x} = \frac{\mathrm{d}v}{\mathrm{d}x} \cdot \frac{1}{u} + v \cdot \frac{\mathrm{d}(1/u)}{\mathrm{d}x}$$

and by the chain rule,

$$\frac{\mathrm{d}(v/u)}{\mathrm{d}x} = \frac{\mathrm{d}v}{\mathrm{d}x} \cdot \frac{1}{u} - v \cdot \frac{1}{u^2}\frac{\mathrm{d}u}{\mathrm{d}x}$$

This is so easy to rederive on demand that I suggest not memorizing it.

By the way, notice how the notation becomes a little awkward when we want to write a derivative like $\mathrm{d}(v/u)/\mathrm{d}x$. When we're differentiating a complicated function, it can be uncomfortable trying to cram the expression into the top of the $\mathrm{d}\ldots/\mathrm{d}\ldots$ fraction. Therefore it would be more common to write such an expression like this:

$$\frac{\mathrm{d}}{\mathrm{d}x}\left(\frac{v}{u}\right)$$

This could be considered an abuse of notation, making d look like a number being divided by another number $\mathrm{d}x$, when actually d is meaningless on its own. On the other hand, we can consider the symbol $\mathrm{d}/\mathrm{d}x$ to represent the operation of differentiation with respect to x; such an interpretation will seem more natural to those who have been inculcated with the taboo against considering infinitesimals as numbers in the first place.

Using the new notation, the quotient rule becomes

$$\frac{\mathrm{d}}{\mathrm{d}x}\left(\frac{v}{u}\right) = \frac{1}{u} \cdot \frac{\mathrm{d}v}{\mathrm{d}x} - \frac{v}{u^2} \cdot \frac{\mathrm{d}u}{\mathrm{d}x} \quad .$$

The interpretation of the minus sign is that if u increases, v/u decreases.

Example 17

▷ Differentiate $y = x/(1 + 3x)$, and check that the result makes sense.

▷ We identify v with x and u with $1 + x$. The result is

$$\begin{aligned}\frac{\mathrm{d}}{\mathrm{d}x}\left(\frac{v}{u}\right) &= \frac{1}{u} \cdot \frac{\mathrm{d}v}{\mathrm{d}x} - \frac{v}{u^2} \cdot \frac{\mathrm{d}u}{\mathrm{d}x} \\ &= \frac{1}{1+x} - \frac{3x}{(1+x)^2}\end{aligned}$$

One way to check that the result makes sense it to consider extreme values of x. For very large values of x, the 1 on the bottom of $x/(1 + x)$ becomes negligible compared to the $3x$, and the function y approaches $x/3x = 1/3$ as a limit. Therefore we expect that the derivative $\mathrm{d}y/\mathrm{d}x$ should approach zero, since the derivative of a constant is zero. It works: plugging in bigger and bigger numbers for x in the expression for the derivative does give smaller and smaller results. (In the second term, the denominator gets bigger faster than the numerator, because it has a square in it.)

Another way to check the result is to verify that the units work out. Suppose arbitrarily that x has units of gallons. (If the 3 on the bottom is unitless,

then the 1 would have to represent 1 gallon, since you can't add things that have different units.) The function y is defined by an expression with units of gallons divided by gallons, so y is unitless. Therefore the derivative dy/dx should have units of inverse gallons. Both terms in the expression for the derivative do have those units, so the units of the answer check out.

2.7 Differentiation on a computer

In this chapter you've learned a set of rules for evaluating derivatives: derivatives of products, quotients, functions inside other functions, etc. Because these rules exist, it's always possible to find a formula for a function's derivative, given the formula for the original function. Not only that, but there is no real creativity required, so a computer can be programmed to do all the drudgery. For example, you can download a free, open-source program called Yacas from `yacas.sourceforge.net` and install it on a Windows or Linux machine. There is even a version you can run in a web browser without installing any special software: `http://yacas.sourceforge.net/yacasconsole.html` .
A typical session with Yacas looks like this:

Example 18

```
D(x) x^2
   2*x
D(x) Exp(x^2)
   2*x*Exp(x^2)
D(x) Sin(Cos(Sin(x)))
   -Cos(x)*Sin(Sin(x))
      *Cos(Cos(Sin(x)))
```

Upright type represents your input, and italicized type is the program's output.

First I asked it to differentiate x^2 with respect to x, and it told me the result was $2x$. Then I did the derivative of e^{x^2}, which I also could have done fairly easily by hand. (If you're trying this out on a computer as you real along, make sure to capitalize functions like Exp, Sin, and Cos.) Finally I tried an example where I didn't know the answer off the top of my head, and that would have been a little tedious to calculate by hand.

Unfortunately things are a little less rosy in the world of integrals. There are a few rules that can help you do integrals, e.g., that the integral of a sum equals the sum of the integrals, but the rules don't cover all the possible cases. Using Yacas to evaluate the integrals of the same functions, here's what happens.[5]

Example 19

```
Integrate(x) x^2
   x^3/3
Integrate(x) Exp(x^2)
   Integrate(x)Exp(x^2)
Integrate(x)
      Sin(Cos(Sin(x)))
```

[5] If you're trying these on your own computer, note that the long input line for the function sin cos sin x shouldn't be broken up into two lines as shown in the listing.

```
Integrate(x)
    Sin(Cos(Sin(x)))
```

The first one works fine, and I can easily verify that the answer is correct, by taking the derivative of $x^3/3$, which is x^2. (The answer could have been $x^3/3 + 7$, or $x^3/3+c$, where c was any constant, but Yacas doesn't bother to tell us that.) The second and third ones don't work, however; Yacas just spits back the input at us without making any progress on it. And it may not be because Yacas isn't smart enough to figure out these integrals. The function e^{x^2} can't be integrated at all in terms of a formula containing ordinary operations and functions such as addition, multiplication, exponentiation, trig functions, exponentials, and so on.

That's not to say that a program like this is useless. For example, here's an integral that I wouldn't have known how to do, but that Yacas handles easily:

Example 20

```
Integrate(x) Sin(Ln(x))
   (x*Sin(Ln(x)))/2
      -(x*Cos(Ln(x)))/2
```

This one is easy to check by differentiating, but I could have been marooned on a desert island for a decade before I could have figured it out in the first place. There are various rules, then, for integration, but they don't cover all possible cases as the rules for differentiation do, and sometimes it isn't obvious which rule to apply. Yacas's ability to integrate $\sin \ln x$ shows that it had a rule in its bag of tricks that I don't know, or didn't remember, or didn't realize applied to this integral.

Back in the 17th century, when Newton and Leibniz invented calculus, there were no computers, so it was a big deal to be able to find a simple formula for your result. Nowadays, however, it may not be such a big deal. Suppose I want to find the derivative of $\sin \cos \sin x$, evaluated at $x = 1$. I can do something like this on a calculator:

Example 21

```
sin cos sin 1 =
   0.61813407
sin cos sin 1.0001 =
   0.61810240
(0.61810240-0.61813407)
     /.0001 =
   -0.3167
```

I have the right answer, with plenty of precision for most realistic applications, although I might have never guessed that the mysterious number -0.3167 was actually $-(\cos 1)(\sin \sin 1)(\cos \cos \sin 1)$. This could get a little tedious if I wanted to graph the function, for instance, but then I could just use a computer spreadsheet, or write a little computer program. In this chapter, I'm going to show you how to do derivatives and integrals using simple computer programs, using Yacas. The following little Yacas program does the same thing as the set of calculator operations shown above:

Example 22

```
1  f(x):=Sin(Cos(Sin(x)))
2  x:=1
3  dx:=.0001
4  N( (f(x+dx)-f(x))/dx )
     -0.3166671628
```

(I've omitted all of Yacas's output except for the final result.) Line 1 defines the function we want to differentiate. Lines 2 and 3 give values to the variables x and dx. Line 4 computes the derivative; the `N( )` surrounding the whole thing is our way of telling Yacas that we want an approximate numerical result, rather than an exact symbolic one.

An interesting thing to try now is to make dx smaller and smaller, and see if we get better and better accuracy in our approximation to the derivative.

Example 23

```
5  g(x,dx):=
       N( (f(x+dx)-f(x))/dx )
6  g(x,.1)
     -0.3022356406
7  g(x,.0001)
     -0.3166671628
8  g(x,.0000001)
     -0.3160458019
9  g(x,.00000000000000001)
     0
```

Line 5 defines the derivative function. It needs to know both x and dx. Line 6 computes the derivative using $\mathrm{d}x = 0.1$, which we expect to be a lousy approximation, since $\mathrm{d}x$ is really supposed to be infinitesimal, and 0.1 isn't even that small. Line 7 does it with the same value of $\mathrm{d}x$ we used earlier. The two results agree exactly in the first decimal place, and approximately in the second, so we can be pretty sure that the derivative is -0.32 to two figures of precision. Line 8 ups the ante, and produces a result that looks accurate to at least 3 decimal places. Line 9 attempts to produce fantastic precision by using an extremely small value of $\mathrm{d}x$. Oops — the result isn't better, it's worse! What's happened here is that Yacas computed $f(x)$ and $f(x + \mathrm{d}x)$, but they were the same to within the precision it was using, so $f(x+\mathrm{d}x) - f(x)$ rounded off to zero.[6]

Example 23 demonstrates the concept of how a derivative can be defined in terms of a limit:

$$\frac{\mathrm{d}y}{\mathrm{d}x} = \lim_{\Delta x \to 0} \frac{\Delta y}{\Delta x}$$

The idea of the limit is that we can theoretically make $\Delta y/\Delta x$ approach as close as we like to $\mathrm{d}y/\mathrm{d}x$, provided we make Δx sufficiently small. In reality, of course, we eventually run into the limits of our ability to do the computation, as in the bogus result generated on line 9 of the example.

[6] Yacas can do arithmetic to any precision you like, although you may run into practical limits due to the amount of memory your computer has and the speed of its CPU. For fun, try `N(Pi,1000)`, which tells Yacas to compute π numerically to 1000 decimal places.

2.8 Continuity

Intuitively, a continuous function is one whose graph has no sudden jumps in it; the graph is all a single connected piece. Formally, $f(x)$ is defined to be continuous if for any real x and any infinitesimal $\mathrm{d}x$, $f(x + \mathrm{d}x) - f(x)$ is infinitesimal.

Example 24

Let the function f be defined by $f(x) = 0$ for $x \leq 0$, and $f(x) = 1$ for $x > 0$. Then $f(x)$ is discontinuous, since for $\mathrm{d}x > 0$, $f(0+\mathrm{d}x) - f(0) = 1$, which isn't infinitesimal.

If a function is discontinuous at a given point, then it is not differentiable at that point. On the other hand, a function like $y = |x|$ shows that a function can be continuous without being differentiable.

Another way of thinking about continuous functions is given by the *intermediate value theorem*. Intuitively, it says that if you are moving continuously along a road, and you get from point A to point B, then you must also visit every other point along the road; only by teleporting (by moving discontinuously) could you avoid doing so. More formally, the theorem states that if y is a continuous function on the interval from a to b, and if y takes on values y_1 and y_2 at certain points within this interval, then for any y_3 between y_1 and y_2, there is some x in the interval for which $y(x) = y_3$.[7]

[7] For a proof of the intermediate value theorem starting from our definition of continuity, see Keisler's *Elementary Calculus: An Approach Using Infinitesimals*, p. 162, available online at `http://www.math.wisc.edu/~keisler/calc.html`.

2.9 Limits

Historically, the calculus of infinitesimals as created by Newton and Leibniz was reinterpreted in the nineteenth century by Cauchy, Bolzano, and Weierstrass in terms of limits. All mathematicians learned both languages, and switched back and forth between them effortlessly, like the lady I overheard in a Southern California supermarket telling her mother, "Let's get that one, *con los* nuts." Those who had been trained in infinitesimals might hear a statement using the language of limits, but translate it mentally into infinitesimals; to them, every statement about limits was really a statement about infinitesimals. To their younger colleagues, trained using limits, every statement about infinitesimals was really to be understood as shorthand for a limiting process. When Robinson laid the rigorous foundations for the hyperreal number system in the 1960's, a common objection was that it was really nothing new, because every statement about infinitesimals was really just a different way of expressing a corresponding statement about limits; of course the same could have been said about Weierstrass's work of the preceding century! In reality, all prac-

titioners of calculus had realized all along that different approaches worked better for different problems; problem 11 on page 64 is an example of a result that is much easier to prove with infinitesimals than with limits.

The Weierstrass definition of a limit is this:

Definition of the limit
We say that ℓ is the limit of the function $f(x)$ as x approaches a, written

$$\lim_{x \to a} f(x) = \ell \qquad ,$$

if the following is true: for any real number ϵ, there exists another real number δ such that for all x in the interval $a-\delta \leq x \leq a+\delta$, the value of f lies within the range from $\ell-\epsilon$ to $\ell+\epsilon$.

Intuitively, the idea is that if I want you to make $f(x)$ close to ℓ, I just have to tell you how close, and you can tell me that it will be that close as long as x is within a certain distance of a.

In terms of infinitesimals, we have:

Definition of the limit
We say that ℓ is the limit of the function $f(x)$ as x approaches a, written

$$\lim_{x \to a} f(x) = \ell \qquad ,$$

if the following is true: for any infinitesimal number $\mathrm{d}x$, $f(x+\mathrm{d}x)$ is finite, and the standard part of $f(x+\mathrm{d}x)$ equals ℓ.

Sometimes a limit can be evaluated simply by plugging in numbers:

Example 25

▷ Evaluate

$$\lim_{x \to 0} \frac{1}{1+x} \qquad .$$

▷ Plugging in $x = 0$, we find that the limit is 1.

L'Hôpital's rule

Consider the limit

$$\lim_{x \to 0} \frac{\sin x}{x} \qquad .$$

Plugging in doesn't work, because we get $0/0$. Division by zero is undefined, both in the real number system and in the hyperreals. A nonzero number divided by a small number gives a big number; a nonzero number divided by a very small number gives a very big number; and a nonzero number divided by an infinitesimal number gives an infinite number. On the other hand, dividing *zero* by zero means looking for a solution to the equation $0 = 0q$, where q is the result of the division. But any q is a solution of this equation, so even speaking casually, it's not correct to say that $0/0$ is infinite; it's not infinite, it's anything we like.

Since plugging in zero didn't work, let's try estimating the limit by plugging in a number for x that's small, but not zero. On a calculator,

$$\frac{\sin 0.00001}{0.00001} = 0.999999999983333$$

It looks like the limit is 1. We can confirm our conjecture to higher precision using Yacas's ability to do high-precision arithmetic:

```
N(Sin(10^-20)/10^-20,50)
    0.99999999999999999
    999999999999999999
    99998333333333
```

It's looking pretty one-ish. This is the idea of the Weierstrass definition of a limit: it seems like we can get an answer as close to 1 as we like, if we're willing to make x as close to 0 as necessary.

But we still haven't proved that the limit is exactly 1. Let's try using the definition of the limit in terms of infinitesimals.

$$\begin{aligned}\lim_{x\to 0}\frac{\sin x}{x} &= \mathrm{st}\left[\frac{\sin(0+\mathrm{d}x)}{0+\mathrm{d}x}\right] \\ &= \mathrm{st}\left[\frac{\mathrm{d}x+\ldots}{\mathrm{d}x}\right] \qquad ,\end{aligned}$$

where $\ldots$ stands for terms of order $\mathrm{d}x^2$. So

$$\begin{aligned}\lim_{x\to 0}\frac{\sin x}{x} &= \mathrm{st}\left[1+\frac{\cdots}{\mathrm{d}x}\right] \qquad , \\ &= 1 \qquad .\end{aligned}$$

This is a special case of a the following rule for calculating limits involving 0/0:

L'Hôpital's rule
If u and v are functions with $u(a) = 0$ and $v(a) = 0$, and the derivative $\dot{v}(a) \neq 0$, then

$$\lim_{x\to a}\frac{u}{v} = \frac{\dot{u}(a)}{\dot{v}(a)} \qquad .$$

By the way, the "ô" in L'Hôpital means that in Old French it used to be spelled and pronounced "L'Hospital," but the "s" became silent, so they stopped writing it. So yes, it is the same word as "hospital."

Example 26

▷ Evaluate

$$\lim_{x\to 0}\frac{e^x-1}{x}$$

▷ Taking the derivatives of the top and bottom, we find $e^x/1$, which equals 1 when evaluated at $x = 0$.

In the following example, we have to use L'Hôpital's rule twice before we get an answer.

Example 27

▷ Evaluate

$$\lim_{x\to\pi}\frac{1+\cos x}{(x-\pi)^2}$$

▷ Applying L'Hôpital's rule gives

$$\frac{-\sin x}{2(x-\pi)} \qquad ,$$

which still produces $0/0$ when we plug in $x = \pi$. Going again, we get

$$\frac{-\cos x}{2} = \frac{1}{2} \quad .$$

Another perspective on indeterminate forms

An expression like $0/0$, called an indeterminate form, can be thought of in a different way in terms of infinitesimals. Suppose I tell you I have two infinitesimal numbers d and e in my pocket, and I ask you whether d/e is finite, infinite, or infinitesimal. You can't tell, because d and e might not be infinitesimals of the same order of magnitude. For instance, if $e = 37d$, then $d/e = 1/37$ is finite; but if $e = d^2$, then d/e is infinite; and if $d = e^2$, then d/e is infinitesimal. Acting this out with numbers that are small but not infinitesimal,

$$\begin{aligned} \frac{.001}{.037} &= \frac{1}{37} \\ \frac{.001}{.000001} &= 1000 \\ \frac{.000001}{.001} &= .001 \quad . \end{aligned}$$

On the other hand, suppose I tell you I have an infinitesimal number d and a finite number x, and I ask you to speculate about d/x. You know for sure that it's going to be infinitesimal. Likewise, you can be sure that x/d is infinite. These aren't indeterminate forms.

We can do something similar with infinite numbers. If H and K are both infinite, then $H - K$ is indeterminate. It could be infinite, for example, if H was positive infinite and $K = H/2$. On the other hand, it could be finite if $H = K + 1$. Acting this out with big but finite numbers,

$$\begin{aligned} 1000 - 500 &= 500 \\ 1001 - 1000 &= 1 \quad . \end{aligned}$$

Example 28

▷ If H is a positive infinite number, is $\sqrt{H+1} - \sqrt{H-1}$ finite, infinite, infinitesimal, or indeterminate?

▷ Trying it with a finite, big number, we have

$$\begin{aligned} &\sqrt{1000001} - \sqrt{999999} \\ &= 1.00000000020373 \times 10^{-3} \quad , \end{aligned}$$

which is clearly a wannabe infinitesimal. More rigorously, we can rewrite the expression as $\sqrt{H}(\sqrt{1+1/H} - \sqrt{1-1/H})$. Since the derivative of the square root function $\sqrt{x}$ evaluated at $x = 1$ is 1/2, we can approximate this as

$$\begin{aligned} &\sqrt{H}\left[1 + \frac{1}{2H} + \ldots - \left(1 - \frac{1}{2H} + \ldots\right)\right] \\ &= \sqrt{H}\left[\frac{1}{H} + \ldots\right] \\ &= \frac{1}{\sqrt{H}} \quad , \end{aligned}$$

which is clearly infinitesimal.

L'Hôpital's rule can also be used on indeterminate forms like ∞/∞, or, in the language of the hyperreals, H/K, where H and K are both infinite.

Example 29

▷ Evaluate the limit

$$\lim_{x\to\infty} \frac{2x+7}{x+8686} \quad .$$

▷ Intuitively, if x gets large enough the constant terms will be negligible, and the top and bottom will be dominated by the $2x$ and x terms, respecitvely, giving an answer that approaches 2. We can verify this using L'Hôpital's rule. The derivative of the top is 2, and the derivative of the bottom is 1, so the limit is 2/1=2.

Problems

1 Carry out a calculation like the one in example 7 on page 24 to show that the derivative of t^4 equals $4t^3$. ▷ Solution, p. 118

2 Example 9 on page 25 gave a tricky argument to show that the derivative of $\cos t$ is $-\sin t$. Prove the same result using the method of example 8 instead.

▷ Solution, p. 118

3 Suppose H is a big number. Experiment on a calculator to figure out whether $\sqrt{H+1}-\sqrt{H-1}$ comes out big, normal, or tiny. Try making H bigger and bigger, and see if you observe a trend. Based on these numerical examples, form a conjecture about what happens to this expression when H is infinite. ▷ Solution, p. 119

4 Suppose $\mathrm{d}x$ is a small but finite number. Experiment on a calculator to figure out how $\sqrt{\mathrm{d}x}$ compares in size to $\mathrm{d}x$. Try making $\mathrm{d}x$ smaller and smaller, and see if you observe a trend. Based on these numerical examples, form a conjecture about what happens to this expression when $\mathrm{d}x$ is infinitesimal. ▷ Solution, p. 119

5 To which of the following statements can the transfer principle be applied? If you think it can't be applied to a certain statement, try to prove that the statement is false for the hyperreals, e.g., by giving a counterexample.

(a) For any real numbers x and y, $x+y=y+x$.
(b) The sine of any real number is between -1 and 1.
(c) For any real number x, there exists another real number y that is greater than x.
(d) For any real numbers $x \neq y$, there exists another real number z such that $x < z < y$.
(e) For any real numbers $x \neq y$, there exists a rational number z such that $x < z < y$. (A rational number is one that can be expressed as an integer divided by another integer.)
(f) For any real numbers x, y, and z, $(x+y)+z = x+(y+z)$.
(g) For any real numbers x and y, either $x < y$ or $x = y$ or $x > y$.
(h) For any real number x, $x+1 \neq x$. ▷ Solution, p. 119

6 If we want to pump air or water through a pipe, common sense tells us that it will be easier to move a larger quantity more quickly through a fatter pipe. Quantitatively, we can define the resistance, R, which is the ratio of the pressure difference produced by the pump to the rate of flow. A fatter pipe will have a lower resistance. Two pipes can be used in parallel, for instance when you turn on the water both in the kitchen and in the bathroom, and in this situation, the two pipes let more water flow than either would have let flow by itself, which tells us that they act like a single pipe with some lower resistance. The equation for their combined resistance is $R =$

$1/(1/R_1+1/R_2)$. Analyze the case where one resistance is finite, and the other infinite, and give a physical interpretation. Likewise, discuss the case where one is finite, but the other is infinitesimal.

7 Naively, we would imagine that if a spaceship traveling at $u = 3/4$ of the speed of light was to shoot a missile in the forward direction at $v = 3/4$ of the speed of light (relative to the ship), then the missile would be traveling at $u + v = 3/2$ of the speed of light. However, Einstein's theory of relativity tells us that this is too good to be true, because nothing can go faster than light. In fact, the relativistic equation for combining velocities in this way is not $u + v$, but rather $(u + v)/(1 + uv)$. In ordinary, everyday life, we never travel at speeds anywhere near the speed of light. Show that the nonrelativistic result is recovered in the case where both u and v are infinitesimal.

8 Differentiate $(2x + 3)^{100}$ with respect to x. ▷ Solution, p. 119

9 Differentiate $(x + 1)^{100}(x + 2)^{200}$ with respect to x.
▷ Solution, p. 120

10 Differentiate the following with respect to x: e^{7x}, e^{e^x}. (In the latter expression, as in all exponentials nested inside exponentials, the evaluation proceeds from the top down, i.e., $e^{(e^x)}$, not $(e^e)^x$.)
▷ Solution, p. 120

11 Differentiate $a\sin(bx + c)$ with respect to x.
▷ Solution, p. 120

12 Find a function whose derivative with respect to x equals $a\sin(bx + c)$. That is, find an integral of the given function.
▷ Solution, p. 120

13 The range of a gun, when elevated to an angle θ, is given by

$$R = \frac{2v^2}{g}\sin\theta\,\cos\theta \qquad .$$

Find the angle that will produce the maximum range.
▷ Solution, p. 120

14 The hyperbolic cosine function is defined by

$$\cosh x = \frac{e^x + e^{-x}}{2} \qquad .$$

Find any minima and maxima of this function.
▷ Solution, p. 121

15 In free fall, the acceleration will not be exactly constant, due to air resistance. For example, a skydiver does not speed up indefinitely until opening her chute, but rather approaches a certain maximum velocity at which the upward force of air resistance cancels out the force of gravity. The expression for the distance dropped by of a free-falling object, with air resistance, is[8]

$$d = A\ln\left[\cosh\left(t\sqrt{\frac{g}{A}}\right)\right] \qquad ,$$

[8] Jan Benacka and Igor Stubna, *The Physics Teacher*, 43 (2005) 432.

where g is the acceleration the object would have without air resistance, the function cosh has been defined in problem 14, and A is a constant that depends on the size, shape, and mass of the object, and the density of the air. (For a sphere of mass m and diameter d dropping in air, $A = 4.11m/d^2$. Cf. problem 4, p. 79.)
(a) Differentiate this expression to find the velocity. Hint: In order to simplify the writing, start by defining some other symbol to stand for the constant $\sqrt{g/A}$.
(b) Show that your answer can be reexpressed in terms of the function tanh defined by $\tanh x = (e^x - e^{-x})/(e^x + e^{-x})$.
(c) Show that your result for the velocity approaches a constant for large values of t.
(d) Check that your answers to parts b and c have units of velocity.

▷ Solution, p. 121

16 Differentiate $\tan\theta$ with respect to θ. ▷ Solution, p. 121

17 Differentiate $\sqrt[3]{x}$ with respect to x. ▷ Solution, p. 122

18 Differentiate the following with respect to x:
(a) $y = \sqrt{x^2 + 1}$
(b) $y = \sqrt{x^2 + a^2}$
(c) $y = 1/\sqrt{a + x}$
(d) $y = a/\sqrt{(a - x^2)}$

▷ Solution, p. 122 [Thompson, 1919]

19 Differentiate $\ln(2t + 1)$ with respect to t. ▷ Solution, p. 122

20 If you know the derivative of $\sin x$, it's not necessary to use the product rule in order to differentiate $3\sin x$, but show that using the product rule gives the right result anyway. ▷ Solution, p. 123

21 The Γ function (capital Greek letter gamma) is a continuous mathematical function that has the property $\Gamma(n) = 1 \cdot 2 \cdot \ldots \cdot (n - 1)$ for n an integer. $\Gamma(x)$ is also well defined for values of x that are not integers, e.g., $\Gamma(1/2)$ happens to be $\sqrt{\pi}$. Use computer software that is capable of evaluating the Γ function to determine numerically the derivative of $\Gamma(x)$ with respect to x, at $x = 2$. (In Yacas, the function is called Gamma.)

▷ Solution, p. 123

22 For a cylinder of fixed surface area, what proportion of length to radius will give the maximum volume?

▷ Solution, p. 123

23 This problem is a variation on problem 11 on page 21. Einstein found that the equation $K = (1/2)mv^2$ for kinetic energy was only a good approximation for speeds much less than the speed of light, c. At speeds comparable to the speed of light, the correct equation is

$$K = \frac{\frac{1}{2}mv^2}{\sqrt{1 - v^2/c^2}} \quad .$$

(a) As in the earlier, simpler problem, find the power $\mathrm{d}K/\mathrm{d}t$ for an object accelerating at a steady

rate, with $v = at$.
(b) Check that your answer has the right units.
(c) Verify that the power required becomes infinite in the limit as v approaches c, the speed of light. This means that no material object can go as fast as the speed of light. ▷ Solution, p. 124

24 Prove, as claimed on page 36, that the derivative of $\ln|x|$ equals $1/x$, for both positive and negative x. ▷ Solution, p. 124

25 Use a trick similar to the one used in example 12 to prove that the power rule $\mathrm{d}(x^k)/\mathrm{d}x = kx^{k-1}$ applies to cases where k is an integer less than 0.
▷ Solution, p. 125 ⋆

26 The plane of Euclidean geometry is today often described as the set of all coordinate pairs (x, y), where x and y are real. We could instead imagine the plane F that is defined in the same way, but with x and y taken from the set of hyperreal numbers. As a third alternative, there is the plane G in which the finite hyperreals are used. In E, Euclid's parallel postulate holds: given a line and a point not on the line, there exists exactly one line passing through the point that does not intersect the line. Does the parallel postulate hold in F? In G? Is it valid to associate only E with the plane described by Euclid's axioms? ⋆

3 Integration

3.1 Definite and indefinite integrals

Because any formula can be differentiated symbolically to find another formula, the main motivation for doing derivatives numerically would be if the function to be differentiated wasn't known in symbolic form. A typical example might be a two-person network computer game, in which player A's computer needs to figure out player B's velocity based on knowledge of how her position changes over time. But in most cases, it's numerical integration that's interesting, not numerical differentiation.

As a warm-up, let's see how to do a running sum of a discrete function using Yacas. The following program computers the sum $1+2+\ldots+100$ discussed to on page 9. Now that we're writing real computer programs with Yacas, it would be a good idea to enter each program into a file before trying to run it. In fact, some of these examples won't run properly if you just start up Yacas and type them in one line at a time. If you're using Adobe Reader to read this book, you can do `Tools>Basic>Select`, select the program, copy it into a file, and then edit out the line numbers.

Example 30

```
1  n := 1;
2  sum := 0;
3  While (n<=100) [
4    sum := sum+n;
5    n := n+1;
6  ];
7  Echo(sum);
```

The semicolons are to separate one instruction from the next, and they become necessary now that we're doing real programming. Line 1 of this program defines the variable `n`, which will take on all the values from 1 to 100. Line 2 says that we haven't added anything up yet, so our running sum is zero do far. Line 3 says to keep on repeating the instructions inside the square brackets until `n` goes past 100. Line 4 updates the running sum, and line 5 updates the value of `n`. If you've never done any programming before, a statement like `n:=n+1` might seem like nonsense — how can a number equal itself plus one? But that's why we use the `:=` symbol; it says that we're redefining `n`, not stating an equation. If `n` was previously 37, then after this statement is executed, `n` will be redefined as 38. To run the program on a Linux computer, do this (assuming you saved the program in a file named `sum.yacas`):

```
% yacas -pc sum.yacas
```

```
5050
```

Here the % symbol is the computer's prompt. The result is 5,050, as expected. One way of stating this result is

$$\sum_{n=1}^{100} n = 5050 \qquad .$$

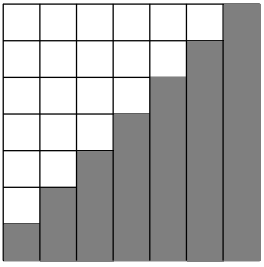

The capital Greek letter Σ, sigma, is used because it makes the "s" sound, and that's the first sound in the word "sum." The $n = 1$ below the sigma says the sum starts at 1, and the 100 on top says it ends at 100. The n is what's known as a dummy variable: it has no meaning outside the context of the sum. Figure a shows the graphical interpretation of the sum: we're adding up the areas of a series of rectangular strips. (For clarity, the figure only shows the sum going up to 7, rather than 100.)

a / Graphical interpretation of the sum 1+2+...+7.

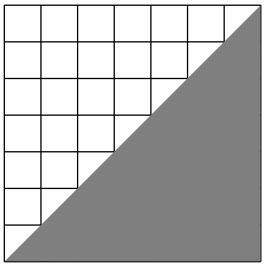

Now how about an integral? Figure b shows the graphical interpretation of what we're trying to do: find the area of the shaded triangle. This is an example we know how to do symbolically, so we can do it numerically as well, and check the answers against each other. Symbolically, the area is given by the integral. To integrate the function $\dot{x}(t) = t$, we know we need some function with a t^2 in it, since we want something whose derivative is t, and differentiation reduces the power by one. The derivative of t^2 would be $2t$ rather than t, so what we want is $x(t) = t^2/2$. Let's compute the area of the triangle that stretches along the t axis from 0 to 100: $x(100) = 100/2 = 5000$.

b / Graphical interpretation of the integral of the function $\dot{x}(t) = t$.

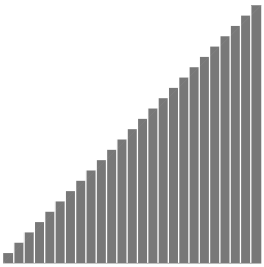

Figure c shows how to accomplish the same thing numerically. We break up the area into a whole bunch of very skinny rectangles. Ideally, we'd like to make the width of each rectangle be an infinitesimal number $\mathrm{d}x$, so that we'd be

adding up an infinite number of infinitesimal areas. In reality, a computer can't do that, so we divide up the interval from $t = 0$ to $t = 100$ into H rectangles, each with finite width $\mathrm{d}t = 100/H$. Instead of making H infinite, we make it the largest number we can without making the computer take too long to add up the areas of the rectangles.

c / Approximating the integral numerically.

Example 31

```
tmax := 100;
H := 1000;
dt := tmax/H;
sum := 0;
t := 0;
While (t<=tmax) [
  sum := N(sum+t*dt);
  t := N(t+dt);
];
Echo(sum);
```

In example 31, we split the interval from $t = 0$ to 100 into $H = 1000$ small intervals, each with width $\mathrm{d}t = 0.1$. The result is 5,005, which agrees with the symbolic result to three digits of precision. Changing H to 10,000 gives $5,000.5$, which is one more digit. Clearly as we make the number of rectangles greater and greater, we're converging to the correct result of 5,000.

In the Leibniz notation, the thing we've just calculated, by two different techniques, is written like this:

$$\int_0^{100} t \, \mathrm{d}t = 5,000$$

It looks a lot like the Σ notation, with the Σ replaces by a flattened-out letter "S." The t is a dummy variable. What I've been casually referring to as an integral is really two different but closely related things, known as the definite integral and the indefinite integral.

Definition of the indefinite integral
If $\dot{x}$ is a function, then a function x is an indefinite integral of $\dot{x}$ if, as implied by the notation, $\mathrm{d}x/\mathrm{d}t = \dot{x}$.

Interpretation: Doing an indefinite integral means doing the opposite of differentiation. All the possible indefinite integrals are the same function except for an additive constant.

Example 32

▷ Find the indefinite integral of the function $\dot{x}(t) = t$.

▷ Any function of the form

$$x(t) = t^2/2 + c \qquad ,$$

where c is a constant, is an indefinite integral of this function, since its derivative is t.

Definition of the definite integral
If $\dot{x}$ is a function, then the definite integral of $\dot{x}$ from a to b is defined as

$$\int_a^b \dot{x}(t)\mathrm{d}t = \lim_{H\to\infty} \sum_{i=0}^{H} \dot{x}\left(a + i\Delta t\right) \qquad ,$$

where $\Delta t = (b-a)/H$.

Interpretation: What we're calculating is the area under the graph of $\dot{x}$, from a to b. (If the graph dips below the t axis, we interpret the area between it and the axis as a negative area.) The thing inside the limit is a calculation like the one done in example 31, but generalized to $a \neq 0$. If H was infinite, then Δt would be an infinitesimal number $\mathrm{d}t$.

3.2 The fundamental theorem of calculus

The fundamental theorem of calculus
Let x be an indefinite integral of $\dot{x}$, and let $\dot{x}$ be a continuous function (one whose graph is a single connected curve). Then

$$\int_a^b \dot{x}(t)\mathrm{d}t = x(b) - x(a) \qquad .$$

Interpretation: In the simple examples we've been doing so far, we were able to choose an indefinite integral such that $x(0) = 0$. In that case, $x(t)$ is interpreted as the area from 0 to t, so in the expression $x(b) - x(a)$, we're taking the area from 0 to a, but subtracting out the area from 0 to b, which gives the area from a to b. If we choose an indefinite integral with a different c, the c's will just cancel out anyway in the difference $x(b) - x(a)$.

The fundamental theorem is proved on page 107.

Example 33

▷ Interpret the indefinite integral

$$\int_1^2 \frac{1}{t}\,\mathrm{d}t \qquad .$$

graphically; then evaluate it it both symbolically and numerically, and check that the two results are consistent.

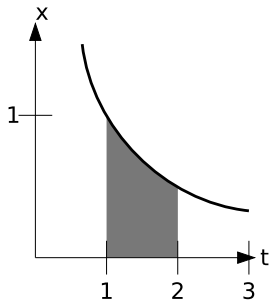

▷ Figure d shows the graphical interpretation. The numerical calculation requires a trivial variation on the program from example 31:

```
a := 1;
b := 2;
H := 1000;
dt := (b-a)/H;
```

d / The indefinite integral $\int_1^2 (1/t)\mathrm{d}t$.

```
sum := 0;
t := a;
While (t<=b) [
  sum := N(sum+(1/t)*dt);
  t := N(t+dt);
];
Echo(sum);
```

The result is 0.693897243, and increasing H to 10,000 gives 0.6932221811, so we can be fairly confident that the result equals 0.693, to 3 decimal places.

Symbolically, the indefinite integral is $x = \ln t$. Using the fundamental theorem of calculus, the area is $\ln 2 - \ln 1 \approx 0.693147180559945$.

Judging from the graph, it looks plausible that the shaded area is about 0.7.

This is an interesting example, because the natural log blows up to negative infinity as t approaches 0, so it's not possible to add a constant onto the indefinite integral and force it to be equal to 0 at $t = 0$. Nevertheless, the fundamental theorem of calculus still works.

3.3 Properties of the integral

Let f and g be two functions of x, and let c be a constant. We already know that for derivatives,

$$\frac{\mathrm{d}}{\mathrm{d}x}(f+g) = \frac{\mathrm{d}f}{\mathrm{d}x} + \frac{\mathrm{d}g}{\mathrm{d}x}$$

and

$$\frac{\mathrm{d}}{\mathrm{d}x}(cf) = c\frac{\mathrm{d}f}{\mathrm{d}x} \qquad .$$

But since the indefinite integral is just the operation of undoing a derivative, the same kind of rules must hold true for indefinite integrals as well:

$$\int (f+g)\mathrm{d}x = \int f\mathrm{d}x + \int g\mathrm{d}x$$

and

$$\int (cf)\mathrm{d}x = c\int f\mathrm{d}x \qquad .$$

And since a definite integral can be found by plugging in the upper and lower limits of integration into the indefinite integral, the same properties must be true of definite integrals as well.

Example 34

▷ Evaluate the indefinite integral

$$\int (x + 2\sin x)\mathrm{d}x \qquad .$$

▷ Using the additive property, the integral becomes

$$\int x\mathrm{d}x + \int 2\sin x\mathrm{d}x \qquad .$$

Then the property of scaling by a constant lets us change this to

$$\int x\mathrm{d}x + 2\int \sin x\mathrm{d}x \qquad .$$

We need a function whose derivative is x, which would be $x^2/2$, and one whose derivative is $\sin x$, which must be $-\cos x$, so the result is

$$\frac{1}{2}x^2 - 2\cos x + c \qquad .$$

3.4 Applications

Averages

In the story of Gauss's problem of adding up the numbers from 1 to 100, one interpretation of the result, 5,050, is that the average of all the numbers from 1 to 100 is 50.5. This is the ordinary definition of an average: add up all the things you have, and divide by the number of things. (The result in this example makes sense, because half the numbers are from 1 to 50, and half are from 51 to 100, so the average is half-way between 50 and 51.)

Similarly, a definite integral can also be thought of as a kind of average. In general, if y is a function of x, then the average, or mean, value of y on the interval from $x = a$ to b can be defined as

$$\bar{y} = \frac{1}{b-a}\int_a^b y\,\mathrm{d}x \qquad .$$

In the continuous case, dividing by $b - a$ accomplishes the same thing as dividing by the number of things in the discrete case.

Example 35

▷ Show that the definition of the average makes sense in the case where the function is a constant.

▷ If y is a constant, then we can take it outside of the integral, so

$$\begin{aligned}\bar{y} &= \frac{1}{b-a}y\int_a^b 1\,\mathrm{d}x \\ &= \frac{1}{b-a}y\,x\big|_a^b \\ &= \frac{1}{b-a}y(b-a) \\ &= y\end{aligned}$$

Example 36

▷ Find the average value of the function $y = x^2$ for values of x ranging from 0 to 1.

$$\begin{aligned}\bar{y} &= \frac{1}{1-0}\int_0^1 x^2\,\mathrm{d}x \\ &= \frac{1}{3}x^3\Big|_0^1 \\ &= \frac{1}{3}\end{aligned}$$

The mean value theorem

If the continuous function $y(x)$ has the average value $\bar{y}$ on the interval from $x = a$ to b, then y attains its average value at least once in that interval, i.e., there exists ξ with $a < \xi < b$ such that $y(\xi) = \bar{y}$.

The mean value theorem is proved on page 108.

Example 37

▷ Verify the mean value theorem for $y = x^2$ on the interval from 0 to 1.

▷ The mean value is 1/3, as shown in example 36. This value is achieved at $x = \sqrt{1/3} = 1/\sqrt{3}$, which lies between 0 and 1.

Work

In physics, work is a measure of the amount of energy transferred by a force; for example, if a horse sets a wagon in motion, the horse's force on the wagon is putting some energy of motion into the wagon. When a force F acts on an object that moves in the direction of the force by an infinitesimal distance $\mathrm{d}x$, the infinitesimal work done is $\mathrm{d}W = F\mathrm{d}x$. Integrating both sides, we have $W = \int_a^b F\mathrm{d}x$, where the force may depend on x, and a and b represent the initial and final positions of the object.

Example 38

▷ A spring compressed by an amount x relative to its relaxed length provides a force $F = kx$. Find the amount of work that must be done in order to compress the spring from $x = 0$ to $x = a$. (This is the amount of energy stored in the spring, and that energy will later be released into the toy bullet.)

▷

$$\begin{aligned} W &= \int_0^a F\mathrm{d}x \\ &= \int_0^a kx\mathrm{d}x \\ &= \frac{1}{2}kx^2\Big|_0^a \\ &= \frac{1}{2}ka^2 \end{aligned}$$

The reason W grows like a^2, not just like a, is that as the spring is compressed more, more and more effort is required in order to compress it.

Probability

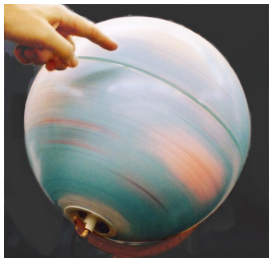

Mathematically, the probability that something will happen can be specified with a number ranging from 0 to 1, with 0 representing impossibility and 1 representing certainty. If you flip a coin, heads and tails both have probabilities of 1/2. The sum of the probabilities of all the possible outcomes has to have probability 1. This is called *normalization*.

e / Normalization: the probability of picking land plus the probability of picking water adds up to 1.

So far we've discussed random processes having only two possible

outcomes: yes or no, win or lose, on or off. More generally, a random process could have a result that is a number. Some processes yield integers, as when you roll a die and get a result from one to six, but some are not restricted to whole numbers, e.g., the height of a human being, or the amount of time that a uranium-238 atom will exist before undergoing radioactive decay. The key to handling these continuous random variables is the concept of the area under a curve, i.e., an integral.

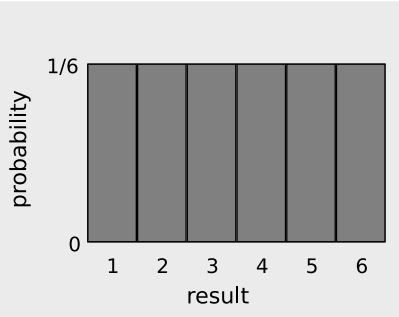

f / Probability distribution for the result of rolling a single die.

Consider a throw of a die. If the die is "honest," then we expect all six values to be equally likely. Since all six probabilities must add up to 1, then probability of any particular value coming up must be 1/6. We can summarize this in a graph, f. Areas under the curve can be interpreted as total probabilities. For instance, the area under the curve from 1 to 3 is $1/6+1/6+1/6 = 1/2$, so the probability of getting a result from 1 to 3 is 1/2. The function shown on the graph is called the probability distribution.

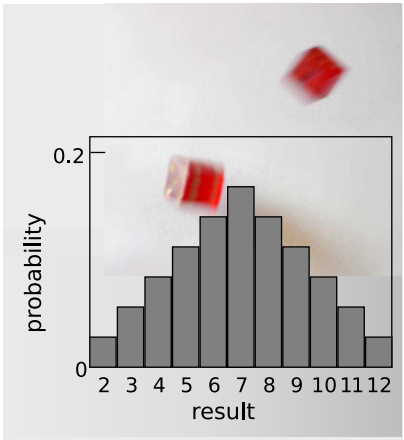

g / Rolling two dice and adding them up.

Figure g shows the probabilities of various results obtained by rolling two dice and adding them together, as in the game of craps. The probabilities are not all the same. There is a small probability of getting a two, for example, because there is only one way to do it, by rolling a one and then another one. The probability of rolling a seven is high because there are six different ways to do it: 1+6, 2+5, etc.

If the number of possible outcomes is large but finite, for example the number of hairs on a dog, the graph would start to look like a smooth curve rather than a ziggurat.

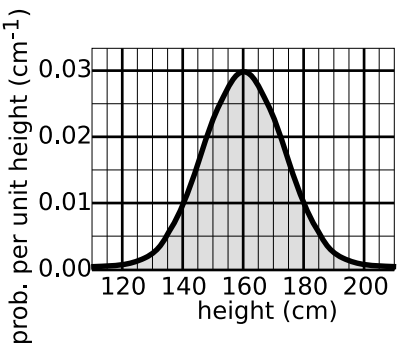

What about probability distributions for random numbers that are not integers? We can no longer make a graph with probability on the y axis, because the probability of getting a given exact number is typically zero. For instance, there is zero probability that a person will be *exactly* 200 cm tall, since there are infinitely many possible results that are close to 200 but not exactly two, for example 199.99999996876876587 66. It doesn't usually make sense, therefore, to talk about the probability of a single numerical result, but it does make sense to talk about the probability of a certain range of results. For instance, the probability that a randomly chosen person will be more than 170 cm and less than 200 cm in height is a perfectly reasonable thing to discuss. We can still summarize the probability information on a graph, and we can still interpret areas under the curve as probabilities.

h / A probability distribution for human height.

But the y axis can no longer be a unitless probability scale. In the example of human height, we want the x axis to have units of meters, and we want areas under the curve to be unitless probabilities. The area of a single square on the graph paper is then

$$\begin{aligned}&\text{(unitless area of a square)}\\ &\quad = \text{(width of square}\\ &\quad\quad \text{with distance units)}\\ &\quad \times \text{(height of square)} \quad .\end{aligned}$$

If the units are to cancel out, then the height of the square must evidently be a quantity with units of inverse centimeters. In other words, the y axis of the graph is to be interpreted as probability per unit height, not probability.

Another way of looking at it is that the y axis on the graph gives a derivative, $\mathrm{d}P/\mathrm{d}x$: the infinitesimally small probability that x will lie in the infinitesimally small range covered by $\mathrm{d}x$.

Example 39

▷ A computer language will typically have a built-in subroutine that produces a fairly random number that is equally likely to take on any value in the range from 0 to 1. If you take the absolute value of the difference between two such numbers, the probability distribution is of the form $\mathrm{d}P/\mathrm{d}x = k(1-x)$. Find the value of the constant k that is required by normalization.

▷

$$
\begin{aligned}
1 &= \int_0^1 k(1-x)\,\mathrm{d}x \\
&= kx - \frac{1}{2}kx^2\Big|_0^1 \\
&= k - k/2 \\
k &= 2
\end{aligned}
$$

Self-Check

Compare the number of people with heights in the range of 130-135 cm to the number in the range 135-140. ▷ Answer, p. 111

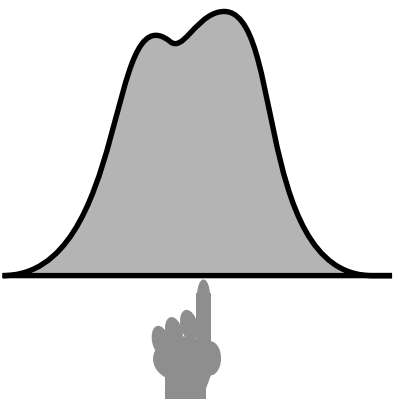

i / The average can be interpreted as the balance point of the probability distribution.

When one random variable is related to another in some mathematical way, the chain rule can be used to relate their probability distributions.

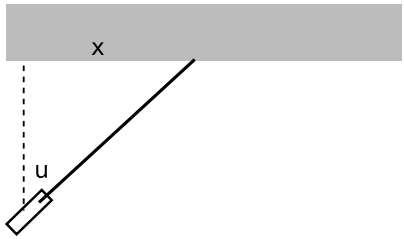

j / Example 40.

Example 40

▷ A laser is placed one meter away from a wall, and spun on the ground to give it a random direction, but if the angle u shown in figure j doesn't come out in the range from 0 to $\pi/2$, the laser is spun again until an angle in the desired range is obtained. Find the probability distribution of the distance x shown in the figure. The derivative $\mathrm{d}\tan^{-1} z/\mathrm{d}z = 1/(1+z^2)$ will be required (see example 49, page 72).

▷ Since any angle between 0 and $\pi/2$ is equally likely, the probability distribution $\mathrm{d}P/\mathrm{d}u$ must be a constant, and normalization tells us that the constant must be $\mathrm{d}P/\mathrm{d}u = 2/\pi$.

The laser is one meter from the wall, so the distance x, measured in meters, is given by $x = \tan u$. For the probability distribution of x, we have

$$
\begin{aligned}
\frac{\mathrm{d}P}{\mathrm{d}x} &= \frac{\mathrm{d}P}{\mathrm{d}u}\cdot\frac{\mathrm{d}u}{\mathrm{d}x} \\
&= \frac{2}{\pi}\cdot\frac{\mathrm{d}\tan^{-1} x}{\mathrm{d}x} \\
&= \frac{2}{\pi(1+x^2)}
\end{aligned}
$$

Note that the range of possible values of x theoretically extends from 0 to infinity. Problem 6 on page 92 deals with this.

If the next Martian you meet asks you, "How tall is an adult human?," you will probably reply with a statement about the average human height, such as "Oh, about 5 feet 6 inches." If you wanted to explain a little more, you could say, "But that's only an average. Most people are somewhere between 5 feet and 6 feet tall." Without bothering to draw the relevant bell curve for your new extraterrestrial acquaintance, you've summarized the relevant information by giving an average and a typical range of variation. The average of a probability distribution can be defined geometrically as the horizontal position at which it could be balanced if it was constructed out of cardboard, i. This is a different way of working with averages than the one we did earlier. Before, had a graph of y versus x, we implicitly assumed that all values of x were equally likely, and we found an average value of y. In this new method using probability distributions, the variable we're averaging is on the x axis, and the y axis tells us the relative probabilities of the various x values.

For a discrete-valued variable with n possible values, the average would be

$$\bar{x} = \sum_{i=0}^{n} x\, P(x) \qquad ,$$

and in the case of a continuous variable, this becomes an integral,

$$\bar{x} = \int_a^b x\, \frac{\mathrm{d}P}{\mathrm{d}x}\, \mathrm{d}x \qquad .$$

Example 41

▷ For the situation described in example 39, find the average value of x.

▷

$$\begin{aligned}
\bar{x} &= \int_0^1 x\, \frac{\mathrm{d}P}{\mathrm{d}x}\, \mathrm{d}x \\
&= \int_0^1 x \cdot 2(1-x)\, \mathrm{d}x \\
&= 2\int_0^1 (x - x^2)\, \mathrm{d}x \\
&= 2\left(\frac{1}{2}x^2 - \frac{1}{3}x^3\right)\Big|_0^1 \\
&= \frac{1}{3}
\end{aligned}$$

Sometimes we don't just want to know the average value of a certain variable, we also want to have some idea of the amount of variation above and below the average. The most common way of measuring this is the *standard deviation*, defined by

$$\sigma = \sqrt{\int_a^b (x-\bar{x})^2\, \frac{\mathrm{d}P}{\mathrm{d}x}\, \mathrm{d}x} \qquad .$$

The idea here is that if there was no variation at all above or below the average, then the quantity

$(x - \bar{x})$ would be zero whenever $\mathrm{d}P/\mathrm{d}x$ was nonzero, and the standard deviation would be zero. The reason for taking the square root of the whole thing is so that the result will have the same units as x.

Example 42

▷ For the situation described in example 39, find the standard deviation of x.

▷ The square of the standard deviation is

$$\begin{aligned}\sigma^2 &= \int_0^1 (x - \bar{x})^2 \frac{\mathrm{d}P}{\mathrm{d}x}\,\mathrm{d}x \\ &= \int_0^1 (x - 1/3)^2 \cdot 2(1 - x)\,\mathrm{d}x \\ &= 2\int_0^1 \left(-x^3 + \frac{5}{3}x^2 - \frac{7}{9}x + \frac{1}{9}\right)\,\mathrm{d}x \\ &= \frac{1}{18} \qquad ,\end{aligned}$$

so the standard deviation is

$$\begin{aligned}\sigma &= \frac{1}{\sqrt{18}} \\ &\approx 0.236\end{aligned}$$

Problems

1 Write a computer program similar to the one in example 33 on page 54 to evaluate the definite integral

$$\int_0^1 e^{x^2} \qquad .$$

▷ Solution, p. 125

2 Evaluate the integral

$$\int_0^{2\pi} \sin x \, \mathrm{d}x \qquad ,$$

and draw a sketch to explain why your result comes out the way it does. ▷ Solution, p. 125

3 Sketch the graph that represents the definite integral

$$\int_0^2 -x^2 + 2x \qquad ,$$

and estimate the result roughly from the graph. Then evaluate the integral exactly, and check against your estimate.

▷ Solution, p. 126

4 Make a rough guess as to the average value of $\sin x$ for $0 < x < \pi$, and then find the exact result and check it against your guess.

▷ Solution, p. 127

5 Show that the mean value theorem's assumption of continuity is necessary, by exhibiting a discontinuous function for which the theorem fails. ▷ Solution, p. 127

6 Show that the fundamental theorem of calculus's assumption of continuity for $\dot{x}$ is necessary, by exhibiting a discontinuous function for which the theorem fails.

▷ Solution, p. 127

7 Sketch the graphs of $y = x^2$ and $y = \sqrt{x}$ for $0 \le x \le 1$. Graphically, what relationship should exist between the integrals $\int_0^1 x^2 \, \mathrm{d}x$ and $\int_0^1 \sqrt{x} \, \mathrm{d}x$? Compute both integrals, and verify that the results are related in the expected way.

8

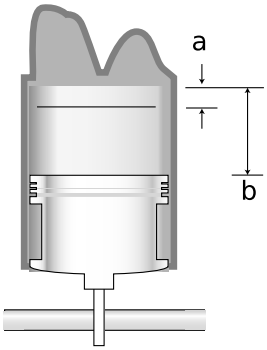

In a gasoline-burning car engine, the exploding air-gas mixture makes a force on the piston, and the force tapers off as the piston expands, allowing the gas to expand. (a) In the approximation $F = k/x$, where x is the position of the piston, find the work done on the piston as it travels from $x = a$ to $x = b$, and show that the result only depends on the ratio b/a. This ratio is known as the compression ratio of the engine. (b) A better approximation, which takes into account the cooling of the air-gas mixture as it expands, is $F = kx^{-1.4}$. Compute the work done in this case.

9 A certain variable x varies randomly from -1 to 1, with probability distribution $\mathrm{d}P/\mathrm{d}x = k\left(1 - x^2\right)$.
(a) Determine k from the requirement of normalization.
(b) Find the average value of x.
(c) Find its standard deviation.

Problem 8.

10 A perfectly elastic ball bounces up and down forever, always coming back up to the same height h. Find its average height. ⋆

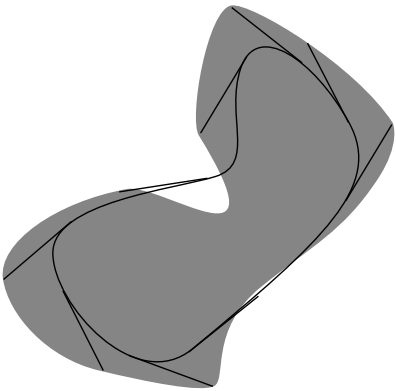

Problem 11.

11 The figure shows a curve with a tangent line segment of length 1 that sweeps around it, forming a new curve that is usually outside the old one. Prove Holditch's theorem, which states that the new curve's area differs from the old one's by π. (This is an example of a result that is much more difficult to prove without making use of infinitesimals.) ⋆

4 Techniques

4.1 Newton's method

In the 1958 science fiction novel **Have Space Suit — Will Travel**, by Robert Heinlein, Kip is a high school student who wants to be an engineer, and his father is trying to convince him to stretch himself more if he wants to get anything out of his education:

"Why did Van Buren fail of re-election? How do you extract the cube root of eighty-seven?"

Van Buren had been a president; that was all I remembered. But I could answer the other one. "If you want a cube root, you look in a table in the back of the book."

Dad sighed. "Kip, do you think that table was brought down from on high by an archangel?"

We no longer use tables to compute roots, but how does a pocket calculator do it? A technique called Newton's method allows us to calculate the inverse of any function efficiently, including cases that aren't preprogrammed into a calculator. In the example from the novel, we know how to calculate the function $y = x^3$ fairly accurately and quickly for any given value of x, but we want to turn the equation around and find x when $y = 87$. We start with a rough mental guess: since $4^3 = 64$ is a little too small, and $5^3 = 125$ is much too big, we guess $x \approx 4.3$. Testing our guess, we have $4.3^3 = 79.5$. We want y to get bigger by 7.5, and we can use calculus to find approximately how much bigger x needs to get in order to accomplish that:

$$\begin{aligned}\Delta x &= \frac{\Delta x}{\Delta y}\Delta y \\ &\approx \frac{\mathrm{d}x}{\mathrm{d}y}\Delta y \\ &= \frac{\Delta y}{\mathrm{d}y/\mathrm{d}x} \\ &= \frac{\Delta y}{3x^2} \\ &= \frac{\Delta y}{3x^2} \\ &= 0.14\end{aligned}$$

Increasing our value of x to $4.3 + 0.14 = 4.44$, we find that $4.44^3 = 87.5$ is a pretty good approximation to 87. If we need higher precision, we can go through the process again with $\Delta y = -0.5$, giving

$$\begin{aligned}\Delta x &\approx \frac{\Delta y}{3x^2} \\ &= 0.14 \\ x &= 4.43 \\ x^3 &= 86.9 \qquad .\end{aligned}$$

This second iteration gives an excellent approximation.

Example 43

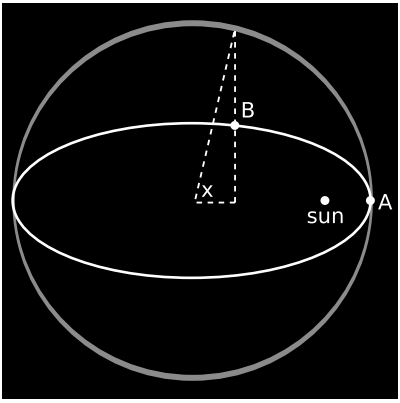

▷ Figure 43 shows the astronomer Johannes Kepler's analysis of the motion

a / Example 43.

of the planets. The ellipse is the orbit of the planet around the sun. At $t = 0$, the planet is at its closest approach to the sun, A. At some later time, the planet is at point B. The angle x (measured in radians) is defined with reference to the imaginary circle encompassing the orbit. Kepler found the equation

$$2\pi\frac{t}{T} = x - e\sin x \qquad ,$$

where the period, T, is the time required for the planet to complete a full orbit, and the eccentricity of the ellipse, e, is a number that measures how much it differs from a circle. The relationship is complicated because the planet speeds up as it falls inward toward the sun, and slows down again as it swings back away from it.

The planet Mercury has $e = 0.206$. Find the angle x when Mercury has completed 1/4 of a period.

▷ We have

$$y = x - (0.206)\sin x \qquad ,$$

and we want to find x when $y = 2\pi/4 = 1.57$. As a first guess, we try $x = \pi/2$ (90 degrees), since the eccentricity of Mercury's orbit is actually much smaller than the example shown in the figure, and therefore the planet's speed doesn't vary all that much as it goes around the sun. For this value of x we have $y = 1.36$, which is too small by 0.21.

$$\begin{aligned}\Delta x &\approx \frac{\Delta y}{\mathrm{d}y/\mathrm{d}x}\\ &= \frac{0.21}{1-(0.206)\cos x}\\ &= 0.21\end{aligned}$$

(The derivative $\mathrm{d}y/\mathrm{d}x$ happens to be 1 at $x = \pi/2$.) This gives a new value of x, 1.57+.21=1.78. Testing it, we have $y = 1.58$, which is correct to within rounding errors after only one iteration. (We were only supplied with a value of e accurate to three significant figures, so we can't get a result with precision better than about that level.)

4.2 Implicit differentiation

We can differentiate any function that is written as a formula, and find a result in terms of a formula. However, sometimes the original problem can't be written in any nice way as a formula. For example, suppose we want to find $\mathrm{d}y/\mathrm{d}x$ in a case where the relationship between x and y is given by the following equation:

$$y^7 + y = x^7 + x^2 \qquad .$$

There is no equivalent of the quadratic formula for seventh-order polynomials, so we have no way to solve for one variable in terms of the other in order to differentiate it. However, we can still find $\mathrm{d}y/\mathrm{d}x$ in terms of x and y. Suppose we let x grow to $x + \mathrm{d}x$. Then for example the x^2 term will grow to $(x+\mathrm{d}x)^2 = x+2\mathrm{d}x+\mathrm{d}x^2$. The squared infinitesimal is negligible, so the increase in x^2 was really just $2\mathrm{d}x$, and we've really just computer the derivative of x^2 with respect to x and multiplied it by $\mathrm{d}x$. In symbols,

$$\begin{aligned}\mathrm{d}(x^2) &= \frac{\mathrm{d}(x^2)}{\mathrm{d}x}\cdot\mathrm{d}x \\ &= 2x\,\mathrm{d}x \qquad .\end{aligned}$$

That is, the change in x^2 is $2x$ times the change in x. Doing this to both sides of the original equation, we have

$$\begin{aligned}\mathrm{d}(y^7+y) &= \mathrm{d}(x^7+x^2) \\ 7y^6\,\mathrm{d}y + 1\,\mathrm{d}y &= 7x^6\,\mathrm{d}x + 2x\,\mathrm{d}x \\ (7y^6+1)\mathrm{d}y &= (7x^6+2x)\mathrm{d}x \\ \frac{\mathrm{d}y}{\mathrm{d}x} &= \frac{7y^6+1}{7x^6+2x} \qquad .\end{aligned}$$

This still doesn't give us a formula for the derivative in terms of x alone, but it's not entirely useless. For instance, if we're given a numerical value of x, we can always use Newton's method to find y, and then evaluate the derivative.

4.3 Taylor series

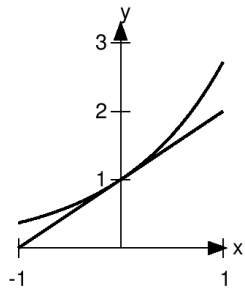

If you calculate $e^{0.1}$ on your calculator, you'll find that it's very close to 1.1. This is because the tangent line at $x = 0$ on the graph of e^x has a slope of 1 ($\mathrm{d}e^x/\mathrm{d}x = e^x = 1$ at $x = 0$), and the tangent line is a good approximation to the exponential curve as long as we don't get too far away from the point of tangency.

b / The function e^x, and the tangent line at $x = 0$.

How big is the error? The actual value of $e^{0.1}$ is $1.10517091807565\ldots$, which differs from 1.1 by about 0.005. If we go farther from the point of tangency, the approximation gets worse. At $x = 0.2$, the error is about 0.021, which is about four times bigger. In other words, doubling x seems to roughly quadruple the error, so the error is proportional to x^2; it seems to be about $x^2/2$. Well, if we want a handy-dandy, super-accurate estimate of e^x for small values of x, why not just account for this error. Our new and improved

estimate is

$$e^x \approx 1 + x + \frac{1}{2}x^2$$

for small values of x.

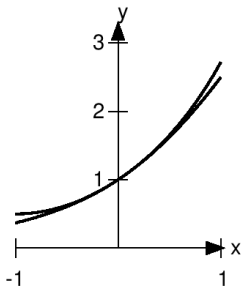

c / The function e^x, and the approximation $1 + x + x^2/2$.

Figure c shows that the approximation is now extremely good for sufficiently small values of x. The difference is that whereas $1 + x$ matched both the y-intercept and the slope of the curve, $1+x+x^2/2$ matches the curvature as well. Recall that the second derivative is a measure of curvature. The second derivatives of the function and its approximation are

$$\frac{\mathrm{d}}{\mathrm{d}x}e^x = 1$$
$$\frac{\mathrm{d}}{\mathrm{d}x}\left(1 + x + \frac{1}{2}x^2\right) = 1$$

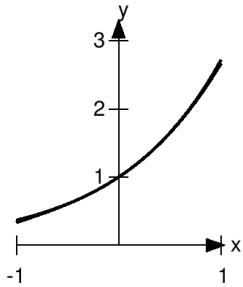

We can do even better. Suppose we want to match the third derivatives. All the derivatives of e^x, evaluated at $x = 0$, are 1, so we

d / The function e^x, and the approximation $1 + x + x^2/2 + x^3/6$.

just need to add on a term proportional to x^3 whose third derivative is one. Taking the first derivative will bring down a factor of 3 in front, and taking and the second derivative will give a 2, so to cancel these out we need the third-order term to be $(1/2)(1/3)$:

$$e^x \approx 1 + x + \frac{1}{2}x^2 + \frac{1}{2 \cdot 3}x^3$$

Figure d shows the result. For a significant range of x values close to zero, the approximation is now so good that we can't even see the difference between the two functions on the graph.

On the other hand, figure e shows that the cubic approximation for somewhat larger negative and positive values of x is poor — worse, in fact, than the linear approximation, or even the constant approximation $e^x = 1$. This is to be expected, because any polynomial will blow up to either positive or negative infinity as x approaches negative infinity, whereas

the function e^x is supposed to get very close to zero for large negative x. The idea here is that derivatives are *local* things: they only measure the properties of a function very close to the point at which they're evaluated, and they don't necessarily tell us anything about points far away.

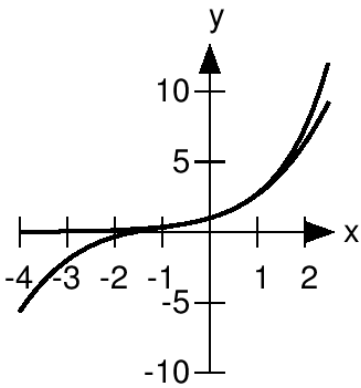

e / The function e^x, and the approximation $1 + x + x^2/2 + x^3/6$, on a wider scale.

It's a remarkable fact, then, that by taking enough terms in a polynomial approximation, we can always get as good an approximation to e^x as necessary — it's just that a large number of terms may be required for large values of x. In other words, the *infinite series*

$$1 + x + \frac{1}{2}x^2 + \frac{1}{2 \cdot 3}x^3 + \ldots$$

always gives exactly e^x. But what is the pattern here that would allows us to figure out, say, the fourth-order and fifth-order terms that were swept under the rug with the symbol "..."? Let's do the fifth-order term as an example. The point of adding in a fifth-order term is to make the fifth derivative of the approximation equal to the fifth derivative of e^x, which is 1. The first, second, ... derivatives of x^5 are

$$\begin{aligned}
\frac{\mathrm{d}}{\mathrm{d}x}x^5 &= 5x^4 \\
\frac{\mathrm{d}^2}{\mathrm{d}x^2}x^5 &= 5 \cdot 4x^3 \\
\frac{\mathrm{d}^3}{\mathrm{d}x^3}x^5 &= 5 \cdot 4 \cdot 3x^2 \\
\frac{\mathrm{d}^4}{\mathrm{d}x^4}x^5 &= 5 \cdot 4 \cdot 3 \cdot 2x \\
\frac{\mathrm{d}^5}{\mathrm{d}x^5}x^5 &= 5 \cdot 4 \cdot 3 \cdot 2 \cdot 1
\end{aligned}$$

The notation for a product like $1 \cdot 2 \cdot \ldots \cdot n$ is $n!$, read "n factorial." So to get a term for our polynomial whose fifth derivative is 1, we need $x^5/5!$. The result for the infinite series is

$$e^x = \sum_{n=0}^{\infty} \frac{x^n}{n!} \qquad ,$$

where the special case of $0! = 1$ is assumed.[1] This is called the *Taylor series* for e^x, evaluated around $x = 0$, and it's true, although I haven't proved it, that this particular Taylor series always converges to e^x, no matter how far x is from zero.

[1] This makes sense, because, for example, 4!=5!/5, 3!=4!/4, etc., so we should have 0!=1!/1.

A Taylor series can be used to approximate other functions besides e^x, and when you ask your calculator to evaluate a function such as a sine or a cosine, it may actually be using a Taylor series to do it. In general, the Taylor series around $x = 0$ for a function y is

$$T_0(x) = \sum_{n=0}^{\infty} a_n x^n \qquad ,$$

where the condition for equality of the nth order derivative is

$$a_n = \frac{1}{n!} \frac{\mathrm{d}^n y}{\mathrm{d}x^n}\bigg|_{x=0} \qquad .$$

Here the notation $|_{x=0}$ means that the derivative is to be evaluated at $x = 0$.

Example 44

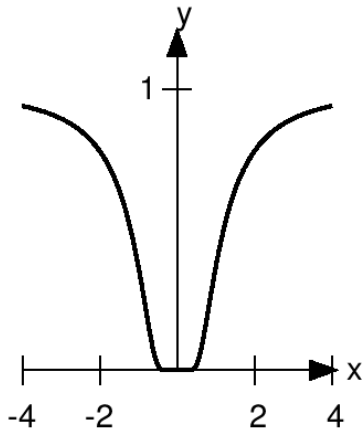

The function $y = e^{-1/x^2}$, shown in figure f, never converges to its Taylor series, except at $x = 0$. This is because the Taylor series for this function, evaluated around $x = 0$ is exactly zero! At $x = 0$, we have $y = 0$, $\mathrm{d}y/\mathrm{d}x = 0$, $\mathrm{d}^2y/\mathrm{d}x^2 = 0$, and so on for every derivative. The zero function matches the function $y(x)$ and all its derivatives to all orders, and yet is useless as an approximation to $y(x)$.

In general, every function's Taylor series around $x = 0$ converges to the function for all values of x in the range defined by $|x| < r$, where r is some number, known as the radius of convergence. For the function e^x, the radius of convergence happens to be infinite, whereas for e^{-1/x^2} it's zero.

f / The function e^{-1/x^2} never converges to its Taylor series.

A function's Taylor series doesn't have to be evaluated around $x = 0$. The Taylor series around some other center $x = c$ is given by

$$T_c(x) = \sum_{n=0}^{\infty} a_n (x-c)^n \qquad ,$$

where

$$\frac{a_n}{n!} = \frac{\mathrm{d}^n y}{\mathrm{d}x^n}\bigg|_{x=c} \qquad .$$

Example 45

▷ Find the Taylor series of $y = \sin x$, evaluated around $x = 0$.

▷ The first few derivatives are

$$\frac{d}{dx}\sin x = \cos x$$
$$\frac{d^2}{dx^2}\sin x = -\sin x$$
$$\frac{d^3}{dx^3}\sin x = -\cos x$$
$$\frac{d^4}{dx^4}\sin x = \sin x$$
$$\frac{d^5}{dx^5}\sin x = \cos x$$

We can see that there will be a cycle of sin, cos, $-\sin$, and $-\cos$, repeating indefinitely. Evaluating these derivatives at $x = 0$, we have 0, 1, 0, -1, ... All the even-order terms of the series are zero, and all the odd-order terms are $\pm 1/n!$. The result is

$$\sin x = x - \frac{1}{3!}x^3 + \frac{1}{5!}x^5 - \dots \quad .$$

The linear term is the familiar small-angle approximation $\sin x \approx x$.

The radius of convergence of this series turns out to be infinite. Intuitively the reason for this is that the factorials grow extremely rapidly, so that the successive terms in the series eventually start diminish quickly, even for large values of x.

Example 46

▷ Find the Taylor series of $y = 1/(1-x)$ around $x = 0$, and see what you can say about its radius of convergence.

▷ Rewriting the function as $y = (1 - x)^{-1}$ and applying the chain rule, we have

$$y|_{x=0} = 1$$
$$\left.\frac{dy}{dx}\right|_{x=0} = (1-x)^{-2}\Big|_{x=0} = 1$$
$$\left.\frac{d^2y}{dx^2}\right|_{x=0} = 2(1-x)^{-3}\Big|_{x=0} = 2$$
$$\left.\frac{d^3y}{dx^3}\right|_{x=0} = 2\cdot 3(1-x)^{-4}\Big|_{x=0} = 2\cdot 3$$
$$\dots$$

The pattern is that the nth derivative is $n!$. The Taylor series therefore has $a_n = n!/n! = 1$:

$$\frac{1}{1-x} = 1 + x + x^2 + x^3 + \dots$$

The radius of convergence of this series definitely can't be greater than 1, since for $x = 1$ the series is $1 + 1 + 1 + \dots$, which grows indefinitely without ever converging to a specific number. Likewise for $x = -1$ the series becomes $1 - 1 + 1 - 1 + \dots$, which oscillates back and forth rather than converging. Intuitively we can see a couple of hints as to why this happens: (1) The function $1/(1-x)$ itself misbehaves at $x = 1$, blowing up to infinity; (2) The only way a series can get closer and closer to a finite value is if the absolute values of the terms decrease, and decrease sufficiently rapidly. But the coefficients a_n of this Taylor series don't decrease with n, so so the only way the absolute values of the terms can decrease is for $|x| < 1$.

4.4 Methods of integration

Change of variable

Sometimes and unfamiliar-looking integral can be made into a familiar one by substituting a a new variable for an old one. For example, we know how to integrate $1/x$ — the answer is $\ln x$ — but what about

$$\int \frac{\mathrm{d}x}{2x+1} \qquad ?$$

Let $u = 2x + 1$. Differentiating both sides, we have $\mathrm{d}u = 2\mathrm{d}x$, or $\mathrm{d}x = \mathrm{d}u/2$, so

$$\begin{aligned}\int \frac{\mathrm{d}x}{2x+1} &= \int \frac{\mathrm{d}u/2}{u} \\ &= \frac{1}{2}\ln u + c \\ &= \frac{1}{2}\ln(2x+1) + c \qquad .\end{aligned}$$

In the case of a definite integral, we have to remember to change the limits of integration to reflect the new variable.

Example 47

▷ Evaluate $\int_3^4 \mathrm{d}x/(2x+1)$.

▷ As before, let $u = 2x + 1$.

$$\begin{aligned}\int_{x=3}^{x=4} \frac{\mathrm{d}x}{2x+1} &= \int_{u=7}^{u=9} \frac{\mathrm{d}u/2}{u} \\ &= \frac{1}{2}\ln u\Big|_{u=7}^{u=9}\end{aligned}$$

Here the notation $|_{u=7}^{u=9}$ means to evaluate the function at 7 and 9, and subtract the former from the latter. The result is

$$\begin{aligned}\int_{x=3}^{x=4} \frac{\mathrm{d}x}{2x+1} &= \frac{1}{2}(\ln 9 - \ln 7) \\ &= \frac{1}{2}\ln\frac{9}{7} \qquad .\end{aligned}$$

Sometimes, as in the next example, a clever substitution is the secret to doing a seemingly impossible integral.

Example 48

▷ Evaluate

$$\int \frac{e^{\sqrt{x}}}{\sqrt{x}}\mathrm{d}x \qquad .$$

▷ The only hope for reducing this to a form we can do is to let $u = \sqrt{x}$. Then $\mathrm{d}x = \mathrm{d}(u^2) = 2u\mathrm{d}u$, so

$$\begin{aligned}\int \frac{e^{\sqrt{x}}}{\sqrt{x}}\mathrm{d}x &= \int \frac{e^u}{u}\cdot 2u\,\mathrm{d}u \\ &= 2\int e^u\mathrm{d}u \\ &= 2e^u \\ &= 2e^{\sqrt{x}} \qquad .\end{aligned}$$

Example 48 really isn't so tricky, since there was only one logical choice for the substitution that had any hope of working. The following is a little more dastardly.

Example 49

▷ Evaluate

$$\int \frac{\mathrm{d}x}{1+x^2} \qquad .$$

▷ The substitution that works is $x = \tan u$. First let's see what this does to the expression $1 + x^2$. The familiar identity

$$\sin^2 u + \cos^2 u = 1 \quad ,$$

when divided by $\cos^2 u$, gives

$$\tan^2 u + 1 = \sec^2 u \quad ,$$

so $1 + x^2$ becomes $\sec^2 u$. But differentiating both sides of $x = \tan u$ gives

$$\begin{aligned} dx &= d\left[\sin u(\cos u)^{-1}\right] \\ &= (d\sin u)(\cos u)^{-1} \\ &\quad + (\sin u)d\left[(\cos u)^{-1}\right] \\ &= \left(1 + \tan^2 u\right) du \\ &= \sec^2 u\, du \quad , \end{aligned}$$

so the integral becomes

$$\begin{aligned} \int \frac{dx}{1 + x^2} &= \int \frac{\sec^2 u du}{\sec^2 u} \\ &= u + c \\ &= \tan^{-1} x + c \quad . \end{aligned}$$

What mere mortal would ever have suspected that the substitution $x = \tan u$ was the one that was needed in example 49? One possible answer is to give up and do the integral on a computer:

```
Integrate(x) 1/(1+x^2)
  ArcTan(x)
```

Another possible answer is that you can usually smell the possibility of this type of substitution, involving a trig function, when the thing to be integrated contains something reminiscent of the Pythagorean theorem, as suggested by figure g. The $1+x^2$ looks like what you'd get if you had a right triangle with legs 1 and x, and were using the Pythagorean theorem to find its hypotenuse.

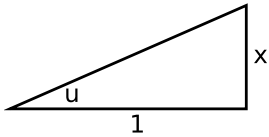

g / The substitution $x = \tan u$.

Example 50

▷ Evaluate $\int dx/\sqrt{1 - x^2}$.

▷ The $\sqrt{1 - x^2}$ looks like what you'd get if you had a right triangle with hypotenuse 1 and a leg of length x, and were using the Pythagorean theorem to find the other leg, as in figure h. This motivates us to try the substitution $x = \cos u$, which gives $dx = -\sin u\, du$ and $\sqrt{1 - x^2} = \sqrt{1 - \cos^2 u} = \sin u$. The result is

$$\begin{aligned} \int \frac{dx}{\sqrt{1 - x^2}} &= \int \frac{-\sin u\, du}{\sin u} \\ &= u + c \\ &= \cos^{-1} x \quad . \end{aligned}$$

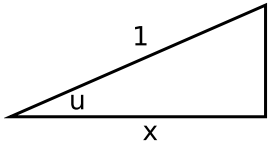

h / The substitution $x = \cos u$.

Integration by parts

Figure i shows a technique called integration by parts. If the integral $\int v\mathrm{d}u$ is easier than the integral $\int u\mathrm{d}v$, then we can calculate the easier one, and then by simple geometry determine the one we wanted. Identifying the large rectangle that surrounds both shaded areas, and the small white rectangle on the lower left, we have

$$\int u\,\mathrm{d}v = (\text{area of large rectangle}) - (\text{area of small rectangle}) \int v\,\mathrm{d}u \quad .$$

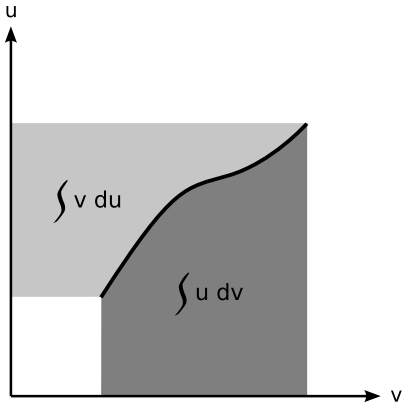

i / Integration by parts.

In the case of an indefinite integral, we have a similar relationship derived from the product rule:

$$\mathrm{d}(uv) = u\,\mathrm{d}v + v\,\mathrm{d}u$$
$$u\,\mathrm{d}v = \mathrm{d}(uv) - v\,\mathrm{d}u$$

Integrating both sides, we have the following relation.

Integration by parts

$$\int u\,\mathrm{d}v = uv - \int v\,\mathrm{d}u \quad .$$

Since a definite integral can always be done by evaluating an indefinite integral at its upper and lower limits, one usually uses this form. Integrals don't usually come prepackaged in a form that makes it obvious that you should use integration by parts. What the equation for integration by parts tells us is that if we can split up the integrand into two factors, one of which (the $\mathrm{d}v$) we know how to integrate, we have the option of changing the integral into a new form in which that factor becomes its integral, and the other factor becomes its derivative. If we choose the right way of splitting up the integrand into parts, the result can be a simplification.

Example 51

▷ Evaluate

$$\int x \cos x \,\mathrm{d}x$$

▷ There are two obvious possibilities for splitting up the integrand into fac-

tors,

$$u\,\mathrm{d}v = (x)(\cos x\,\mathrm{d}x)$$

or

$$u\,\mathrm{d}v = (\cos x)(x\,\mathrm{d}x) \qquad .$$

The first one is the one that lets us make progress. If $u = x$, then $\mathrm{d}u = \mathrm{d}x$, and if $\mathrm{d}v = \cos x\,\mathrm{d}x$, then integration gives $v = \sin x$.

$$\begin{aligned}\int x\cos x\,\mathrm{d}x &= \int u\,\mathrm{d}v \\ &= uv - \int v\,\mathrm{d}u \\ &= x\sin x - \int \sin x\,\mathrm{d}x \\ &= x\sin x + \cos x\end{aligned}$$

Of the two possibilities we considered for u and $\mathrm{d}v$, the reason this one helped was that differentiating x gave $\mathrm{d}x$, which was simpler, and integrating $\cos x\mathrm{d}x$ gave $\sin x$, which was no more complicated than before. The second possibility would have made things worse rather than better, because integrating $x\mathrm{d}x$ would have given $x^2/2$, which would have been more complicated rather than less.

Example 52

▷ Evaluate $\int \ln x\,\mathrm{d}x$.

▷ This one is a little tricky, because it isn't explicitly written as a product, and yet we can attack it using integration by parts. Let $u = \ln x$ and $\mathrm{d}v = \mathrm{d}x$.

$$\begin{aligned}\int \ln x\,\mathrm{d}x &= \int u\,\mathrm{d}v \\ &= uv - \int v\,\mathrm{d}u \\ &= x\ln x - \int x\frac{\mathrm{d}x}{x} \\ &= x\ln x - x\end{aligned}$$

Partial fractions

Given a function like

$$\frac{-1}{x-1} + \frac{1}{x+1} \qquad ,$$

we can rewrite it over a common denominator like this:

$$\begin{aligned}&\left(\frac{-1}{x-1}\right)\left(\frac{x+1}{x+1}\right) \\ &+\left(\frac{1}{x+1}\right)\left(\frac{x-1}{x-1}\right) \\ &= \frac{-x-1+x-1}{(x-1)(x+1)} \\ &= \frac{-2}{x^2-1} \qquad .\end{aligned}$$

But note that the original form is easily integrated to give

$$\int\left(\frac{-1}{x-1} + \frac{1}{x+1}\right)\mathrm{d}x$$
$$= -\ln(x-1)+\ln(x+1)+c \qquad ,$$

while faced with the form $-2/(x^2-1)$, we wouldn't have known how to integrate it.

The idea of the method of partial fractions is that if we want to do

an integral of the form

$$\int \frac{\mathrm{d}x}{P(x)} \quad ,$$

where $P(x)$ is an nth order polynomial, we can always rewrite $1/P$ as

$$\frac{1}{P(x)} = \frac{A_1}{x - r_1} + \dots \frac{A_n}{x - r_n} \quad ,$$

where $r_1 \dots r_n$ are the roots of the polynomial, i.e., the solutions of the equation $P(r) = 0$. If the polynomial is second-order, you can find the roots r_1 and r_2 using the quadratic formula; I'll assume for the time being that they're real. For higher-order polynomials, there is no surefire, easy way of finding the roots by hand, and you'd be smart simply to use computer software to do it. In Yacas, you can find the real roots of a polynomial like this:

```
FindRealRoots(x^4-5*x^3
   -25*x^2+65*x+84)
  {3.,7.,-4.,-1.}
```

(I assume it uses Newton's method to find them.) The constants A_i can then be determined by algebra, or by the trick of evaluating $1/P(x)$ for a value of x very close to one of the roots. In the example of the polynomial $x^4 - 5x^3 - 25x^2 + 65x + 84$, let $r_1 \dots r_4$ be the roots in the order in which they were returned by Yacas. Then A_1 can be found by evaluating $1/P(x)$ at $x = 3.000001$:

```
P(x):=x^4-5*x^3-25*x^2
  +65*x+84
N(1/P(3.000001))
  -8928.5702094768
```

We know that for x very close to 3, the expression

$$\frac{1}{P} = \frac{A_1}{x-3} + \frac{A_2}{x-7} + \frac{A_3}{x+4} + \frac{A_4}{x+1}$$

will be dominated by the A_1 term, so

$$-8930 \approx \frac{A_1}{3.000001 - 3}$$
$$A_1 \approx (-8930)(10^{-6}) \quad .$$

By the same method we can find the other four constants:

```
dx:=.000001
N(1/P(7+dx),30)*dx
  0.2840908276e-2
N(1/P(-4+dx),30)*dx
  -0.4329006192e-2
N(1/P(-1+dx),30)*dx
  0.1041666664e-1
```

(The `N( ,30)` construct is to tell Yacas to do a numerical calculation rather than an exact symbolic one, and to use 30 digits of precision, in order to avoid problems with rounding errors.) Thus,

$$\frac{1}{P} = \frac{-8.93 \times 10^{-3}}{x-3} + \frac{2.84 \times 10^{-3}}{x-7} - \frac{4.33 \times 10^{-3}}{x+4} + \frac{1.04 \times 10^{-2}}{x+1} \quad .$$

The desired integral is

$$\begin{aligned}\int \frac{\mathrm{d}x}{P(x)} &= -8.93\times 10^{-3}\ln(x-3)\\ &+ 2.84\times 10^{-3}\ln(x-7)\\ &- 4.33\times 10^{-3}\ln(x+4)\\ &+ 1.04\times 10^{-2}\ln(x+1)\\ &+ c \qquad .\end{aligned}$$

There are some possible complications: (1) The same factor may occur more than once, as in $x^3-5x^2+7x-3=(x-1)(x-1)(x-3)$. In this example, we have to look for an answer of the form $A/(x-1)+B/(x-1)^2+C/(x-3)$, the solution being $-.25/(x-1)-.5/(x-1)^2+.25/(x-3)$. (2) The roots may be complex. This is no show-stopper if you're using computer software that handles complex numbers gracefully. (You can choose a c that makes the result real.) In fact, as discussed in section 5.3, some beautiful things can happen with complex roots. But as an alternative, any polynomial with real coefficients can be factored into linear and quadratic factors with real coefficients. For each quadratic factor $Q(x)$, we then have a partial fraction of the form $(A+Bx)/Q(x)$, where A and B can be determined by algebra. In Yacas, this can be done using the `Apart` function.

Example 53

▷ Evaluate the integral

$$\int \frac{\mathrm{d}x}{(x^4-8*x^3+8*x^2-8*x+7}$$

using the method of partial fractions.

▷ First we use Yacas to look for real roots of the polynomial:

```
FindRealRoots(x^4-8*x^3
  +8*x^2-8*x+7)
  {1.,7.}
```

Unfortunately this polynomial seems to have only two real roots; the rest are complex. We can divide out the factor $(x-1)(x-7)$, but that still leaves us with a second-order polynomial, which has no real roots. One approach would be to factor the polynomial into the form $(x-1)(x-7)(x-p)(x-q)$, where p and q are complex, as in section 5.3. Instead, let's use Yacas to expand the integrand in terms of partial fractions:

```
Apart(1/(x^4-8*x^3
  +8*x^2-8*x+7))
   ((2*x)/25+3/50)/(x^2+1)
     +1/(300*(x-7))
     +(-1)/(12*(x-1))
```

We can now rewrite the integral like this:

$$\begin{aligned}&\frac{2}{25}\int\frac{x\,\mathrm{d}x}{x^2+1}\\ &+\frac{3}{50}\int\frac{\mathrm{d}x}{x^2+1}\\ &+\frac{1}{300}\int\frac{\mathrm{d}x}{x-7}\\ &-\frac{1}{12}\int\frac{\mathrm{d}x}{x-1}\end{aligned}$$

which we can evaluate as follows:

$$\begin{aligned}
&\frac{1}{25}\ln(x^2+1)\\
&+\frac{3}{50}\tan^{-1}x\\
&+\frac{1}{300}\ln(x-7)\\
&-\frac{1}{12}\ln(x-1)\\
&+c
\end{aligned}$$

In fact, Yacas should be able to do the whole integral for us from scratch, but it's best to understand how these things work under the hood, and to avoid being completely dependent on one particular piece of software. As an illustration of this gem of wisdom, I found that when I tried to make Yacas evaluate the integral in one gulp, it choked because the calculation became too complicated! Because I understood the ideas behind the procedure, I was still able to get a result through a mixture of computer calculations and working it by hand. Someone who didn't have the knowledge of the technique might have tried the integral using the software, seen it fail, and concluded, incorrectly, that the integral was one that simply couldn't be done. A computer is no substitute for understanding.

Problems

1 Graph the function $y = e^x - 7x$ and get an approximate idea of where any of its zeroes are (i.e., for what values of x we have $y(x) = 0$). Use Newton's method to find the zeroes to three significant figures of precision.

2 The relationship between x and y is given by $xy = \sin y + x^2y^2$.
(a) Use Newton's method to find the nonzero solution for y when $x = 3$. Answer: $y = 0.2231$
(b) Find $\mathrm{d}y/\mathrm{d}x$ in terms of x and y, and evaluate the derivative at the point on the curve you found in part a. Answer: $\mathrm{d}y/\mathrm{d}x = -0.0379$
Based on an example by Craig B. Watkins.

3 Find the Taylor series expansion of $\ln(1+x)$ around $x = 0$, and use it to evaluate $\ln 1.776$ to four significant figures of precision.

4 In free fall, the acceleration will not be exactly constant, due to air resistance. For example, a skydiver does not speed up indefinitely until opening her chute, but rather approaches a certain maximum velocity at which the upward force of air resistance cancels out the force of gravity. If an object is dropped from a height h, and the time it takes to reach the ground is used to measure the acceleration of gravity, g, then the relative error in the result due to air resistance is[2]

$$E = \frac{g - g_{vacuum}}{g} = 1 - \frac{2b}{\ln^2\left(e^b + \sqrt{e^{2b} - 1}\right)} \quad ,$$

where $b = h/A$, and A is a constant that depends on the size, shape, and mass of the object, and the density of the air. (For a sphere of mass m and diameter d dropping in air, $A = 4.11m/d^2$. Cf. problem 15, p. 47.) Evaluate the constant and linear terms of the Taylor series for the function $E(b)$.

5 Suppose you want to evaluate

$$\int \frac{\mathrm{d}x}{1 + \sin 2x} \quad ,$$

and you've found

$$\int \frac{\mathrm{d}x}{1 + \sin x} = -\tan\left(\frac{\pi}{4} - \frac{x}{2}\right)$$

in a table of integrals. Use a change of variable to find the answer to the original problem.

6 Evaluate

$$\int \frac{\sin x \mathrm{d}x}{1 + \cos x} \quad .$$

7 Evaluate

$$\int \frac{\sin x \mathrm{d}x}{1 + \cos^2 x} \quad .$$

8 Evaluate

$$\int x e^{-x^2}\, \mathrm{d}x \quad .$$

[2] Jan Benacka and Igor Stubna, *The Physics Teacher*, 43 (2005) 432.

9 Evaluate

$$\int xe^x \, \mathrm{d}x \qquad .$$

10 Use integration by parts to evaluate the following integrals.

$$\int \sin^{-1} x \, \mathrm{d}x$$

$$\int \cos^{-1} x \, \mathrm{d}x$$

$$\int \tan^{-1} x \, \mathrm{d}x$$

11 Evaluate

$$\int x^2 \sin x \, \mathrm{d}x \qquad .$$

Hint: Use integration by parts more than once.

12 Evaluate

$$\int \frac{\mathrm{d}x}{x^2 - x - 6} \qquad .$$

13 Evaluate

$$\int \frac{\mathrm{d}x}{x^3 + 3x^2 - 4} \qquad .$$

14 Evaluate

$$\int \frac{\mathrm{d}x}{x^3 - x^2 + 4x - 4} \qquad .$$

5 Complex number techniques

5.1 Review of complex numbers

For a more detailed treatment of complex numbers, see ch. 3 of James Nearing's free book at `http://www.physics.miami.edu/nearing/mathmethods/`.

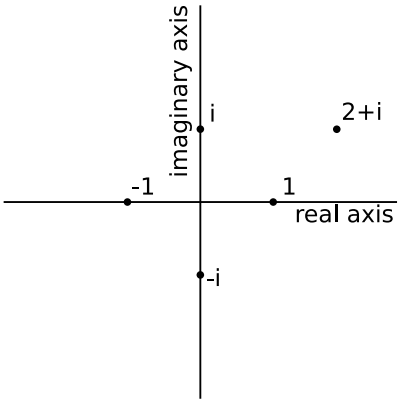

a / Visualizing complex numbers as points in a plane.

We assume there is a number, i, such that $i^2 = -1$. The square roots of -1 are then i and $-i$. (In electrical engineering work, where i stands for current, j is sometimes used instead.) This gives rise to a number system, called the complex numbers, containing the real numbers as a subset. Any complex number z can be written in the form $z = a + bi$, where a and b are real, and a and b are then referred to as the real and imaginary parts of z. A number with a zero real part is called an imaginary number. The complex numbers can be visualized as a plane, figure a, with the real number line placed horizontally like the x axis of the familiar $x-y$ plane, and the imaginary numbers running along the y axis. The complex numbers are complete in a way that the real numbers aren't: every nonzero complex number has two square roots. For example, 1 is a real

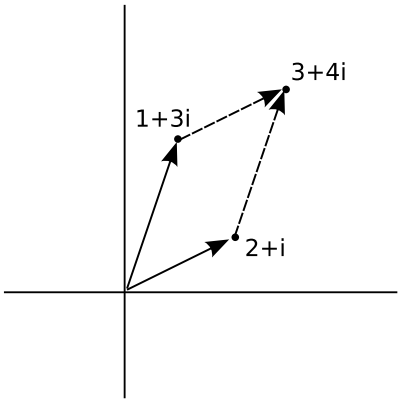

b / Addition of complex numbers is just like addition of vectors, although the real and imaginary axes don't actually represent directions in space.

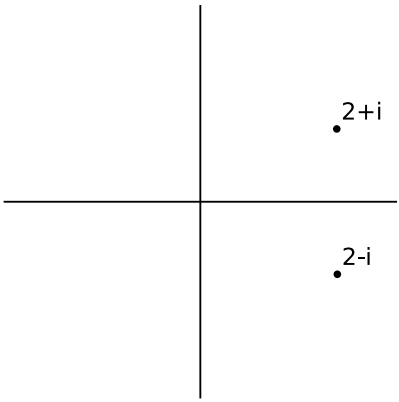

c / A complex number and its conjugate.

number, so it is also a member of the complex numbers, and its square roots are -1 and 1. Likewise, -1 has square roots i and $-i$, and the number i has square roots $1/\sqrt{2} + i/\sqrt{2}$ and $-1/\sqrt{2} - i/\sqrt{2}$.

Complex numbers can be added and subtracted by adding or subtracting their real and imaginary parts, figure b. Geometrically, this is the same as vector addition.

The complex numbers $a + bi$ and $a - bi$, lying at equal distances above and below the real axis, are called complex conjugates. The results of the quadratic formula are either both real, or complex conjugates of each other. The complex conjugate of a number z is notated as $\bar{z}$ or z^*.

The complex numbers obey all the same rules of arithmetic as the reals, except that they can't be ordered along a single line. That is, it's not possible to say whether one complex number is greater than another. We can compare them in terms of their magnitudes (their distances from the origin), but two distinct complex numbers may have the same magnitude, so, for example, we can't say whether 1 is greater than i or i is greater than 1.

Example 54

▷ Prove that $1/\sqrt{2} + i/\sqrt{2}$ is a square root of i.

▷ Our proof can use any ordinary rules of arithmetic, except for ordering.

$$\begin{aligned}(\frac{1}{\sqrt{2}} + \frac{i}{\sqrt{2}})^2 &= \frac{1}{\sqrt{2}} \cdot \frac{1}{\sqrt{2}} + \frac{1}{\sqrt{2}} \cdot \frac{i}{\sqrt{2}} \\ &\quad + \frac{i}{\sqrt{2}} \cdot \frac{1}{\sqrt{2}} + \frac{i}{\sqrt{2}} \cdot \frac{i}{\sqrt{2}} \\ &= \frac{1}{2}(1 + i + i - 1) \\ &= i\end{aligned}$$

Example 54 showed one method of multiplying complex numbers. However, there is another nice interpretation of complex multiplication. We define the argument of a complex number, figure d, as its angle in the complex plane, measured counterclockwise from the positive real axis. Multiplying two complex numbers then corresponds to multiplying their magnitudes, and adding their arguments, figure e.

Self-Check

Using this interpretation of multiplication, how could you find the square

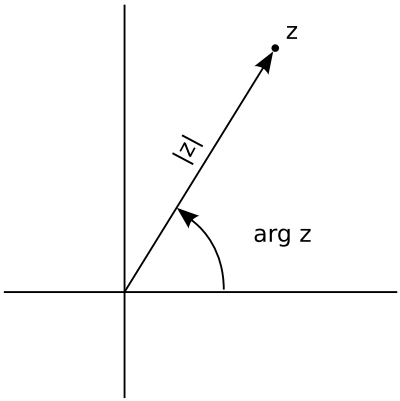

d / A complex number can be described in terms of its magnitude and argument.

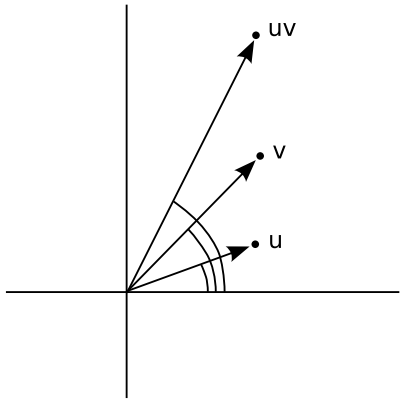

e / The argument of uv is the sum of the arguments of u and v.

roots of a complex number? ▷
Answer, p. 111

Example 55

The magnitude $|z|$ of a complex number z obeys the identity $|z|^2 = z\bar{z}$. To prove this, we first note that $\bar{z}$ has the same magnitude as z, since flipping it to the other side of the real axis doesn't change its distance from the origin. Multiplying z by $\bar{z}$ gives a result whose magnitude is found by multiplying their magnitudes, so the magnitude of $z\bar{z}$ must therefore equal $|z|^2$. Now we just have to prove that $z\bar{z}$ is a positive real number. But if, for example, z lies counterclockwise from the real axis, then $\bar{z}$ lies clockwise from it. If z has a positive argument, then $\bar{z}$ has a negative one, or vice-versa. The sum of their arguments is therefore zero, so the result has an argument of zero, and is on the positive real axis. [1]

This whole system was built up in order to make every number have square roots. What about cube roots, fourth roots, and so on? Does it get even more weird when you want to do those as well? No. The complex number system we've already discussed is sufficient to handle all of them. The nicest way of thinking about it is in terms of roots of polynomials. In the real number system, the polynomial $x^2 - 1$ has two roots, i.e., two values of x (plus and minus one) that we can plug in to the polynomial and get zero. Because it has these two real roots, we can rewrite the polynomial as $(x - 1)(x + 1)$. However, the polynomial x^2+1 has no real roots. It's ugly that in the real number system, some second-

[1] I cheated a little. If z's argument is 30 degrees, then we could say $\bar{z}$'s was -30, but we could also call it 330. That's OK, because 330+30 gives 360, and an argument of 360 is the same as an argument of zero.

order polynomials have two roots, and can be factored, while others can't. In the complex number system, they all can. For instance, $x^2 + 1$ has roots i and $-i$, and can be factored as $(x - i)(x + i)$. In general, the fundamental theorem of algebra states that in the complex number system, any nth-order polynomial can be factored completely into n linear factors, and we can also say that it has n complex roots, with the understanding that some of the roots may be the same. For instance, the fourth-order polynomial $x^4 + x^2$ can be factored as $(x-i)(x+i)(x-0)(x-0)$, and we say that it has four roots, i, $-i$, 0, and 0, two of which happen to be the same. This is a sensible way to think about it, because in real life, numbers are always approximations anyway, and if we make tiny, random changes to the coefficients of this polynomial, it will have four distinct roots, of which two just happen to be very close to zero. I've given a proof of the fundamental theorem of algebra on page 108.

5.2 Euler's formula

Having expanded our horizons to include the complex numbers, it's natural to want to extend functions we knew and loved from the world of real numbers so that they can also operate on complex numbers. The only really natural way to do this in general is to use Taylor series. A particularly beautiful thing happens with the functions e^x, $\sin x$, and $\cos x$:

$$e^x = 1 + \frac{1}{2!}x^2 + \frac{1}{3!}x^3 + \ldots$$
$$\cos x = 1 - \frac{1}{2!}x^2 + \frac{1}{4!}x^4 - \ldots$$
$$\sin x = x - \frac{1}{3!}x^3 + \frac{1}{5!}x^5 - \ldots$$

If $x = i\phi$ is an imaginary number, we have

$$e^{i\phi} = \cos\phi + i\sin\phi \qquad ,$$

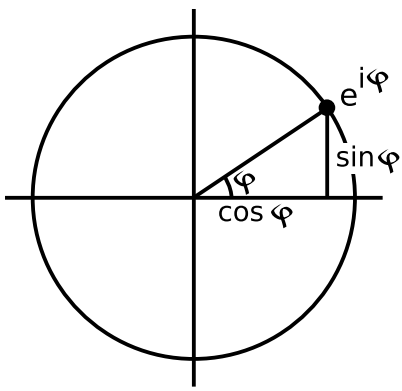

a result known as Euler's formula. The geometrical interpretation in the complex plane is shown in figure f.

f / The complex number $e^{i\phi}$ lies on the unit circle.

Although the result may seem like something out of a freak show at first, applying the definition[2] of the

[2]See page 107 for an explanation of

exponential function makes it clear how natural it is:

$$e^x = \lim_{n\to\infty}\left(1+\frac{x}{n}\right)^n \qquad .$$

When $x = i\phi$ is imaginary, the quantity $(1 + i\phi/n)$ represents a number lying just above 1 in the complex plane. For large n, $(1 + i\phi/n)$ becomes very close to the unit circle, and its argument is the small angle ϕ/n. Raising this number to the nth power multiplies its argument by n, giving a number with an argument of ϕ.

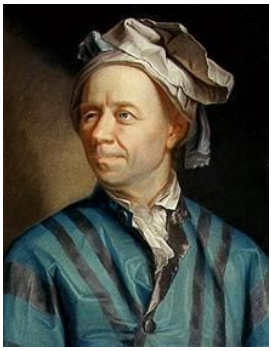

g / Leonhard Euler (1707-1783)

Euler's formula is used frequently in physics and engineering.

Example 56

▷ Write the sine and cosine functions in terms of exponentials.

▷ Euler's formula for $x = -i\phi$ gives $\cos\phi - i\sin\phi$, since $\cos(-\theta) = \cos\theta$, and $\sin(-\theta) = -\sin\theta$.

$$\cos x = \frac{e^{ix}+e^{-ix}}{2}$$
$$\sin x = \frac{e^{ix}-e^{-ix}}{2i}$$

Example 57

▷ Evaluate

$$\int e^x \cos x \mathrm{d}x$$

▷ This seemingly impossible integral becomes easy if we rewrite the cosine in terms of exponentials:

$$\begin{aligned}\int e^x \cos x \mathrm{d}x &= \int e^x\left(\frac{e^{ix}+e^{-ix}}{2}\right)\mathrm{d}x \\ &= \frac{1}{2}\int (e^{(1+i)x}+e^{(1-i)x})\,\mathrm{d}x \\ &= \frac{1}{2}\left(\frac{e^{(1+i)x}}{1+i}+\frac{e^{(1-i)x}}{1-i}\right)+c\end{aligned}$$

Since this result is the integral of a real-valued function, we'd like it to be real, and in fact it is, since the first and second terms are complex conjugates of one another. If we wanted to, we could use Euler's theorem to convert it back to a manifestly real result.[3]

where this definition comes from and why it makes sense.

[3] In general, the use of complex number techniques to do an integral could result in a complex number, but that complex number would be a constant, which could be subsumed within the usual constant of integration.

5.3 Partial fractions revisited

Suppose we want to evaluate the integral

$$\int \frac{\mathrm{d}x}{x^2+1}$$

by the method of partial fractions. The quadratic formula tells us that the roots are i and $-i$, setting $1/(x^2+1) = A/(x+i) + B/(x-i)$ gives $A = i/2$ and $B = -i/2$, so

$$\begin{aligned}\int \frac{\mathrm{d}x}{x^2+1} &= \frac{i}{2}\int \frac{\mathrm{d}x}{x+i} \\ &\quad - \frac{i}{2}\int \frac{\mathrm{d}x}{x-i} \\ &= \frac{i}{2}\ln(x+i) \\ &\quad - \frac{i}{2}\ln(x-i) \\ &= \frac{i}{2}\ln\frac{x+i}{x-i} \qquad .\end{aligned}$$

The attractive thing about this approach, compared with the method used on page 72, is that it doesn't require any tricks. If you came across this integral ten years from now, you could pull out your old calculus book, flip through it, and say, "Oh, here we go, there's a way to integrate one over a polynomial — partial fractions." On the other hand, it's odd that we started out trying to evaluate an integral that had nothing but real numbers, and came out with an answer that isn't even obviously a real number.

But what about that expression $(x+i)/(x-i)$? Let's give it a name, w. The numerator and denominator are complex conjugates of one another. Since they have the same magnitude, we must have $|w| = 1$, i.e., w is a complex number that lies on the unit circle, the kind of complex number that Euler's formula refers to. The numerator has an argument of $\tan^{-1}(1/x) = \pi/2 - \tan^{-1} x$, and the denominator has the same argument but with the opposite sign. Division means subtracting arguments, so $\arg w = \pi - 2\tan^{-1} x$. That means that the result can be rewritten using Euler's formula as

$$\begin{aligned}\int \frac{\mathrm{d}x}{x^2+1} &= \frac{i}{2}\ln e^{i(\pi - 2\tan^{-1} x)} \\ &= \frac{i}{2}\cdot i(\pi - 2\tan^{-1} x) \\ &= \tan^{-1} x + c \qquad .\end{aligned}$$

In other words, it's the same result we found before, but found without the need for trickery.

Problems

1 Find $\arg i$, $\arg(-i)$, and $\arg 37$, where $\arg z$ denotes the argument of the complex number z.

2 Visualize the following multiplications in the complex plane using the interpretation of multiplication in terms of multiplying magnitudes and adding arguments: $(i)(i) = -1$, $(i)(-i) = 1$, $(-i)(-i) = -1$.

3 If we visualize z as a point in the complex plane, how should we visualize $-z$?

4 Find four different complex numbers z such that $z^4 = 1$.

5 Compute the following:

$$|1+i| \quad , \quad \arg(1+i) \quad ,$$
$$\left|\frac{1}{1+i}\right| \quad , \quad \arg\left(\frac{1}{1+i}\right) \quad ,$$
$$\frac{1}{1+i}$$

6 Write the function $\tan x$ in terms of complex exponentials.

7 Evaluate

$$\int \frac{\mathrm{d}x}{x^3 - x^2 + 4x - 4} \qquad .$$

8 Evaluate

$$\int e^{-ax} \cos bx \, \mathrm{d}x \qquad .$$

6 Improper integrals

6.1 Integrating a function that blows up

When we integrate a function that blows up to infinity at some point in the interval we're integrating, the result may be either finite or infinite.

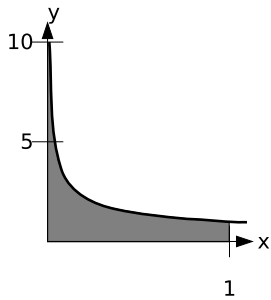

a / The integral $\int_0^1 dx/\sqrt{x}$ is finite.

Example 58

▷ Integrate the function $y = 1/\sqrt{x}$ from $x = 0$ to $x = 1$.

▷ The function blows up to infinity at one end of the region of integration, but let's just try evaluating it, and see what happens.

$$\int_0^1 x^{-1/2}\,dx = 2x^{1/2}\Big|_0^1$$
$$= 2$$

The result turns out to be finite. Intuitively, the reason for this is that the spike at $x = 0$ is very skinny, and gets skinny fast as we go higher and higher up.

Example 59

▷ Integrate the function $y = 1/x^2$ from $x = 0$ to $x = 1$.

▷

$$\int_0^1 x^{-2}\,dx = -x^{-1}\Big|_0^1$$
$$= -1 + \frac{1}{0}$$

Division by zero is undefined, so the result is undefined.

Another way of putting it, using the hyperreal number system, is that if we were to integrate from ϵ to 1, where ϵ was an infinitesimal number, then the result would be $-1 + 1/\epsilon$, which is infinite. The smaller we make ϵ, the bigger the infinite result we get out.

Intuitively, the reason that this integral comes out infinite is that the spike at $x = 0$ is fat, and doesn't get skinny fast enough.

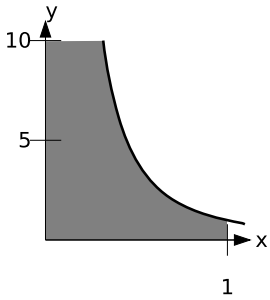

b / The integral $\int_0^1 \mathrm{d}x/x^2$ is infinite.

These two examples were examples of improper integrals.

6.2 Limits of integration at infinity

Another type of improper integral is one in which one of the limits of integration is infinite. The notation

$$\int_a^\infty f(x)\,\mathrm{d}x$$

means the limit of $\int_a^H f(x)\,\mathrm{d}x$, where H is made to grow bigger and bigger. Alternatively, we can think of it as an integral in which the top end of the interval of integration is an infinite hyperreal number. A similar interpretation applies when the lower limit is $-\infty$, or when both limits are infinite.

Example 60

▷ Evaluate

$$\int_1^\infty x^{-2}\,\mathrm{d}x$$

▷

$$\int_1^H x^{-2}\,\mathrm{d}x = -x^{-1}\Big|_1^H$$
$$= -\frac{1}{H} + 1$$

As H gets bigger and bigger, the result gets closer and closer to 1, so the result of the improper integral is 1.

Note that this is the same graph as in example 58, but with the x and y axes interchanged; this shows that the two different types of improper integrals really aren't so different.

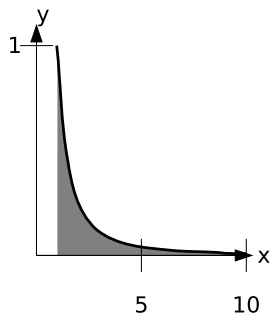

c / The integral $\int_1^\infty \mathrm{d}x/x^2$ is finite.

Example 61

▷ Newton's law of gravity states that the gravitational force between two objects is given by $F = Gm_1m_2/r^2$, where G is a constant, m_1 and m_2 are the objects' masses, and r is the center-to-center distance between them. Compute the work that must be done to take an object from the earth's surface, at $r = a$, and remove it to $r = \infty$.

▷

$$
\begin{aligned}
W &= \int_a^\infty \frac{Gm_1 m_2}{r^2}\,\mathrm{d}r \\
&= Gm_1 m_2 \int_a^\infty r^{-2}\,\mathrm{d}r \\
&= -Gm_1 m_2\, r^{-1}\Big|_a^\infty \\
&= \frac{Gm_1 m_2}{a}
\end{aligned}
$$

The answer is inversely proportional to a. In other words, if we were able to start from higher up, less work would have to be done.

Problems

1 Integrate

$$\int_0^\infty e^{-x}\mathrm{d}x \qquad ,$$

or show that it diverges.

2 Integrate

$$\int_1^\infty \frac{\mathrm{d}x}{x} \qquad ,$$

or show that it diverges.

3 Integrate

$$\int_0^1 \frac{\mathrm{d}x}{x} \qquad ,$$

or show that it diverges.

4 Integrate

$$\int_0^\infty e^{-x}\cos x\,\mathrm{d}x$$

or show that it diverges.

5 Prove that

$$\int_0^\infty e^{-e^x}\,\mathrm{d}x$$

converges, but don't evaluate it.

6 (a) Verify that the probability distribution $\mathrm{d}P/\mathrm{d}x$ given in example 40 on page 60 is properly normalized.
(b) Find the average value of x, or show that it diverges.
(c) Find the standard deviation of x, or show that it diverges.

7 Prove

$$\int_0^\infty e^{-x}x^n\,\mathrm{d}x = n! \qquad .$$

$\star$

7 Iterated integrals

7.1 Integrals inside integrals

In various applications, you need to do integrals stuck inside other integrals. These are known as iterated integrals, or double integrals, triple integrals, etc. Similar concepts crop up all the time even when you're not doing calculus, so let's start by imagining such an example. Suppose you want to count how many squares there are on a chess board, and you don't know how to multiply eight times eight. You could start from the upper left, count eight squares across, then continue with the second row, and so on, until you how counted every square, giving the result of 64. In slightly more formal mathematical language, we could write the following recipe: for each row, r, from 1 to 8, consider the columns, c, from 1 to 8, and add one to the count for each one of them. Using the sigma notation, this becomes

$$\sum_{r=1}^{8}\sum_{c=1}^{8} 1 \quad .$$

If you're familiar with computer programming, then you can think of this as a sum that could be calculated using a loop nested inside another loop. To evaluate the result (again, assuming we don't know how to multiply, so we have to use brute force), we can first evaluate the inside sum, which equals 8, giving

$$\sum_{r=1}^{8} 8 \quad .$$

Notice how the "dummy" variable c has disappeared. Finally we do the outside sum, over r, and find the result of 64.

Now imagine doing the same thing with the pixels on a TV screen. The electron beam sweeps across the screen, painting the pixels in each row, one at a time. This is really no different than the example of the chess board, but because the pixels are so small, you normally think of the image on a TV screen as continuous rather than discrete. This is the idea of an integral in calculus. Suppose we want to find the area of a rectangle of width a and height b, and we don't know that we can just multiply to get the area ab. The brute force way to do this is to break up the rectangle into a grid of infinitesimally small squares, each having width $\mathrm{d}x$ and height $\mathrm{d}y$, and therefore the infinitesimal area $\mathrm{d}A = \mathrm{d}x\mathrm{d}y$. For convenience, we'll imagine that the rectangle's lower left corner is at the origin. Then the area is given

by this integral:

$$\begin{aligned}\text{area} &= \int_{y=0}^{b}\int_{x=0}^{a} \mathrm{d}A \\ &= \int_{y=0}^{b}\int_{x=0}^{a} \mathrm{d}x\,\mathrm{d}y\end{aligned}$$

Notice how the leftmost integral sign, over y, and the rightmost differential, $\mathrm{d}y$, act like bookends, or the pieces of bread on a sandwich. Inside them, we have the integral sign that runs over x, and the differential $\mathrm{d}x$ that matches it on the right. Finally, on the innermost layer, we'd normally have the thing we're integrating, but here's it's 1, so I've omitted it. Writing the lower limits of the integrals with $x =$ and $y =$ helps to keep it straight which integral goes with with differential. The result is

$$\begin{aligned}\text{area} &= \int_{y=0}^{b}\int_{x=0}^{a} \mathrm{d}A \\ &= \int_{y=0}^{b}\int_{x=0}^{a} \mathrm{d}x\,\mathrm{d}y \\ &= \int_{y=0}^{b}\left(\int_{x=0}^{a} \mathrm{d}x\right)\mathrm{d}y \\ &= \int_{y=0}^{b} a\,\mathrm{d}y \\ &= a\int_{y=0}^{b} \mathrm{d}y \\ &= ab \qquad .\end{aligned}$$

Area of a triangle *Example 62*

▷ Find the area of a 45-45-90 right triangle having legs a.

▷ Let the triangle's hypotenuse run from the origin to the point (a, a), and let its legs run from the origin to $(0, a)$, and then to (a, a). In other words, the triangle sits on top of its hypotenuse. Then the integral can be set up the same way as the one before, but for a particular value of y, values of x only run from 0 (on the y axis) to y (on the hypotenuse). We then have

$$\begin{aligned}\text{area} &= \int_{y=0}^{a}\int_{x=0}^{y} \mathrm{d}A \\ &= \int_{y=0}^{a}\int_{x=0}^{y} \mathrm{d}x\,\mathrm{d}y \\ &= \int_{y=0}^{a}\left(\int_{x=0}^{y} \mathrm{d}x\right)\mathrm{d}y \\ &= \int_{y=0}^{a} y\,\mathrm{d}y \\ &= \frac{1}{2}a^2\end{aligned}$$

Note that in this example, because the upper end of the x values depends on the value of y, it makes a difference which order we do the integrals in. The x integral has to be on the inside, and we have to do it first.

Volume of a cube *Example 63*

▷ Find the volume of a cube with sides of length a.

▷ This is a three-dimensional example, so we'll have integrals nested three deep, and the thing we're integrating is the volume $\mathrm{d}V = \mathrm{d}x\mathrm{d}y\mathrm{d}z$.

$$\begin{aligned}
\text{volume} &= \int_{z=0}^{a}\int_{y=0}^{a}\int_{x=0}^{a} \mathrm{d}V \\
&= \int_{z=0}^{a}\int_{y=0}^{a}\int_{x=0}^{a} \mathrm{d}x\,\mathrm{d}y\,\mathrm{d}z \\
&= \int_{z=0}^{a}\int_{y=0}^{a} a\,\mathrm{d}y\,\mathrm{d}z \\
&= a\int_{z=0}^{a}\int_{y=0}^{a} \mathrm{d}y\,\mathrm{d}z \\
&= a\int_{z=0}^{a} a\,\mathrm{d}z \\
&= a^2\int_{z=0}^{a} \mathrm{d}z \\
&= a^3
\end{aligned}$$

Area of a circle *Example 64*

▷ Find the area of a circle.

▷ To make it easy, let's find the area of a semicircle and then double it. Let the circle's radius be r, and let it be centered on the origin and bounded below by the x axis. Then the curved edge is given by the equation $R^2 = x^2 + y^2$, or $y = \sqrt{R^2 - x^2}$. Since the y integral's limit depends on x, the x integral has to be on the outside. The area is

$$\begin{aligned}
\text{area} &= \int_{x=-R}^{r}\int_{y=0}^{\sqrt{R^2-x^2}} \mathrm{d}y\,\mathrm{d}x \\
&= \int_{x=-R}^{r} \sqrt{R^2 - x^2}\mathrm{d}x \\
&= r\int_{x=-R}^{r} \sqrt{1-(x/R)^2}\,\mathrm{d}x \qquad .
\end{aligned}$$

Substituting $u = x/R$,

$$\text{area} = R^2\int_{u=-1}^{1} \sqrt{1-u^2}\,\mathrm{d}u$$

The definite integral equals π, as you can find using a trig substitution or simply by looking it up in a table, and the result is, as expected, $\pi R^2/2$ for the area of the semicircle. Doubling it, we find the expected result of πR^2 for a full circle.

7.2 Applications

Up until now, the integrand of the innermost integral has always been 1, so we really could have done all the double integrals as single integrals. The following example is one in which you really need to do iterated integrals.

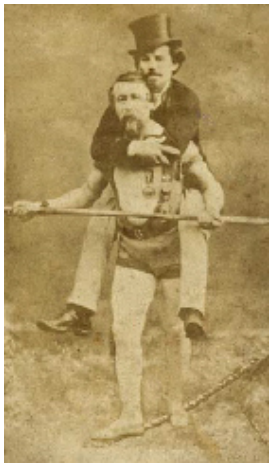

a / The famous tightrope walker Charles Blondin uses a long pole for its large moment of inertia.

Moments of inertia *Example 65*

The moment of inertia is a measure of how difficult it is to start an ob-

ject rotating (or stop it). For example, tightrope walkers carry long poles because they want something with a big moment of inertia. The moment of inertia is defined by $I = \int R^2 \mathrm{d}m$, where $\mathrm{d}m$ is the mass of an infinitesimally small portion of the object, and R is the distance from the axis of rotation.

To start with, let's do an example that doesn't require iterated integrals. Let's calculate the moment of inertia of a thin rod of mass M and length L about a line perpendicular to the rod and passing through its center.

$$\begin{aligned} I &= \int R^2 \mathrm{d}m \\ &= \int_{-L/2}^{L/2} x^2 \, \frac{M}{L} \, \mathrm{d}x \end{aligned}$$

$[r = |x|$, so $R^2 = x^2]$

$$= \frac{1}{12} M L^2$$

Now let's do one that requires iterated integrals: the moment of inertia of a cube of side b, for rotation about an axis that passes through its center and is parallel to four of its faces.

Let the origin be at the center of the cube, and let x be the rotation axis.

$$\begin{aligned} I &= \int R^2 \mathrm{d}m \\ &= \rho \int R^2 \mathrm{d}V \\ &= \rho \int_{b/2}^{b/2} \int_{b/2}^{b/2} \int_{b/2}^{b/2} \left(y^2 + z^2\right) \mathrm{d}x \, \mathrm{d}y \, \mathrm{d}z \\ &= \rho b \int_{b/2}^{b/2} \int_{b/2}^{b/2} \left(y^2 + z^2\right) \mathrm{d}y \, \mathrm{d}z \end{aligned}$$

The fact that the last step is a trivial integral results from the symmetry of the problem. The integrand of the remaining double integral breaks down into two terms, each of which depends on only one of the variables, so we break it into two integrals,

$$\begin{aligned} I =& \rho b \int_{b/2}^{b/2} \int_{b/2}^{b/2} y^2 \mathrm{d}y \, \mathrm{d}z \\ &+ \rho b \int_{b/2}^{b/2} \int_{b/2}^{b/2} z^2 \mathrm{d}y \, \mathrm{d}z \end{aligned}$$

which we know have identical results. We therefore only need to evaluate one of them and double the result:

$$\begin{aligned} I &= 2\rho b \int_{b/2}^{b/2} \int_{b/2}^{b/2} z^2 \mathrm{d}y \, \mathrm{d}\, z \\ &= 2\rho b^2 \int_{b/2}^{b/2} z^2 \mathrm{d}z \\ &= \frac{1}{6} \rho b^5 \\ &= \frac{1}{6} M b^2 \end{aligned}$$

7.3 Polar coordinates

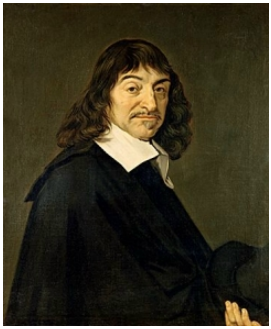

b / René Descartes (1596-1650)

Philosopher and mathematician René Descartes originated the idea of describing plane geometry using (x, y) coordinates measured from a pair of perpendicular coordinate axes. These rectangular coordinates are known as Cartesian coordinates, in his honor.

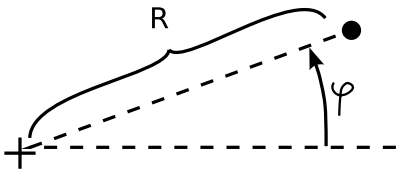

c / Polar coordinates.

As a logical extension of Descartes' idea, one can find different ways of defining coordinates on the plane, such as the polar coordinates in figure c. In polar coordinates, the differential of area, figure d can be written as $\mathrm{d}a = R\,\mathrm{d}R\,\mathrm{d}\phi$. The idea is that since $\mathrm{d}R$ and $\mathrm{d}\phi$ are infinitesimally small, the shaded area in the figure is very nearly a rectangle, measuring $\mathrm{d}R$ is one dimension and $R\,\mathrm{d}\phi$ in the other. (The latter follows from the definition of radian measure.)

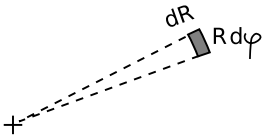

d / The differential of area in polar coordinates

Example 66

▷ A disk has mass M and radius b. Find its moment of inertia for rotation about the axis passing perpendicularly through its center.

▷

$$
\begin{aligned}
I &= \int R^2 \mathrm{d}M \\
&= \int R^2 \frac{\mathrm{d}M}{\mathrm{d}a}\,\mathrm{d}a \\
&= \int R^2 \frac{M}{\pi b^2}\,\mathrm{d}a \\
&= \frac{M}{\pi b^2} \int_{R=0}^{b} \int_{\phi=0}^{2\pi} R^2 \cdot R\,\mathrm{d}\phi\,\mathrm{d}R \\
&= \frac{M}{\pi b^2} \int_{R=0}^{b} R^3 \int_{\phi=0}^{2\pi} \mathrm{d}\phi\,\mathrm{d}R \\
&= \frac{2M}{b^2} \int_{R=0}^{b} R^3\,\mathrm{d}R \\
&= \frac{Mb^4}{2}
\end{aligned}
$$

7.4 Spherical and cylindrical coordinates

In cylindrical coordinates (R, ϕ, z), z measures distance along the axis, R measures distance from the axis, and ϕ is an angle that wraps around the axis.

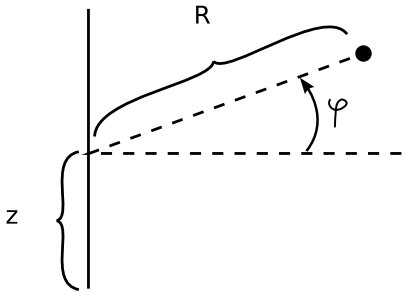

e / Cylindrical coordinates.

The differential of volume in cylindrical coordinates can be written as $\mathrm{d}v = R\,\mathrm{d}R\,\mathrm{d}z\mathrm{d}\phi$. This follows from adding a third dimension, along the z axis, to the rectangle in figure d.

Example 67

▷ Show that the expression for dv has the right units.

▷ Angles are unitless, since the definition of radian measure involves a distance divided by a distance. Therefore the only factors in the expression that have units are R, dR, and dz. If these three factors are measured, say, in meters, then their product has units of cubic meters, which is correct for a volume.

Example 68

▷ Find the volume of a cone whose height is h and whose base has radius b.

▷ Let's plan on putting the z integral on the outside of the sandwich. That means we need to express the radius r_{max} of the cone in terms of z. This comes out nice and simple if we imagine the cone upside down, with its tip at the origin. Then since we have $r_{max}(z = 0) = 0$, and $r_{max}(h) = b$, evidently $r_{max} = zb/h$.

$$
\begin{aligned}
v &= \int \mathrm{d}v \\
&= \int_{z=0}^{h} \int_{r=0}^{zb/h} \int_{\phi=0}^{2\pi} R\,\mathrm{d}\phi\,\mathrm{d}R\,\mathrm{d}z \\
&= 2\pi \int_{z=0}^{h} \int_{r=0}^{zb/h} R\,\mathrm{d}R\,\mathrm{d}z \\
&= 2\pi \int_{z=0}^{h} (zb/h)^2/2\,\mathrm{d}z \\
&= \pi(b/h)^2 \int_{z=0}^{h} z^2\,\mathrm{d}z \\
&= \frac{\pi b^2 h}{3}
\end{aligned}
$$

As a check, we note that the answer has units of volume. This is the classical result, known by the ancient Egyptians, that a cone has one third the volume of its enclosing cylinder.

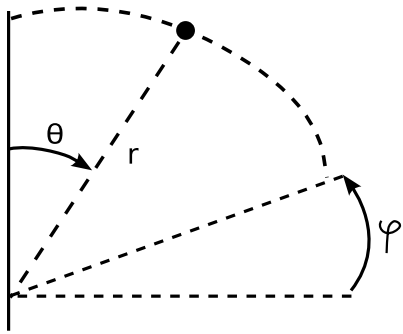

In spherical coordinates (r, θ, ϕ), the coordinate r measures the distance from the origin, and θ and ϕ are analogous to latitude and longitude, except that θ is measured

down from the pole rather than from the equator.

f / Spherical coordinates.

The differential of volume in spherical coordinates is $\mathrm{d}v = r^2 \sin\theta \, \mathrm{d}r \, \mathrm{d}\theta \, \mathrm{d}\phi$.

Example 69

▷ Find the volume of a sphere.

▷

$$
\begin{aligned}
v &= \int \mathrm{d}v \\
&= \int_{\theta=0}^{\pi} \int_{r=0}^{r=b} \int_{\phi=0}^{2\pi} r^2 \sin\theta \, \mathrm{d}\phi \, \mathrm{d}r \, \mathrm{d}\theta \\
&= 2\pi \int_{\theta=0}^{\pi} \int_{r=0}^{r=b} r^2 \sin\theta \, \mathrm{d}r \, \mathrm{d}\theta \\
&= 2\pi \cdot \frac{b^3}{3} \int_{\theta=0}^{\pi} \sin\theta \, \mathrm{d}\theta \\
&= \frac{4\pi b^3}{3}
\end{aligned}
$$

Problems

1

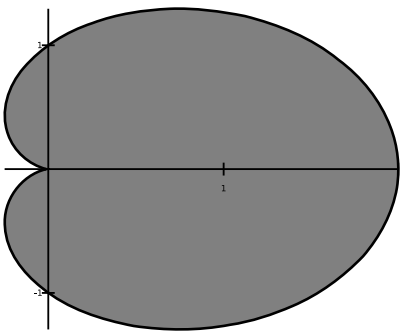

Pascal's snail (named after Étienne Pascal, father of Blaise Pascal) is the shape shown in the figure, defined by $R = b(1 + \cos\theta)$ in polar coordinates.
(a) Make a rough visual estimate of its area from the figure.
(b) Find its area exactly, and check against your result from part a.
(c) Show that your answer has the right units. [Thompson, 1919]

Problem 1: Pascal's snail with $b = 1$.

2 A cone with a curved base is defined by $r \leq b$ and $\theta \leq \pi/4$ in spherical coordinates.
(a) Find its volume.
(b) Show that your answer has the right units.

3 Find the moment of inertia of a sphere for rotation about an axis passing through its center.

4 A jump-rope swinging in circles has the shape of a sine function. Find the volume enclosed by the swinging rope, in terms of the radius b of the circle at the rope's fattest point, and the straight-line distance ℓ between the ends.

5 A curvy-sided cone is defined in cylindrical coordinates by $0 \leq z \leq h$ and $R \leq kz^2$. (a) What units are implied for the constant k? (b) Find the volume of the shape. (c) Check that your answer to b has the right units.

6 The discovery of nuclear fission was originally explained by modeling the atomic nucleus as a drop of liquid. Like a water balloon, the drop could spin or vibrate, and if the motion became sufficiently violent, the drop could split in half — undergo fission. It was later learned that even the nuclei in matter under ordinary conditions are often not spherical but deformed, typically with an elongated ellipsoidal shape like an American football. One simple way of describing such a shape is with the equation

$$r \leq b[1 + c(\cos^2\theta - k)] \qquad ,$$

where $c = 0$ for a sphere, $c > 0$ for an elongated shape, and $c < 0$ for a flattened one. Usually for nuclei in ordinary matter, c ranges from about 0 to +0.2. The constant k is introduced because without it, a change in c would entail not just a change in the shape of the nucleus, but a change in its volume as well. Observations show, on the contrary, that the nuclear fluid, is

highly incompressible, just like ordinary water, so the volume of the nucleus is not expected to change significantly, even in violent processes like fission. Calculate the volume of the nucleus, throwing away terms of order c^2 or higher, and show that $k = 1/3$ is required in order to keep the volume constant.

7 This problem is a continuation of problem 6, and assumes the result of that problem is already known. The nucleus ^{168}Er has the type of elongated ellipsoidal shape described in that problem, with $c > 0$. Its mass is 2.8×10^{-25} kg, it is observed to have a moment of inertia of 2.62×10^{-54} $\mathrm{kg \cdot m^2}$ for end-over-end rotation, and its shape is believed to be described by $b \approx 6 \times 10^{-15}$ m and $c \approx 0.2$. Assuming that it rotated rigidly, the usual equation for the moment of inertia could be applicable, but it may rotate more like a water balloon, in which case its moment of inertia would be significantly less because not all the mass would actually flow. Test which type of rotation it is by calculating its moment of inertia for end-over-end rotation and comparing with the observed moment of inertia. $\star$

A Detours

Formal definition of the tangent line

Let (a, b) be a point on the graph of the function $x(t)$. A line $\ell(t)$ through this point is said not to cut through the graph if there exists some real number $d > 0$ such that $x(t) - \ell(t)$ has the same sign for all t between $a - d$ and $a + d$. The line is said to be the tangent line at this point if it is the only line through this point that doesn't cut through the graph.[1]

Derivatives of polynomials

We want to prove that the derivative of t^k is kt^{k-1}. It suffices to prove that the derivative equals k when evaluated at $t = 1$, since we can then apply the kind of scaling argument[2] used on page 14 to show that the derivative of $t^2/2$ was t. The proposed tangent line at $(1, 1)$ has the equation $\ell = k(t - 1) + 1$, so what we need to prove is that the polynomial $t^k - [k(t - 1) + 1]$ is greater than or equal to zero in some finite region around $t = 1$.

First, let's change variables to $u = t - 1$. Then the polynomial in question becomes $P(u) = (u+1)^k - (ku+1)$, and we want to prove that it's nonnegative in some region around $u = 0$. (We assume $k \geq 2$, since we've already found the derivatives in the cases of $k = 0$ and 1, and in those cases $P(u)$ is identically zero.)

Now the last two terms in the binomial series for $(u + 1)^k$ are just ku and 1, so $P(u)$ is a polynomial whose lowest-order term is a u^2 term. Also, all the nonzero coefficients of the polynomial are positive, so P is positive for $u \geq 0$.

To complete the proof we only need to establish that P is also positive for sufficiently small negative values of u. For negative u, the even-order

[1] As an exception, there are cases in which the function is smooth and well-behaved throughout a certain region, but has no tangent line according to this definition at one particular point. For example, the function $x(t) = t^3$ has tangent lines everywhere except at $t = 0$, which is an inflection point (p. 18). In such cases, we fill in the "gap tooth" in the derivative function in the obvious way.

[2] In the special case of $t = 0$, the scaling argument doesn't work. For even k, it can be easily verified that the derivative at $t = 0$ equals zero. For odd k, we have to fill in the "gap tooth" as described in the preceding footnote.

terms of P are positive, and the odd-order terms negative. To make the idea clear, consider the $k = 5$ case, where $P(u) = u^5 + 5u^4 + 10u^3 + 10u^2$. The idea is to pair off each positive term with the negative one immediately to its left. Although the coefficient of the negative term may, in general, be greater than the coefficient of the positive term with which we've paired it, a property of the binomial coefficients is that the ratio of successive coefficients is never greater than k. Thus for $-1/k < u < 0$, each positive term is guaranteed to dominate the negative term immediately to its left.

Details of the proof of the derivative of the sine function

Some ideas in this proof are due to Jerome Keisler.

On page 25, I computed

$$\begin{aligned} \mathrm{d}x &= \sin(t + \mathrm{d}t) - \sin t \qquad , \\ &= \sin t \ \cos \mathrm{d}t \\ &\quad + \cos t \ \sin \mathrm{d}t - \sin t \\ &\approx \cos t \, \mathrm{d}t \qquad . \end{aligned}$$

Here I'll prove that the error introduced by the small-angle approximations really is of order $\mathrm{d}t^2$. We have

$$\sin(t + \mathrm{d}t) = \sin t + \cos t \mathrm{d}t - E \qquad ,$$

where the error E introduced by the approximations is

$$\begin{aligned} E = &\sin t(1 - \cos \mathrm{d}t) \\ &+ \cos t(\mathrm{d}t - \sin \mathrm{d}t) \qquad . \end{aligned}$$

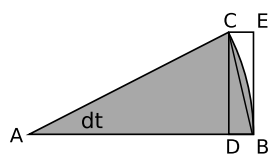

a / Geometrical interpretation of the error term.

Let the radius of the circle in figure a be one, so AD is $\cos \mathrm{d}t$ and CD is $\sin \mathrm{d}t$. The area of the shaded pie slice is $\mathrm{d}t/2$, and the area of triangle

ABC is $\sin \mathrm{d}t/2$, so the error made in the approximation $\sin \mathrm{d}t \approx \mathrm{d}t$ equals twice the area of the dish shape formed by line BC and arc BC. Therefore $\mathrm{d}t - \sin \mathrm{d}t$ is less than the area of rectangle CEBD. But CEBD has both an infinitesimal width and an infinitesimal height, so this error is of no more than order $\mathrm{d}t^2$.

For the approximation $\cos \mathrm{d}t \approx 1$, the error (represented by BD) is $1 - \cos \mathrm{d}t = 1 - \sqrt{1 - \sin^2 \mathrm{d}t}$, which is less than $1 - \sqrt{1 - \mathrm{d}t^2}$, since $\sin \mathrm{d}t < \mathrm{d}t$. Therefore this error is of order $\mathrm{d}t^2$.

The transfer principle applied to functions

On page 30, I told you not to worry about whether it was legitimate to apply familiar functions like x^2, $\sqrt{x}$, $\sin x$, $\cos x$, and e^x to hyperreal numbers. But since you're reading this, you're obviously in need of more reassurance.

For some of these functions, the transfer principle straightforwardly guarantees that they work for hyperreals, have all the familiar properties, and can be computed in the same way. For example, the following statement is in a suitable form to have the transfer principle applied to it: *For any real number x, $x \cdot x \geq 0$.* Changing "real" to "hyperreal," we find out that the square of a hyperreal number is greater than or equal to zero, just like the square of a real number. Writing it as x^2 or calling it a square is just a matter of notation and terminology. The same applies to this statement: *For any real number $x \geq 0$, there exists a real number y such that $y^2 = x$.* Applying the transfer function to it tells us that square roots can be defined for the hyperreals as well.

There's a problem, however, when we get to functions like $\sin x$ and e^x. If you look up the definition of the sine function in a trigonometry textbook, it will be defined geometrically, as the ratio of the lengths of two sides of a certain triangle. The transfer principle doesn't apply to geometry, only to arithmetic. It's not even obvious intuitively that it makes sense to define a sine function on the hyperreals. In an application like the differentiation of the sine function on page 25, we only had to take sines of hyperreal numbers that were infinitesimally close to real numbers, but if the sine is going to be a full-fledged function defined on the hyperreals, then we should be allowed, for example, to take the sine of an infinite number. What would that mean? If you take the sine of a number like a million or a billion on your calculator, you just get some apparently random result between -1 and 1. The sine function wiggles back and forth indefinitely as x gets bigger and bigger, never settling down to any specific limiting value. Apparently we could have $\sin H = 1$

for a particular infinite H, and then $\sin(H+\pi/2) = 0$, $\sin(H+\pi) = -1$, ...

It turns out that the moral equivalent of the transfer function can indeed be applied to any function on the reals, yielding a function that is in some sense its natural "big brother" on the the hyperreals, but the consequences can be either disturbing or exhilirating depending on your tastes. For example, consider the function $[x]$ that takes a real number x and rounds it down to the greatest integer that is less than or equal to to x, e.g., $[3] = 3$, and $[\pi] = 3$. This function, like any other real function, can be extended to the hyperreals, and that means that we can define the *hyperintegers*, the set of hyperreals that satisfy $[x] = x$. The hyperintegers include the integers as a subset, but they also include infinite numbers. This is likely to seem magical, or even unreasonable, if we come at the hyperreals from the axiomatic point of view, as in this book and Keisler's more detailed treatment in *Elementary Calculus: An Approach Using Infinitesimals*, `http://www.math.wisc.edu/~keisler/calc.html`. The extension of functions to the hyperreals seems much more natural in an alternative, constructive approach, which is explained admirably in an online article at `http://mathforum.org/dr.math/faq/analysis_hyperreals.html`.

Proof of the chain rule

In the statement of the chain rule on page 33, I followed my usual custom of writing derivatives as $\mathrm{d}y/\mathrm{d}x$, when actually the derivative is the standard part, $\mathrm{st}(\mathrm{d}y/\mathrm{d}x)$. In more rigorous notation, the chain rule should be stated like this:

$$\mathrm{st}\left(\frac{\mathrm{d}z}{\mathrm{d}x}\right) = \mathrm{st}\left(\frac{\mathrm{d}z}{\mathrm{d}y}\right)\mathrm{st}\left(\frac{\mathrm{d}y}{\mathrm{d}x}\right) \qquad .$$

The transfer principle allows us to rewrite the left-hand side as $\mathrm{st}[(\mathrm{d}z/\mathrm{d}y)(\mathrm{d}y/\mathrm{d}x)]$, and then we can get the desired result using the identity $\mathrm{st}(ab) = \mathrm{st}(a)\mathrm{st}(b)$.

Derivative of e^x

All of the reasoning on page 34 would have applied equally well to any other exponential function with a different base, such as 2^x or 10^x. Those functions would have different values of c, so if we want to determine the value of c for the base-e case, we need to bring in the definition of e, or of the exponential function e^x, somehow.

We can take the definition of e^x to be

$$e^x = \lim_{n\to\infty}\left(1+\frac{x}{n}\right)^n \qquad .$$

The idea behind this relation is similar to the idea of compound interest. If the interest rate is 10%, compounded annually, then $x = 0.1$, and the balance grows by a factor $(1 + x) = 1.1$ in one year. If, instead, we want to compound the interest monthly, we can set the monthly interest rate to $0.1/12$, and then the growth of the balance over a year is $(1+x/12)^{12} = 1.1047$, which is slightly larger because the interest from the earlier months itself accrues interest in the later months. Continuing this limiting process, we find $e^{1.1} = 1.1052$.

If n is large, then we have a good approximation to the base-e exponential, so let's differentiate this finite-n approximation and try to find an approximation to the derivative of e^x. The chain rule tells is that the derivative of $(1 + x/n)^n$ is the derivative of the raising-to-the-nth-power function, multiplied by the derivative of the inside stuff, $\mathrm{d}(1 + x/n)/\mathrm{d}x = 1/n$. We then have

$$\begin{aligned}\frac{\mathrm{d}\left(1+\frac{x}{n}\right)^n}{\mathrm{d}x} &= \left[n\left(1+\frac{x}{n}\right)^{n-1}\right]\cdot\frac{1}{n}\\ &= \left(1+\frac{x}{n}\right)^{n-1} \qquad .\end{aligned}$$

But evaluating this at $x = 0$ simply gives 1, so at $x = 0$, the approximation to the derivative is exactly 1 for all values of n — it's not even necessary to imagine going to larger and larger values of n. This establishes that $c = 1$, so we have

$$\frac{\mathrm{d}e^x}{\mathrm{d}x} = e^x$$

for all values of x.

Proof of the fundamental theorem of calculus

There are three parts to the proof: (1) Take the equation that states the fundamental theorem, differentiate both sides with respect to b, and show that they're equal. (2) Show that continuous functions with equal derivatives must be essentially the same function, except for an additive constant. (3) Show that the constant in question is zero.

1. By the definition of the indefinite integral, the derivative of $x(b)-x(a)$ with respect to b equals $\dot{x}(b)$. We have to establish that this equals the

following:

$$\begin{aligned}
\frac{\mathrm{d}}{\mathrm{d}b}\int_a^b \dot{x}(t)\mathrm{d}t &= \mathrm{st}\frac{1}{\mathrm{d}b}\left[\int_a^{b+\mathrm{d}b} \dot{x}(t)\mathrm{d}t - \int_a^b \dot{x}(t)\mathrm{d}t\right] \\
&= \mathrm{st}\frac{1}{\mathrm{d}b}\int_b^{b+\mathrm{d}b} \dot{x}(t)\mathrm{d}t \\
&= \mathrm{st}\frac{1}{\mathrm{d}b}\lim_{H\to\infty}\sum_{i=0}^{H}\dot{x}(b\ +\ i\,\mathrm{d}b/H)\frac{\mathrm{d}b}{H} \\
&= \mathrm{st}\lim_{H\to\infty}\frac{1}{H}\sum_{i=0}^{H}\dot{x}(b\ +\ i\,\mathrm{d}b/H)
\end{aligned}$$

Since $\dot{x}$ is continuous, all the values of $\dot{x}$ occurring inside the sum can differ only infinitesimally from $\dot{x}(b)$. Therefore the quantity inside the limit differs only infinitesimally from $\dot{x}(b)$, and the standard part of its limit must be $\dot{x}(b)$.[3]

2. Suppose f and g are two continuous functions whose derivatives are equal. Then $d = f - g$ is a continuous function whose derivative is zero. But the only continuous function with a derivative of zero is a constant, so f and g differ by at most an additive constant.

3. I've established that the derivatives with respect to b of $x(b) - x(a)$ and $\int_a^b \dot{x}\mathrm{d}t$ are the same, so they differ by at most an additive constant. But at $b = a$, they're both zero, so the constant must be zero.

Proof of the mean value theorem

Suppose that the mean value theorem is violated. Let L by the set of all x in the interval from a to b such that $y(x) < \bar{y}$, and likewise let M be the set with $y(x) > \bar{y}$. If the theorem is violated, then the union of these two sets covers the entire interval from a to b. Neither one can be empty; if, for example, M was empty, then we would have $y < \bar{y}$ everywhere and also $\int_a^b y = \int_a^b \bar{y}$, but it follows directly from the definition of the definite integral that when one function is less than another, its integral is also less than the other's. Since y takes on values less than and greater than $\bar{y}$, it follows from the intermediate value theorem that y takes on the value $\bar{y}$ somewhere (intuitively, at a boundary between L and M).

Proof of the fundamental theorem of algebra

[3] If you don't want to use infinitesimals, then you can express the derivative as a limit, and in the final step of the argument use the mean value theorem, introduced later in the chapter.

Theorem: In the complex number system, an nth-order polynomial has exactly n roots, i.e., it can be factored into the form $P(z) = (z-a_1)(z-a_2)\ldots(z-a_n)$, where the a_i are complex numbers.

Proof: The proofs in the cases of $n = 0$ and 1 are trivial, so our strategy is to reduce higher-n cases to lower ones. If an nth-degree polynomial P has at least one root, a, then we can always reduce it to a polynomial of degree $n-1$ by dividing it by $(z-a)$. Therefore the theorem is proved by induction provided that we can show that every polynomial of degree greater than zero has at least one root.

Suppose, on the contrary, that there is an nth order polynomial $P(z)$, with $n > 0$, that has no roots at all. Then $|P(z)|$ must have some minimum value, which is achieved at $z = z_{\mathrm{o}}$. (Polynomials don't have asymptotes, so the minimum really does have to occur for some specific, finite z_{o}.) To make things more simple and concrete, we can construct another polynomial $Q(z) = P(z+z_{\mathrm{o}})/P(z_{\mathrm{o}})$, so that $|Q|$ has a minimum value of 1, achieved at $Q(0) = 1$. This means that Q's constant term is 1. What about its other terms? Let $Q(z) = 1+c_1z+\ldots+c_nz^n$. Suppose c_1 was nonzero. Then for infinitesimally small values of z, the terms of order z^2 and higher would be negligible, and we could make $Q(z)$ be a real number less than one by an appropriate choice of z's argument. Therefore c_1 must be zero. But that means that if c_2 is nonzero, then for infinitesimally small z, the z^2 term dominates the z^3 and higher terms, and again this would allow us to make $Q(z)$ be real and less than one for appropriately chosen values of z. Continuing this process, we find that $Q(z)$ has no terms at all beyond the constant term, i.e., $Q(z) = 1$. This contradicts the assumption that n was greater than zero, so we've proved by contradiction that there is no P with the properties claimed.

B Answers and solutions

Answers to Self-Checks

Answers to self-checks for chapter 3

page 60, self-check 1:

The area under the curve from 130 to 135 cm is about 3/4 of a rectangle. The area from 135 to 140 cm is about 1.5 rectangles. The number of people in the second range is about twice as much. We could have converted these to actual probabilities (1 rectangle = 5 cm $\times$ 0.005 cm^{-1} = 0.025), but that would have been pointless, because we were just going to compare the two areas.

Answers to self-checks for chapter 5

page 82, self-check 1: Say we're looking for $u = \sqrt{z}$, i.e., we want a number u that, multiplied by itself, equals z. Multiplication multiplies the magnitudes, so the magnitude of u can be found by taking the square root of the magnitude of z. Since multiplication also adds the arguments of the numbers, squaring a number doubles its argument. Therefore we can simply divide the argument of z by two to find the argument of u. This results in one of the square roots of z. There is another one, which is $-u$, since $(-u)^2$ is the same as u^2. This may seem a little odd: if u was chosen so that doubling its argument gave the argument of z, then how can the same be true for $-u$? Well for example, suppose the argument of z is $4\,^\circ$. Then $\arg u = 2\,^\circ$, and $\arg(-u) = 182\,^\circ$. Doubling 182 gives 364, which is actually a synonym for 4 degrees.

Solutions to homework problems

Solutions for chapter 1

page 21, problem 1:

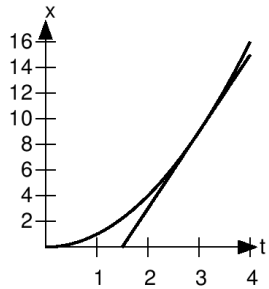

The tangent line has to pass through the point (3,9), and it also seems, at least approximately, to pass through (1.5,0). This gives it a slope of $(9-0)/(3-1.5) = 9/1.5 = 6$, and that's exactly what $2t$ is at $t = 3$.

a / Problem 1.

page 21, problem 2:

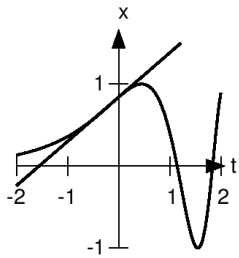

The tangent line has to pass through the point $(0, \sin(e^0)) = (0, 0.84)$, and it also seems, at least approximately, to pass through (-1.6,0). This gives it a slope of $(0.84-0)/(0-(-1.6)) = 0.84/1.6 = 0.53$. The more accurate result given in the problem can be found using the methods of chapter 2.

b / Problem 2.

page 21, problem 3:
The derivative is a rate of change, so the derivatives of the constants 1 and 7, which don't change, are clearly zero. The derivative can be interpreted geometrically as the slope of the tangent line, and since the functions t and $7t$ *are* lines, their derivatives are simply their slopes, 1, and 7. All of these could also have been found using the formula that says the derivative of t^k is kt^{k-1}, but it wasn't really necessary to get that fancy. To find the derivative of t^2, we can use the formula, which gives $2t$. One of the properties of the derivative is that multiplying a function by a constant multiplies its derivative by the same constant, so the derivative of $7t^2$ must be $(7)(2t) = 14t$. By similar reasoning, the derivatives of t^3 and $7t^3$ are $3t^2$ and $21t^2$, respectively.

page 21, problem 4:

One of the properties of the derivative is that the derivative of a sum is the sum of the derivatives, so we can get this by adding up the derivatives of $3t^7$, $-4t^2$, and 6. The derivatives of the three terms are $21t^6$, $-8t$, and 0, so the derivative of the whole thing is $21t^6 - 8t$.

page 21, problem 5:

This is exactly like problem 4, except that instead of explicit numerical constants like 3 and -4, this problem involves symbolic constants a, b, and c. The result is $2at + bt$.

page 21, problem 6:

The first thing that comes to mind is $3t$. Its graph would be a line with a slope of 3, passing through the origin. Any other line with a slope of 3 would work too, e.g., $3t + 1$.

page 21, problem 7:

Differentiation lowers the power of a monomial by one, so to get something with an exponent of 7, we need to differentiate something with an exponent of 8. The derivative of t^8 would be $8t^7$, which is eight times too big, so we really need $(t^8/8)$. As in problem 6, any other function that differed by an additive constant would also work, e.g., $(t^8/8) + 1$.

page 21, problem 8:

This is just like problem 7, but we need something whose derivative is three times bigger. Since multiplying by a constant multiplies the derivative by the same constant, the way to accomplish this is to take the answer to problem 7, and multiply by three. A possible answer is $(3/8)t^8$, or that function plus any constant.

page 21, problem 9:

This is just a slight generalization of problem 8. Since the derivative of a sum is the sum of the derivatives, we just need to handle each term individually, and then add up the results. The answer is $(3/8)t^8 - (4/3)t^3 + 6t$, or that function plus any constant.

page 21, problem 10:

The function $v = (4/3)\pi(ct)^3$ looks scary and complicated, but it's nothing more than a constant multiplied by t^3, if we rewrite it as $v = \left[(4/3)\pi c^3\right] t^3$. The whole thing in square brackets is simply one big constant, which just comes along for the ride when we differentiate. The result is $\dot{v} = \left[(4/3)\pi c^3\right](3t^2)$, or, simplifying, $\dot{v} = \left(4\pi c^3\right) t^2$. (For further physical insight, we can factor this as $\left[4\pi(ct)^2\right] c$, where ct is the radius of the expanding sphere, and the part in brackets is the sphere's surface area.)

For purposes of checking the units, we can ignore the unitless constant 4π, which just leaves c^3t^2. This has units of (meters per second)^3(seconds)^2, which works out to be cubic meters per second. That makes sense, because it tells us how quickly a volume is increasing over time.

page 21, problem 11:
This is similar to problem 10, in that it looks scary, but we can rewrite it as a simple monomial, $K = (1/2)mv^2 = (1/2)m(at)^2 = (ma^2/2)t^2$. The derivative is $(ma^2/2)(2t) = ma^2t$. The car needs more and more power to accelerate as its speed increases.

To check the units, we just need to show that the expression ma^2t has units that are like those of the original expression for K, but divided by seconds, since it's a rate of change of K over time. This indeed works out, since the only change in the factors that aren't unitless is the reduction of the powet of t from 2 to 1.

page 21, problem 12:

The area is $a = \ell^2 = (1+\alpha T)^2\ell_o^2$. To make this into something we know how to differentiate, we need to square out the expression involving T, and make it into something that is expressed explicitly as a polynomial:

$$a = \ell_o^2 + 2\ell_o^2\alpha T + \ell_o^2\alpha^2T^2$$

Now this is just like problem 5, except that the constants superficially

look more complicated. The result is

$$\begin{aligned}\dot{a} &= 2\ell_o^2\alpha + 2\ell_o^2\alpha^2 T \\ &= 2\ell_o^2\left(\alpha + \alpha^2 T\right) \qquad .\end{aligned}$$

We expect the units of the result to be area per unit temperature, e.g., degrees per square meter. This is a little tricky, because we have to figure out what units are implied for the constant α. Since the question talks about $1 + \alpha T$, apparently the quantity αT is unitless. (The 1 is unitless, and you can't add things that have different units.) Therefore the units of α must be "per degree," or inverse degrees. It wouldn't make sense to add α and $\alpha^2 T$ unless they had the same units (and you can check for yourself that they do), so the whole thing inside the parentheses must have units of inverse degrees. Multiplying by the ℓ_o^2 in front, we have units of area per degree, which is what we expected.

page 22, problem 13:

The first derivative is $6t^2 - 1$. Going again, the answer is $12t$.

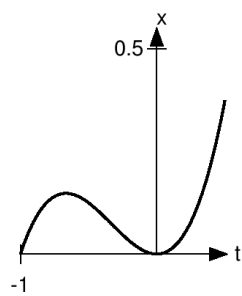

page 22, problem 14:

The first derivative is $3t^2+2t$, and the second is $6t+2$. Setting this equal to zero and solving for t, we find $t = -1/3$. Looking at the graph, it does look like the concavity is down for $t < -1/3$, and up for $t > -1/3$.

c / Problem 14.

page 22, problem 15:

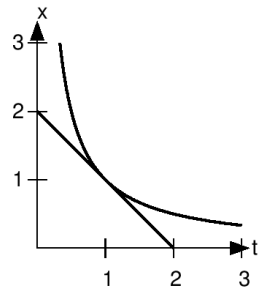

I chose $k = -1$, and $t = 1$. In other words, I'm going to check the slope of the function $x = t^{-1} = 1/r$ at $t = 1$, and see whether it really equals $kt^{k-1} = -1$. Before even doing the graph, I note that the sign makes

sense: the function $1/t$ is decreasing for $t > 0$, so its slope should indeed be negative.

d / Problem 15.

The tangent line seems to connect the points (0,2) and (2,0), so its slope does indeed look like it's -1.

The problem asked us to consider the logical meaning of the two possible outcomes. If the slope had been significantly different from -1 given the accuracy of our result, the conclusion would have been that it was incorrect to extend the rule to negative values of k. Although our example did come out consistent with the rule, that doesn't prove the rule in general. An example can disprove a conjecture, but can't prove it. Of course, if we tried lots and lots of examples, and they all worked, our confidence in the conjecture would be increased.

page 22, problem 16:

A minimum would occur where the derivative was zero. First we rewrite the function in a form that we know how to differentiate:

$$E(r) = ka^{12}r^{-12} - 2ka^6r^{-6}$$

We're told to have faith that the derivative of t^k is kt^{k-1} even for $k < 0$, so

$$\begin{aligned} 0 &= \dot{E} \\ &= -12ka^{12}r^{-13} + 12ka^6r^{-7} \end{aligned}$$

To simplify, we divide both sides by $12k$. The left side was already zero,

so it keeps being zero.

$$0 = -a^{12}r^{-13} + a^6 r^{-7}$$
$$a^{12}r^{-13} = a^6 r^{-7}$$
$$a^{12} = a^6 r^6$$
$$a^6 = r^6$$
$$r = \pm a$$

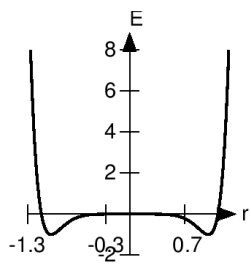

To check that this is a minimum, not a maximum or a point of inflection, one method is to construct a graph. The constants a and k are irrelevant to this issue. Changing a just rescales the horizontal r axis, and changing k does the same for the vertical E axis. That means we can arbitrarily set $a = 1$ and $k = 1$, and construct the graph shown in the figure. The points $r = \pm a$ are now simply $r = \pm 1$. From the graph, we can see that they're clearly minima. Physically, the minimum at $r = -a$ can be interpreted as the same physical configuration of the molecule, but with the positions of the atoms reversed. It makes sense that $r = -a$ behaves the same as $r = a$, since physically the behavior of the system has to be symmetric, regardless of whether we view it from in front or from behind.

e / Problem 16.

The other method of checking that $r = a$ is a minimum is to take the second derivative. As before, the values of a and k are irrelevant, and can be set to 1. We then have

$$\dot{E} = -12r^{-13} + 12r^{-7}$$
$$\ddot{E} = 156r^{-14} - 84r^{-8} \qquad .$$

Plugging in $r = \pm 1$, we get a positive result, which confirms that the concavity is upward.

page 22, problem 17: Since polynomials don't have kinks or endpoints in their graphs, the maxima and minima must be points where the derivative is zero. Differentiation bumps down all the powers of a polynomial by one, so the derivative of a third-order polynomial is a second-order polynomial. A second-order polynomial can have at most two real roots (values of t for which it equals zero), which are given by the quadratic formula. (If the number inside the square root in the quadratic formula is zero or negative, there could be less than two real roots.) That means a third-order polynomial can have at most two maxima or minima.

Solutions for chapter 1

page 46, problem 1:

$$\begin{aligned}\frac{\mathrm{d}x}{\mathrm{d}t} &= \frac{(t+\mathrm{d}t)^4 - t^4}{\mathrm{d}t} \\ &= \frac{4t^3\,\mathrm{d}t + 6t^2\mathrm{d}t^2 + 4t\,\mathrm{d}t^3 + \mathrm{d}t^4}{\mathrm{d}t} \\ &= 4t^3 + \ldots \qquad ,\end{aligned}$$

where ... indicates infinitesimal terms. The derivative is the standard part of this, which is $4t^3$.

page 46, problem 2:

$$\frac{\mathrm{d}x}{\mathrm{d}t} = \frac{\cos(t+\mathrm{d}t) - \cos t}{\mathrm{d}t}$$

The identity $\cos(\alpha+\beta) = \cos\alpha\cos\beta - \sin\alpha\sin\beta$ then gives

$$\frac{\mathrm{d}x}{\mathrm{d}t} = \frac{\cos t\ \cos\mathrm{d}t - \sin t\ \sin\mathrm{d}t - \cos t}{\mathrm{d}t} \qquad .$$

The small-angle approximations $\cos\mathrm{d}t \approx 1$ and $\sin\mathrm{d}t \approx \mathrm{d}t$ result in

$$\begin{aligned}\frac{\mathrm{d}x}{\mathrm{d}t} &= \frac{-\sin t\,\mathrm{d}t}{\mathrm{d}t} \\ &= -\sin t \qquad .\end{aligned}$$

page 46, problem 3:

H	$\sqrt{H+1}-\sqrt{H-1}$
1000	.032
$1000,000$	0.0010
$1000,000,000$	0.00032

The result is getting smaller and smaller, so it seems reasonable to guess that if H is infinite, the expression gives an infinitesimal result.

page 46, problem 4:

$\mathrm{d}x$	$\sqrt{\mathrm{d}x}$
.1	.32
.001	.032
.00001	.0032

The square root is getting smaller, but is not getting smaller as fast as the number itself. In proportion to the original number, the square root is actually getting *bigger*. It looks like $\sqrt{\mathrm{d}x}$ is infinitesimal, but it's still infinitely big compared to $\mathrm{d}x$. This makes sense, because $\sqrt{\mathrm{d}x}$ equals $\mathrm{d}x^{1/2}$. we already knew that $\mathrm{d}x^0$, which equals 1, was infinitely big compared to $\mathrm{d}x^1$, which equals $\mathrm{d}x$. In the hierarchy of infinitesimals, $\mathrm{d}x^{1/2}$ fits in between $\mathrm{d}x^0$ and $\mathrm{d}x^1$.

page 46, problem 5:
Statements (a)-(d), and (f)-(g) are all valid for the hyperreals, because they meet the test of being directly translatable, without having to interpret the meaning of things like particular subsets of the reals in the context of the hyperreals.

Statement (e), however, refers to the rational numbers, a particular subset of the reals, that that means that it can't be mindlessly translated into a statement about the hyperreals, unless we had figured out a way to translate the set of rational numbers into some corresponding subset of the hyperreal numbers like the hyperrationals! This is not the type of statement that the transfer principle deals with. The statement is not true if we try to change "real" to "hyperreal" while leaving "rational" alone; for example, it's not true that there's a rational number that lies between the hyperreal numbers 0 and $0+\mathrm{d}x$, where $\mathrm{d}x$ is infinitesimal.

page 47, problem 8: This would be a horrible problem if we had to expand this as a polynomial with 101 terms, as in chapter 1! But now we know the chain rule, so it's easy. The derivative is

$$\left[100(2x+3)^{99}\right][2] \qquad ,$$

where the first factor in brackets is the derivative of the function on the outside, and the second one is the derivative of the "inside stuff." Simplifying a little, the answer is $200(2x+3)^{99}$.

page 47, problem 9:
Applying the product rule, we get

$$(x+1)^{99}(x+2)^{200} + (x+1)^{100}(x+2)^{199} \qquad .$$

(The chain rule was also required, but in a trivial way — for both of the factors, the derivative of the "inside stuff" was one.)

page 47, problem 10:
The derivative of e^{7x} is $e^{7x} \cdot 7$, where the first factor is the derivative of the outside stuff (the derivative of a base-e exponential is just the same thing), and the second factor is the derivative of the inside stuff. This would normally be written as $7e^{7x}$.

The derivative of the second function is $e^{e^x} e^x$, with the second exponential factor coming from the chain rule.

page 47, problem 11:
We need to put together three different ideas here: (1) When a function to be differentiated is multiplied by a constant, the constant just comes along for the ride. (2) The derivative of the sine is the cosine. (3) We need to use the chain rule. The result is $-ab\cos(bx+c)$.

page 47, problem 12:
If we just wanted to fine the integral of $\sin x$, the answer would be $-\cos x$ (or $-\cos x$ plus an arbitrary constant), since the derivative would be $-(-\sin x)$, which would take us back to the original function. The obvious thing to guess for the integral of $a\sin(bx+c)$ would therefore be $-a\cos(bx+c)$, which almost works, but not quite. The derivative of this function would be $ab\sin(bx+c)$, with the pesky factor of b coming from the chain rule. Therefore what we really wanted was the function $-(a/b)\cos(bx+c)$.

page 47, problem 13:
To find a maximum, we take the derivative and set it equal to zero. The whole factor of $2v^2/g$ in front is just one big constant, so it comes along for the ride. To differentiate the factor of $\sin\theta\ \cos\theta$, we need to use the chain rule, plus the fact that the derivative of sin is cos, and the

derivative of cos is $-\sin$.

$$0 = \frac{2v^2}{g}(\cos\theta\ \cos\theta + \sin\theta(-\sin\theta))$$
$$0 = \cos^2\theta - \sin^2\theta$$
$$\cos\theta = \pm\sin\theta$$

We're interested in angles between, 0 and 90 degrees, for which both the sine and the cosine are positive, so

$$\cos\theta = \sin\theta$$
$$\tan\theta = 1$$
$$\theta = 45\,^\circ \qquad .$$

To check that this is really a maximum, not a minimum or an inflection point, we could resort to the second derivative test, but we know the graph of $R(\theta)$ is zero at $\theta = 0$ and $\theta = 90\,^\circ$, and positive in between, so this must be a maximum.

page 47, problem 14:
Taking the derivative and setting it equal to zero, we have $(e^x - e^{-x})/2 = 0$, so $e^x = e^{-x}$, which occurs only at $x = 0$. The second derivative is $(e^x + e^{-x})/2$ (the same as the original function), which is positive for all x, so the function is everywhere concave up, and this is a minimum.

page 47, problem 15:
(a) As suggested, let $c = \sqrt{g/A}$, so that $d = A\ln\cosh ct = A\ln(e^{ct} + e^{-ct})$. Applying the chain rule, the velocity is

$$A\frac{ce^{ct} - ce^{-ct}}{\cosh ct} \qquad .$$

(b) The expression can be rewritten as $Ac\tanh ct$.
(c) For large t, the e^{-ct} terms become negligible, so the velocity is $Ace^{ct}/e^{ct} = Ac$. (d) From the original expression, A must have units of distance, since the logarithm is unitless. Also, since ct occurs inside a function, ct must be unitless, which means that c has units of inverse time. The answers to parts b and c get their units from the factors of Ac, which have units of distance multiplied by inverse time, or velocity.

page 48, problem 16:
Since I've advocated not memorizing the quotient rule, I'll do this one

from first principles, using the product rule.

$$\begin{aligned}
&\frac{\mathrm{d}}{\mathrm{d}\theta}\tan\theta \\
&\quad = \frac{\mathrm{d}}{\mathrm{d}\theta}\left(\frac{\sin\theta}{\cos\theta}\right) \\
&\quad = \frac{\mathrm{d}}{\mathrm{d}\theta}\left[\sin\theta\,(\cos\theta)^{-1}\right] \\
&\quad = \cos\theta\,(\cos\theta)^{-1} + (\sin\theta)(-1)(\cos\theta)^{-2}(-\sin\theta) \\
&\quad = 1 + \tan^2\theta
\end{aligned}$$

(Using a trig identity, this can also be rewritten as $\sec^2\theta$.)

page 48, problem 17:
Reexpressing $\sqrt[3]{x}$ as $x^{1/3}$, the derivative is $(1/3)x^{-2/3}$.

page 48, problem 18:
(a) Using the chain rule, the derivative of $(x^2+1)^{1/2}$ is $(1/2)(x^2+1)^{-1/2}(2x) = x(x^2+1)^{-1/2}$.
(b) This is the same as a, except that the 1 is replaced with an a^2, so the answer is $x(x^2+a^2)^{-1/2}$. The idea would be that a has the same units as x.
(c) This can be rewritten as $(a+x)^{-1/2}$, giving a derivative of $(-1/2)(a+x)^{-3/2}$.
(d) This is similar to c, but we pick up a factor of $-2x$ from the chain rule, making the result $ax(a-x^2)^{-3/2}$.

page 48, problem 19:
By the chain rule, the result is $2/(2t+1)$.

page 48, problem 20:
Using the product rule, we have

$$\left(\frac{\mathrm{d}}{\mathrm{d}x}3\right)\sin x + 3\left(\frac{\mathrm{d}}{\mathrm{d}x}\sin x\right) \qquad ,$$

but the derivative of a constant is zero, so the first term goes away, and we get $3\cos x$, which is what we would have had just from the usual method of treating multiplicative constants.

page 48, problem 21:

```
N(Gamma(2))
  1
N(Gamma(2.00001))
  1.0000042278
N( (1.0000042278-1)/(.00001) )
  0.4227799998
```

Probably only the first few digits of this are reliable.

page 48, problem 22:
The area and volume are

$$A = 2\pi r\ell + 2\pi r^2$$

and

$$V = \pi r^2 \ell \qquad .$$

The strategy is to use the equation for A, which is a constant, to eliminate the variable ℓ, and then maximize V in terms of r.

$$\ell = (A - 2\pi r^2)/2\pi r$$

Substituting this expression for ℓ back into the equation for V,

$$V = \frac{1}{2}rA - \pi r^3 \qquad .$$

To maximize this with respect to r, we take the derivative and set it equal to zero.

$$
\begin{aligned}
0 &= \frac{1}{2}A - 3\pi r^2 \\
A &= 6\pi r^2 \\
\ell &= (6\pi r^2 - 2\pi r^2)/2\pi r \\
\ell &= 2r
\end{aligned}
$$

In other words, the length should be the same as the diameter.

page 48, problem 23:
(a) We can break the expression down into three factors: the constant $m/2$ in front, the nonrelativistic velocity dependence v^2, and the relativistic correction factor $(1 - v^2/c^2)^{-1/2}$. Rather than substituting in at for v, it's a little less messy to calculate $\mathrm{d}K/\mathrm{d}t = (\mathrm{d}K/\mathrm{d}v)(\mathrm{d}v/\mathrm{d}t) = a\mathrm{d}K/\mathrm{d}v$. Using the product rule, we have

$$
\begin{aligned}
\frac{\mathrm{d}K}{\mathrm{d}t} &= a \cdot \frac{1}{2}m \left[2v \left(1 - \tfrac{v^2}{c^2}\right)^{-1/2} \right. \\
&\left. + v^2 \cdot \left(-\tfrac{1}{2}\right) \left(1 - \tfrac{v^2}{c^2}\right)^{-3/2} \left(-\tfrac{2v}{c^2}\right) \right] \\
&= ma^2 t \left[\left(1 - \tfrac{v^2}{c^2}\right)^{-1/2} \right. \\
&\left. + \frac{v^2}{2c^2} \left(1 - \tfrac{v^2}{c^2}\right)^{-3/2} \right]
\end{aligned}
$$

(b) The expression ma^2t is the nonrelativistic (classical) result, and has the correct units of kinetic energy divided by time. The factor in square brackets is the relativistic correction, which is unitless.
(c) As v gets closer and closer to c, the expression $1 - v^2/c^2$ approaches zero, so both the terms in the relativistic correction blow up to positive infinity.

page 49, problem 24:
We already know it works for positive x, so we only need to check it for negative x. For negative values of x, the chain rule tells us that the derivative is $1/|x|$, multiplied by -1, since $\mathrm{d}|x|/\mathrm{d}x = -1$. This gives $-1/|x|$, which is the same as $1/x$, since x is assumed negative.

page 49, problem 25:
Let $f = \mathrm{d}x^k/\mathrm{d}x$ be the unknown function. Then

$$\begin{aligned} 1 &= \frac{\mathrm{d}x}{\mathrm{d}x} \\ &= \frac{\mathrm{d}}{\mathrm{d}x}\left(x^k x^{-k+1}\right) \\ &= f x^{-k+1} + x^k(-k+1)x^{-k} \qquad , \end{aligned}$$

where we can use the ordinary rule for derivatives of powers on x^{-k+1}, since $-k+1$ is positive. Solving for f, we have the desired result.

Solutions for chapter 3

page 63, problem 1:

```
a := 0;
b := 1;
H := 1000;
dt := (b-a)/H;
sum := 0;
t := a;
While (t<=b) [
  sum := N(sum+Exp(x^2)*dt);
  t := N(t+dt);
];
Echo(sum);
```

The result is 1.46.

page 63, problem 2:
The derivative of the cosine is minus the sine, so to get a function whose derivative is the sine, we need minus the cosine.

$$\begin{aligned} &\int_0^{2\pi} \sin x \, \mathrm{d}x \\ &\quad = (-\cos x)\big|_0^{2\pi} \\ &\quad = (-\cos 2\pi) - (-\cos 0) \\ &\quad = (-1) - (-1) \\ &\quad = 0 \end{aligned}$$

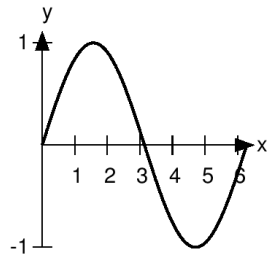

f / Problem 2.

As shown in figure f, the graph has equal amounts of area above and below the x axis. The area below the axis counts as negative area, so the total is zero.

page 63, problem 3:

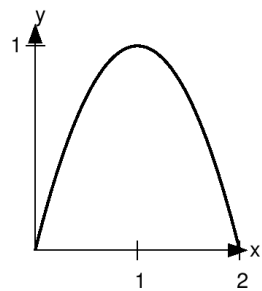

g / Problem 3.

The rectangular area of the graph is 2, and the area under the curve fills a little more than half of that, so let's guess 1.4.

$$\begin{aligned}\int_0^2 -x^2+2x &= \left(-\frac{1}{3}x^3+x^2\right)\Big|_0^2 \\ &= (-8/3+4)-(0) \\ &= 4/3\end{aligned}$$

This is roughly what we were expecting from our visual estimate.

page 63, problem 4:
Over this interval, the value of the sin function varies from 0 to 1, and it spends more time above 1/2 than below it, so we expect the average to be somewhat greater than 1/2. The exact result is

$$\begin{aligned}\overline{\sin} &= \frac{1}{\pi - 0}\int_0^\pi \sin x \, \mathrm{d}x \\ &= \frac{1}{\pi}\,(-\cos x)\big|_0^\pi \\ &= \frac{1}{\pi}[-\cos\pi - (-\cos 0)] \\ &= \frac{2}{\pi} \qquad ,\end{aligned}$$

which is, as expected, somewhat more than 1/2.

page 63, problem 5:
Consider a function $y(x)$ defined on the interval from $x = 0$ to 2 like this:

$$y(x) = \begin{cases} -1 & \text{if } 0 \le x \le 1 \\ 1 & \text{if } 1 < x \le 2 \end{cases}$$

The mean value of y is zero, but y never equals zero.

page 63, problem 6:
Let $\dot{x}$ be defined as

$$\dot{x}(t) = \begin{cases} 0 & \text{if } t < 0 \\ 1 & \text{if } t \ge 0 \end{cases}$$

Integrating this function up to t gives

$$x(t) = \begin{cases} 0 & \text{if } t \le 0 \\ t & \text{if } t \ge 0 \end{cases}$$

The derivative of x at $t = 0$ is undefined, and therefore integration followed by differentiation doesn't recover the original function $\dot{x}$.

C Photo Credits

Except as specifically noted below or in a parenthetical credit in the caption of a figure, all the illustrations in this book are under my own copyright, and are copyleft licensed under the same license as the rest of the book.

In some cases it's clear from the date that the figure is public domain, but I don't know the name of the artist or photographer; I would be grateful to anyone who could help me to give proper credit. I have assumed that images that come from U.S. government web pages are copyright-free, since products of federal agencies fall into the public domain. I've included some public-domain paintings; photographic reproductions of them are not copyrightable in the U.S. (Bridgeman Art Library, Ltd. v. Corel Corp., 36 F. Supp. 2d 191, S.D.N.Y. 1999).

cover: Daniel Schwen, 2004; GFDL licensed **10** *Gauss:* C.A. Jensen (1792-1870). **12** *Newton:* Godfrey Kneller, 1702. **23** *Leibniz:* Bernhard Christoph Francke, 1700. **26** *Berkeley:* public domain?. **27** *Robinson:* source: www-groups.dcs.st-and.ac.uk, copyright status unknown. **84** *Euler:* Emanuel Handmann, 1753. **95** *tightrope walker:* public domain, since Blondin died in 1897.

D Reference

D.1 Review

Algebra

Quadratic equation:

The solutions of $ax^2 + bx + c = 0$ are $x = \frac{-b \pm \sqrt{b^2 - 4ac}}{2a}$.

Logarithms and exponentials:

$$\ln(ab) = \ln a + \ln b$$

$$e^{a+b} = e^a e^b$$

$$\ln e^x = e^{\ln x} = x$$

$$\ln(a^b) = b \ln a$$

Geometry, area, and volume

area of a triangle of base b and height h	$= \frac{1}{2}bh$
circumference of a circle of radius r	$= 2\pi r$
area of a circle of radius r	$= \pi r^2$
surface area of a sphere of radius r	$= 4\pi r^2$
volume of a sphere of radius r	$= \frac{4}{3}\pi r^3$

Trigonometry with a right triangle

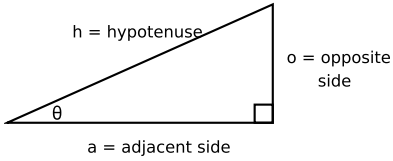

$\sin\theta = o/h \quad \cos\theta = a/h \quad \tan\theta = o/a$

Pythagorean theorem: $h^2 = a^2 + o^2$

Trigonometry with any triangle

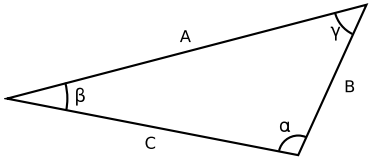

Law of Sines:

$$\frac{\sin\alpha}{A} = \frac{\sin\beta}{B} = \frac{\sin\gamma}{C}$$

Law of Cosines:

$$C^2 = A^2 + B^2 - 2AB\cos\gamma$$

D.2 Hyperbolic functions

$$\sinh x = \frac{e^x - e^{-x}}{2}$$

$$\cosh x = \frac{e^x + e^{-x}}{2}$$

$$\tanh x = \frac{\sinh x}{\cosh x}$$

D.3 Calculus

Let f and g be functions of x, and let c be a constant.

Linearity of the derivative:

$$\frac{\mathrm{d}}{\mathrm{d}x}(cf) = c\frac{\mathrm{d}f}{\mathrm{d}x}$$

$$\frac{\mathrm{d}}{\mathrm{d}x}(f+g) = \frac{\mathrm{d}f}{\mathrm{d}x} + \frac{\mathrm{d}g}{\mathrm{d}x}$$

Rules for differentiation

The chain rule:

$$\frac{\mathrm{d}}{\mathrm{d}x}f(g(x)) = f'(g(x))g'(x)$$

Derivatives of products and quotients:

$$\frac{\mathrm{d}}{\mathrm{d}x}(fg) = \frac{\mathrm{d}f}{\mathrm{d}x}g + \frac{\mathrm{d}g}{\mathrm{d}x}f$$

$$\frac{\mathrm{d}}{\mathrm{d}x}\left(\frac{f}{g}\right) = \frac{f'}{g} - \frac{fg'}{g^2}$$

Integral calculus

The fundamental theorem of calculus:

$$\int \frac{\mathrm{d}f}{\mathrm{d}x}\mathrm{d}x = f$$

Linearity of the integral:

$$\int cf(x)\mathrm{d}x = c\int f(x)\mathrm{d}x$$

$$\int [f(x)+g(x)] = \int f(x)\mathrm{d}x + \int g(x)\mathrm{d}x$$

Integration by parts:

$$\int f\mathrm{d}g = fg - \int g\mathrm{d}f$$

Table of integrals

$$\int x^m \,\mathrm{d}x = \frac{1}{m+1}x^{m+1} + c,\ m \neq -1$$

$$\int \frac{\mathrm{d}x}{x} = \ln|x| + c$$

$$\int \sin x \,\mathrm{d}x = -\cos x + c$$

$$\int \cos x \,\mathrm{d}x = \sin x + c$$

$$\int e^x \,\mathrm{d}x = e^x + c$$

$$\int \ln x \,\mathrm{d}x = x\ln x - x + c$$

$$\int \frac{\mathrm{d}x}{1+x^2} = \tan^{-1} x + c$$

$$\int \frac{\mathrm{d}x}{\sqrt{1-x^2}} = \sin^{-1} x + c$$

$$\int \cosh x \,\mathrm{d}x = \sinh x + c$$

$$\int \sinh x \,\mathrm{d}x = \cosh x + c$$

$$\int \tan x \,\mathrm{d}x = -\ln|\cos x| + c$$

$$\int \cot x \,\mathrm{d}x = \ln|\sin x| + c$$

$$\int \sec x \,\mathrm{d}x = \ln|\sec x + \tan x| + c$$

$$\int \sec^2 x \,\mathrm{d}x = \tan x + c$$

$$\int \csc^2 x \,\mathrm{d}x = -\cot x + c$$

Index

arctangent, 72
area
    in Cartesian coordinates, 93
    in polar coordinates, 97
argument, 82
average, 56

Berkeley, George, 26

calculus
    differential, 14
    fundamental theorem of
        proof, 107
        statement, 54
    integral, 14
Cartesian coordinates, 97
chain rule, 33
complex number, 81
    argument of, 82
    conjugate of, 82
    magnitude of, 82
concavity, 17
conjugate, 82
continuous function, 41
coordinates
    Cartesian, 97
    cylindrical, 98
    polar, 97
    spherical, 98
cosine
    derivative of, 25
cylindrical coordinates, 98

derivative
    chain rule, 33
    defined using a limit, 26, 40
    defined using infinitesimals, 29
    definition using tangent line, 14
    of a polynomial, 16, 103
    of a quotient, 36
    of a second-order polynomial, 15
    of square root, 32
    of the cosine, 25
    of the exponential, 34, 106
    of the logarithm, 35
    of the sine, 25, 104
    product rule, 30
    properties of, 15
    second, 16
    undefined, 19
Descartes, Réne, 97
differentiation
    computer-aided, 38
        numerical, 39
        symbolic, 38
    implicit, 66

Euler's formula, 84
Euler, Leonhard, 85
exponential
    definition of, 107
    derivative of, 34

factorial, 11, 69
fission, 100
fundamental theorem of algebra
    proof, 108
    statement, 84
fundamental theorem of calculus
    proof, 107
    statement, 54

Galileo, 13
Gauss, Carl Friedrich, 9
    portrait, 9

halo, 29
Holditch's theorem, 64
hyperbolic cosine, 47
hyperbolic tangent, 48
hyperinteger, 106
hyperreal number, 27

imaginary number, 81

implicit differentiation, 66
improper integral, 89
indeterminate form, 44
infinitesimal number, 23
    criticism of, 26
    safe use of, 26
infinity, 23
inflection point, 18
integral, 14
    definite
        definition, 54
    improper, 89
    indefinite
        definition, 53
    iterated, 93
    properties of, 55
integration
    computer-aided
        numerical, 53
        symbolic, 38
    methods of
        by parts, 74
        change of variable, 72
        partial fractions, 75, 86
intermediate value theorem, 41
iterated integral, 93

Kepler, Johannes, 65

L'Hôpital's rule, 42
Leibniz notation
    derivative, 24
    infinitesimal, 24
    integral, 53
Leibniz, Gottfried, 23
liquid drop model, 100
logarithm
    definition of, 35

magnitude of a complex number, 82
maximum of a function, 18
mean value theorem
    proof, 108
    statement, 56
minimum of a function, 18
moment of inertia, 95

Newton's method, 65
Newton, Isaac, 12
normalization, 57
nucleus, 100

partial fractions, 75, 86
planets, motion of, 65
polar coordinates, 97
probability, 57
product rule, 30

quotient
    derivative of, 36

radius of convergence, 70
Robinson, Abraham, 27

sine
    derivative of, 25
spherical coordinates, 98
standard deviation, 61
standard part, 29

tangent line
    formal definition, 103
    informal definition, 13
Taylor series, 67
transfer principle, 27
    applied to functions, 106

volume
    in cylindrical coordinates, 98
    in spherical coordinates, 99

work, 57